Number 1

Ali ordered 4 burgers 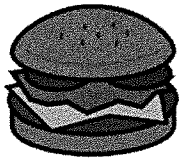 and 3 French fries 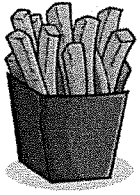 for $30. Mohammed ordered 8 burgers 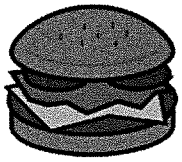 and 5 French fries 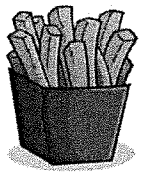 for $58.

1)How much do French fries 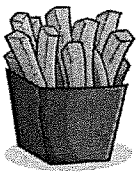 cost?

$2.00

2) How much do 6 burgers 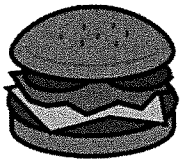 and 4 French fries 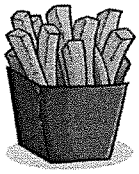 cost?

$44

3) How much more is 5 burgers 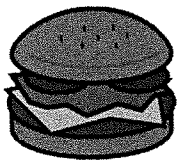 than 5 French fries? 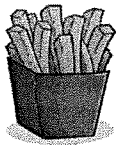

$20

Number 2

Farah has 13 coins 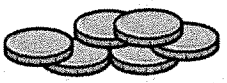 , all nickels 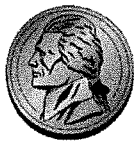

and dimes 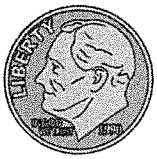 in her backpack 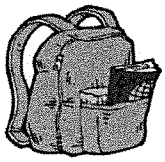 . The

total for all of her coins 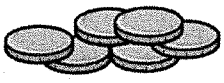 is $0.90.

1) How many nickels 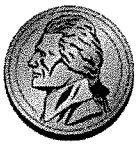 and dimes 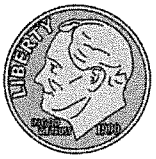

   does Farah have? ~~[illegible]~~ ~~8 nickels~~ ~~5 dimes~~

   8 nickels
   5 dimes

2) If Farah still has 13 coins 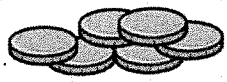 , but

   the total is $1.15, how many nickels

   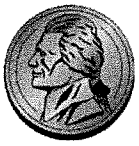 and dimes 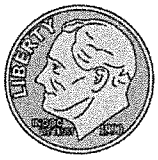 does she have?

   10 dimes
   3 nickels

Number 3

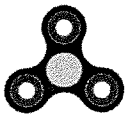

Mariam has a fidget spinner

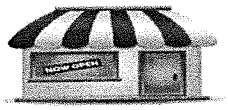

business. She spent $60 for an advertisement

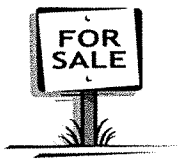

and buys fidget spinners

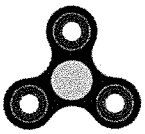

for $3 each. She sells fidget spinners

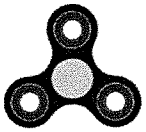

for $5 each.

1) How many fidget spinners 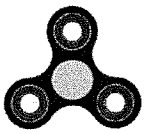 does she need to sell to break even 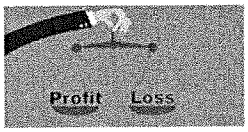

?

30

2) How many fidget spinners 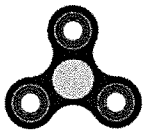 does she need to sell to make <u>*at least*</u> $100 profit?

50 fidgit spinners

#4

Number 4

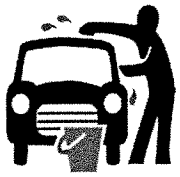

Karim earns $7 per hour washing cars. He wants to make a ***minimum*** 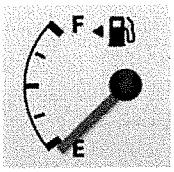 of $175 per week.

1) How many hours does Karim need to work to make a ***minimum*** 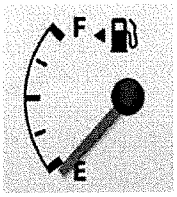 of $175?

at least 25 hours

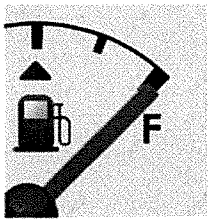

2)

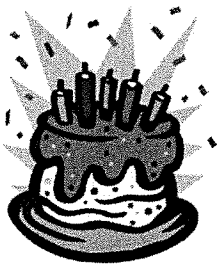

If he can spend ***no more than*** $200 on his grandma for her birthday, how many hours does he need to work?

no more than ~~at least~~ 28.6 hours

Number 5

Bella sells pencils and erasers at Office Max. Pencils are $0.50 each and erasers are $0.05 each. She sold 28 pieces in all.

1) How many pencils and erasers did Bella sell if she sold $5?

20 pencils
8 erasers

20 erasers
8 pencils

2) How many pencils and erasers did Bella sell if she sold $6.80?

16 erasers
12 pencils

Number 6

Ali has 15 coins 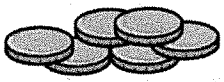 in his pocket 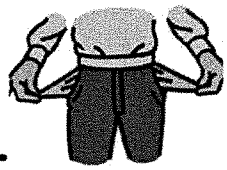 .

They are quarters 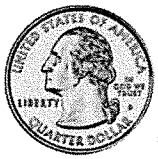 and nickels 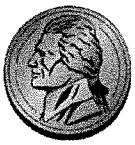 .

The total value of the coins 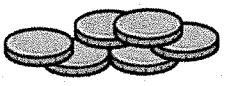 is $2.15.

1) How many more nickels 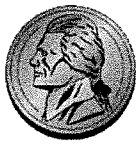 does Ali have than quarters 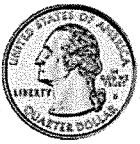 ?

1

2) How much more are all the quarters 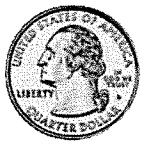 worth than all the nickels 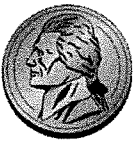 ?

1.35

Number 7

Said wants to open a McBurger Business. It costs $25,000 for the building 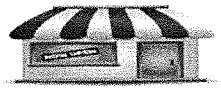 plus $2 for each burger 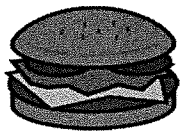 he makes.

1) If Said sells burgers 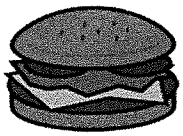 for $5 each, how many does he need to sell to break even 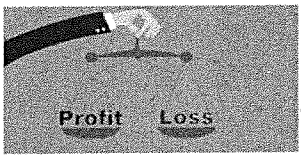

? 8 334 burgers

2) If Said sells burgers 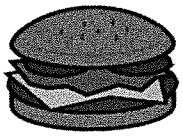 for $6 each, how many does he need to sell to break even 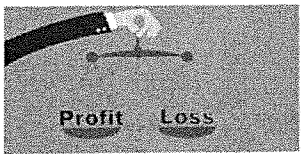

? 6 250 burgers

Number 8

Kyleigh makes $20 per hour baby sitting.

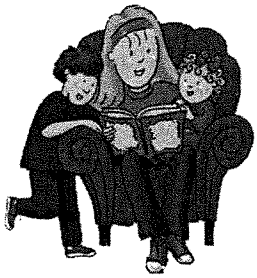

1) How many hours does she need to work to make at least $315? 15.75 hours

2) If she babysits 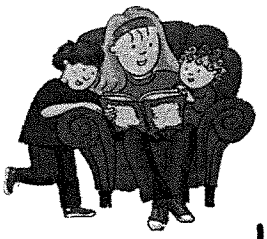 at most 5 hours per week, how many weeks will it take to earn a minimum of $650?

6.5 weeks