Name _____ Date _____

1. Circle the correct word(s) to tell how each shape is divided.

a. 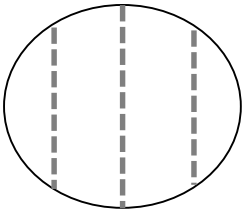 equal parts unequal parts	b. 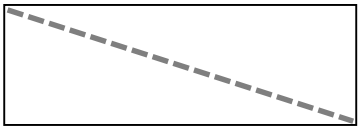 equal parts unequal parts
c. 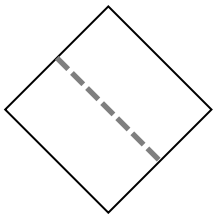 halves fourths	d. 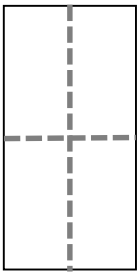 halves quarters
e. 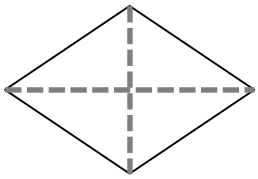 halves quarters	f. 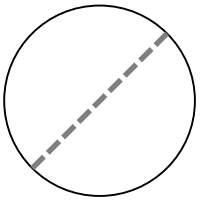 fourths halves
g. 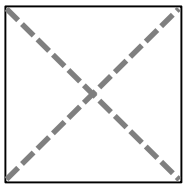 quarters halves	h. 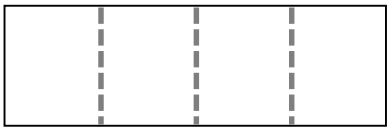 halves fourths

© 2015 Great Minds. eureka-math.org
G1-M5-TE-1.3.0-06.2015

Modified from original
This work is licensed under a Creative Commons Attribution-NonCommercial-ShareAlike 3.0 Unported License.

2. What part of the shape is shaded? Circle the correct answer.

a.

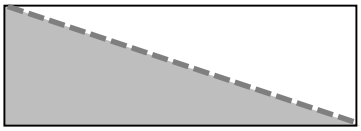

1 half 1 quarter

b.

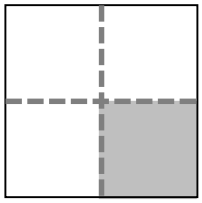

1 half 1 quarter

c.

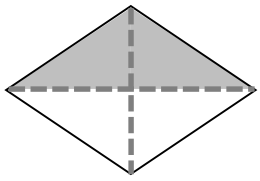

1 half 1 quarter

d.

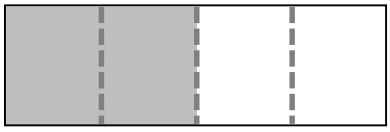

1 half 1 quarter

3.

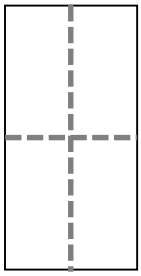

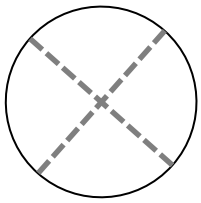

Color 1 quarter of each shape.

4.

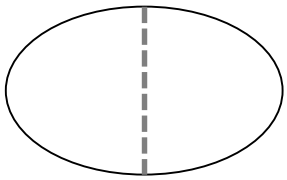

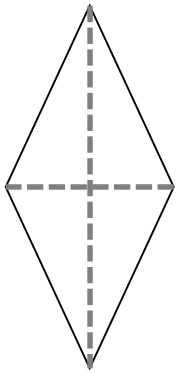

Color 1 half of each shape.

© 2015 Great Minds. eureka-math.org
G1-M5-TE-1.3.0-06.2015

Modified from original
This work is licensed under a Creative Commons Attribution-NonCommercial-ShareAlike 3.0 Unported License.