Name _____ Date _____

Circle the correct clock.

1. Half past 2 o'clock

a.

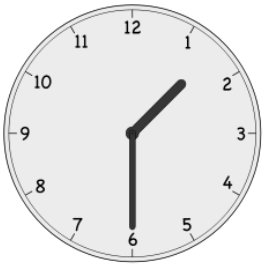

b.

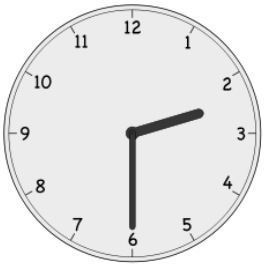

c.

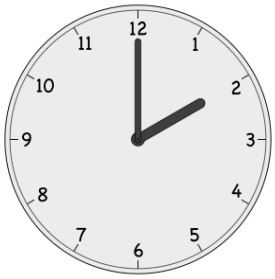

2. Half past 10 o'clock

a.

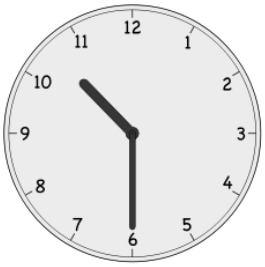

b.

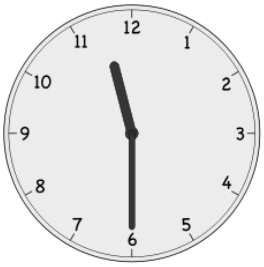

c.

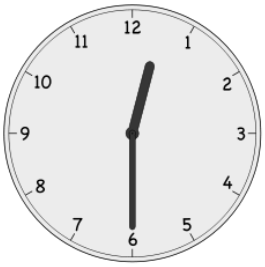

3. 6 o'clock

a.

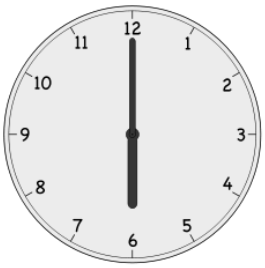

b.

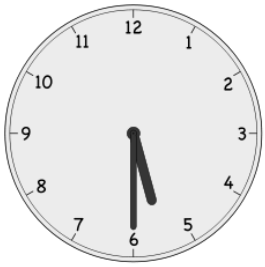

c.

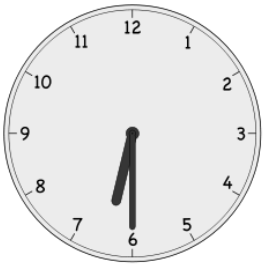

4. Half past 8 o'clock

a.

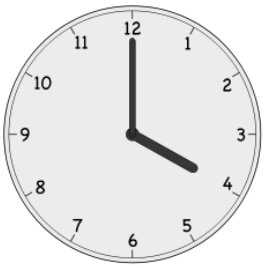

b.

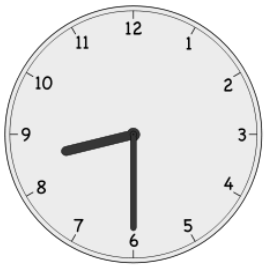

c.

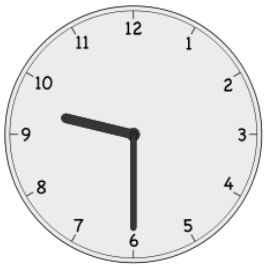

© 2015 Great Minds. eureka-math.org
G1-M5-TE-1.3.0-06.2015

Modified from original
This work is licensed under a Creative Commons Attribution-NonCommercial-ShareAlike 3.0 Unported License.

Write the time shown on each clock to tell about Lee's day.

5. 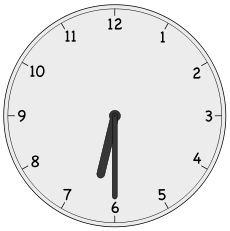 Lee wakes up at _____.	6. 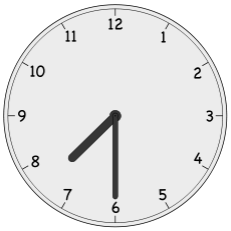 He takes the bus to school at _____.
7. 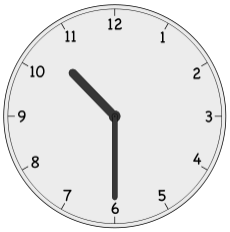 He has math at _____.	8. 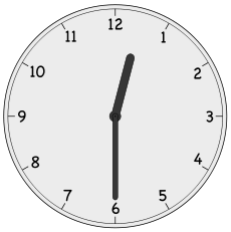 He eats lunch at _____.
9. 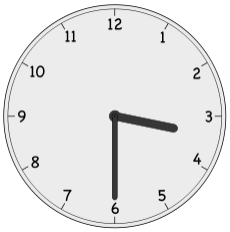 He has basketball practice at _____.	10. 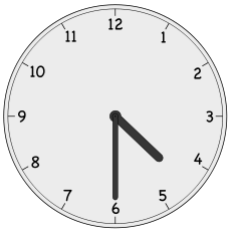 He does his homework at _____.
11. 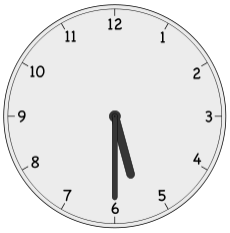 He eats dinner at _____.	12. 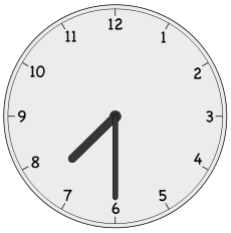 He goes to bed at _____.

© 2015 Great Minds. eureka-math.org
G1-M5-TE-1.3.0-06.2015

Modified from original
This work is licensed under a Creative Commons Attribution-NonCommercial-ShareAlike 3.0 Unported License.