Name _____ Date _____

1.

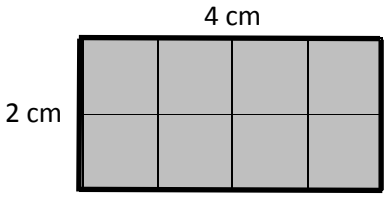

Ella placed square-centimeter tiles on the rectangle below, and then labeled the side lengths. What is the area of her rectangle?

Total area: 8 square cm.

2.

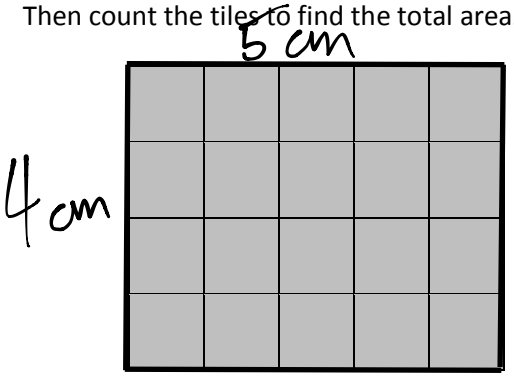

Kyle uses square-centimeter tiles to find the side lengths of the rectangle below. Label each side length. Then count the tiles to find the total area.

Total area: 20 sq. cm.

3.

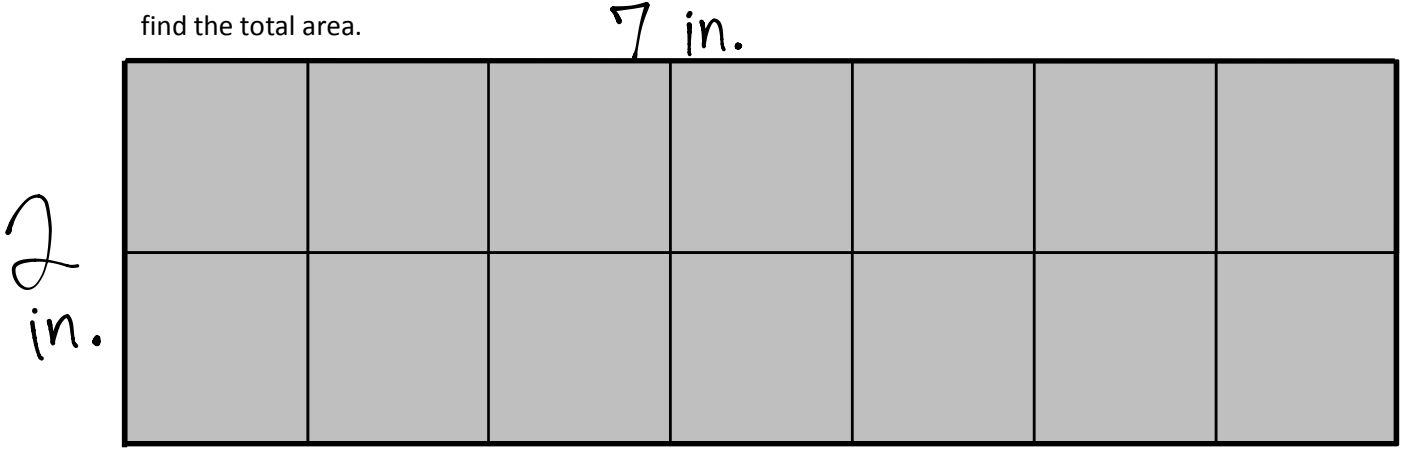

Maura uses square-inch tiles to find the side lengths of the rectangle below. Label each side length. Then find the total area.

Total area: 14 sq. in.

© 2013 Common Core, Inc. Some rights reserved. commoncore.org
This work is licensed under a Creative Commons Attribution-NonCommercial-ShareAlike 3.0 Unported License.

4.

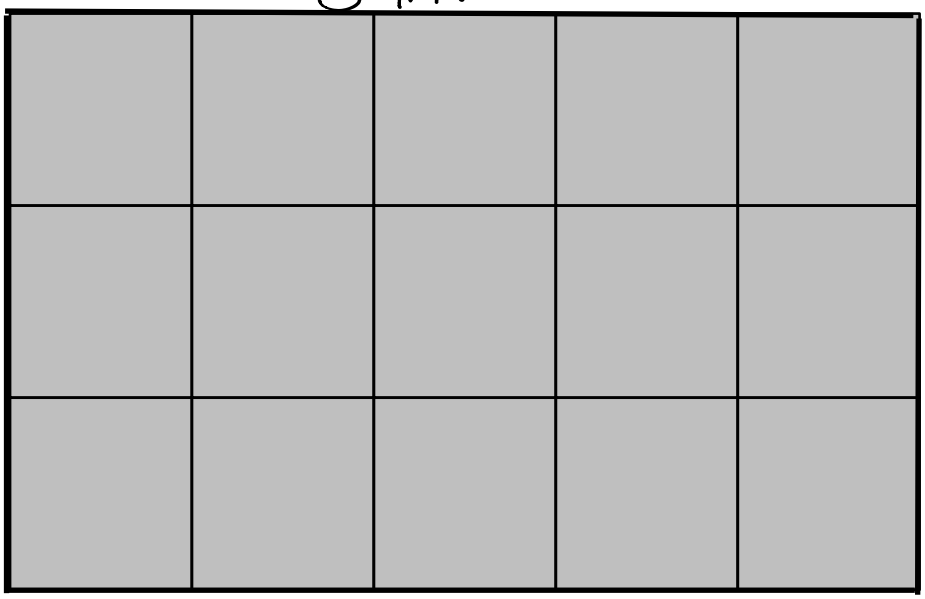

Each square unit below is 1 square inch. Claire says that the side length of the rectangle below is 3 inches. Tyler says the side length is 5 inches. Who is correct? Explain how you know.

5 in.

3 in.

Claire and Tyler are both correct because the rectangle has one side length of 3 inches and another side length of 5 inches.

5.

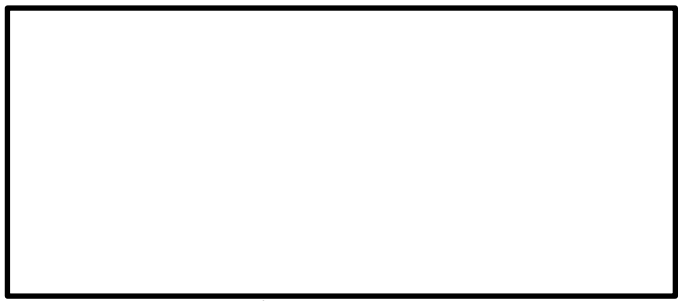

Label the unknown side lengths for the rectangle below, then find the area. Explain how you used the lengths provided to find the unknown lengths and area.

Opposite sides of a rectangle have the same length.

4 inches

2 inches

2 inches

4 inches

© 2013 Common Core, Inc. Some rights reserved. commoncore.org
This work is licensed under a Creative Commons Attribution-NonCommercial-ShareAlike 3.0 Unported License.