Name _____ Date _____ Period _____

Economics: Chapter 4 Test Review

Demand

Can you define the following words?

Word	Definition
Demand	
Microeconomics	
Demand Schedule	
Demand Curve	
Law of Demand	
Diminishing Marginal Utility	
Complements	

What effect does price have on demand?

What effect does price have on quantity demanded?

Term	Definition	Example good or service
Elastic Demand		
Inelastic Demand		
Unit Elastic Demand		

Can you name and define the six Determinants of Demand?

Determinant	**Definition**

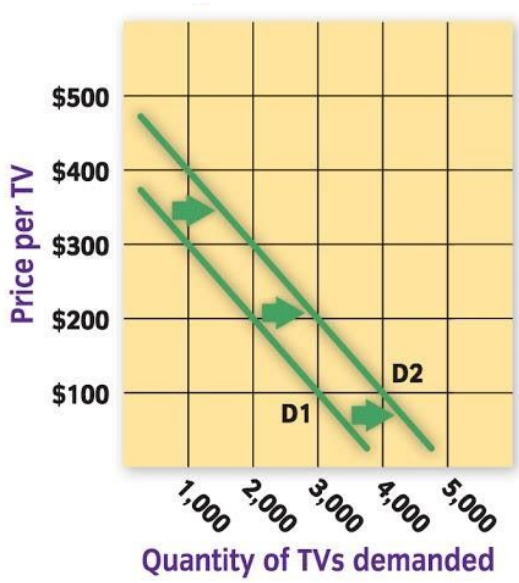

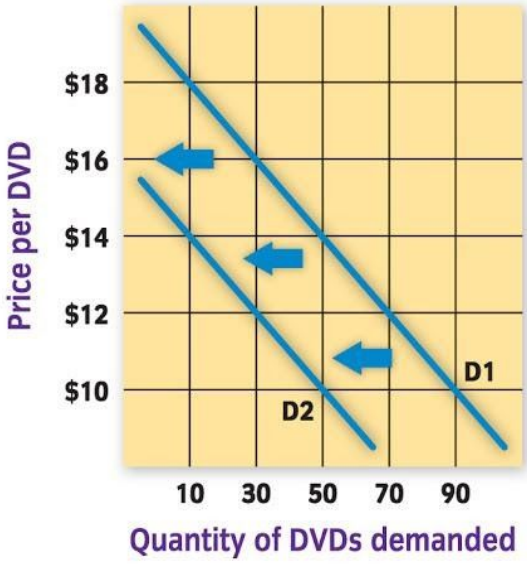

Which of these graphs shows an increase in demand? Which shows a decrease?

Increase or Decrease in Demand?	**Increase or Decrease in Demand?**

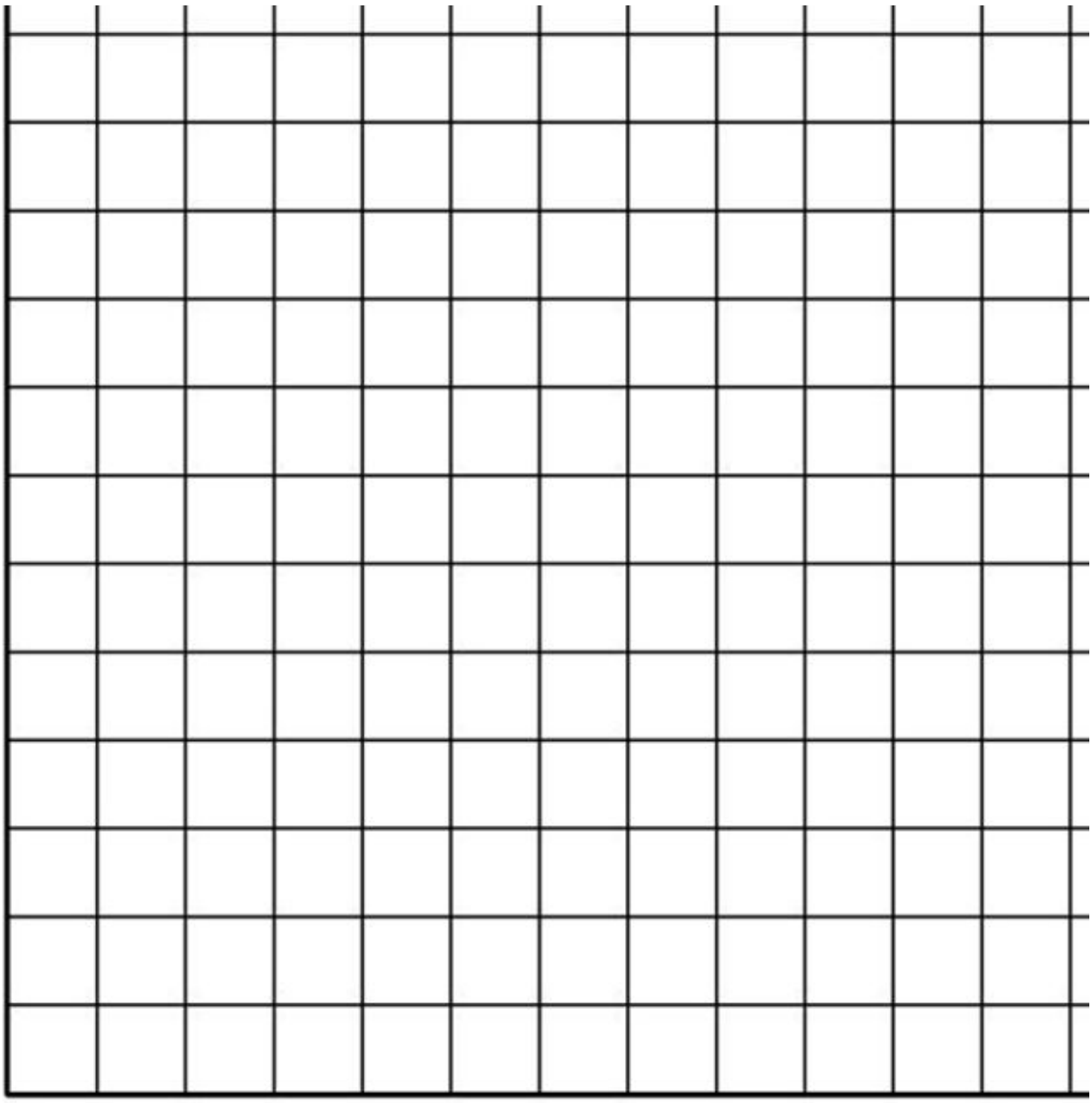

Can you create a demand curve from the table? Be sure to label the X and Y axes correctly!

Quantity of iPhone Demanded (___ Axis)	**Price of iPhone (___ Axis)**
200	$500
150	$750
100	$1,000
50	$1,250
0	$1,500

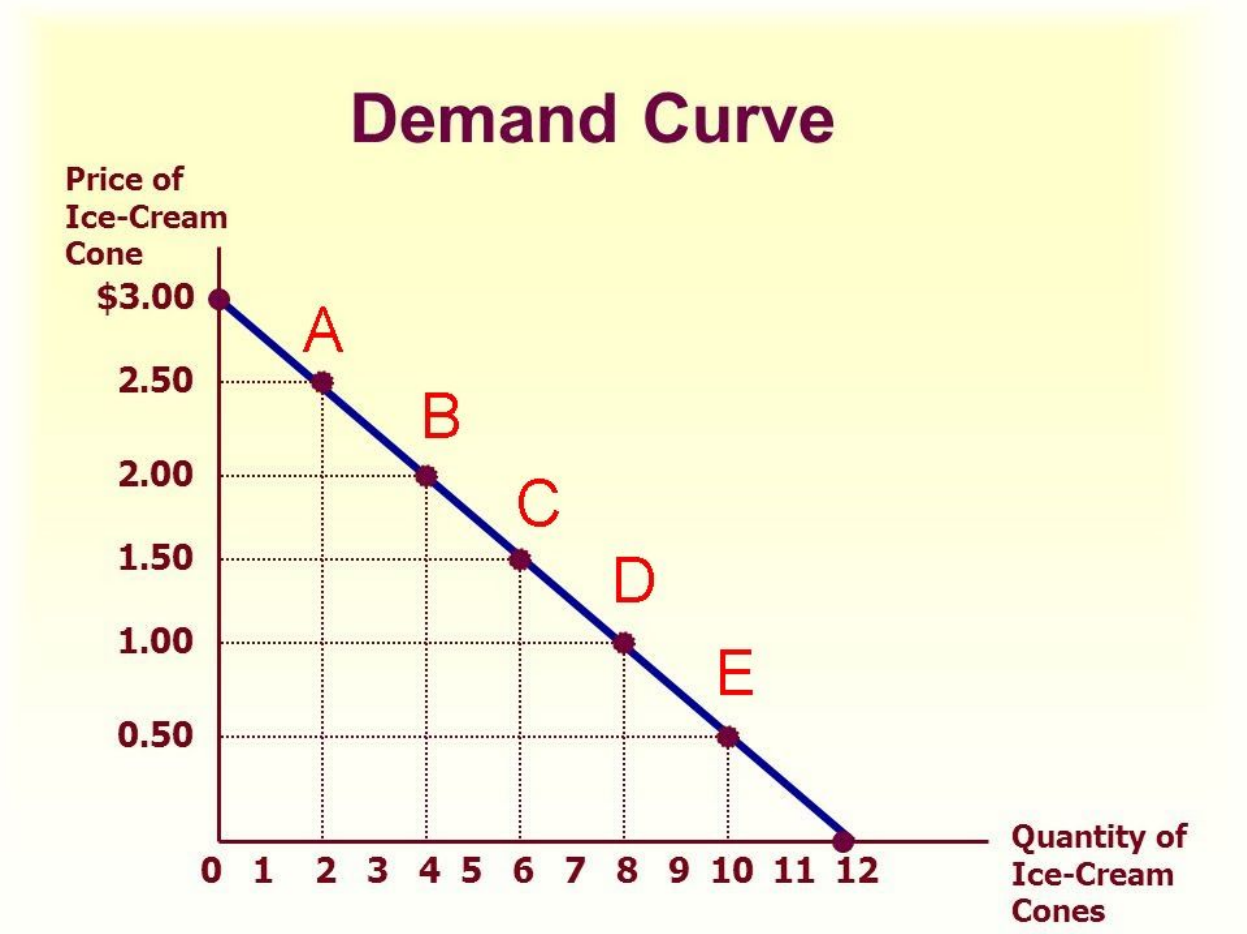

Answer questions based on this demand curve:

What is the quantity of ice cream cones demanded at point D?

What is the price of ice cream cones at point B?

If the population around the ice cream shop increased, how many ice cream cones would you sell at $1.50?

a. Less than 6
b. 6
c. More than 6
d. 12