Eureka Math™

Grade 4, Module 4

Student File_A

Contains copy-ready classwork and homework as well as templates (including cut outs)

Published by Great Minds®.

Copyright © 2015 Great Minds. No part of this work may be reproduced, sold, or commercialized, in whole or in part, without written permission from Great Minds. Non-commercial use is licensed pursuant to a Creative Commons Attribution-NonCommercial-ShareAlike 4.0 license; for more information, go to http://greatminds.net/maps/math/copyright.

Printed in the U.S.A.
This book may be purchased from the publisher at eureka-math.org

10 9 8 7 6 5 4 3 2 1

Name _____ Date _____

1. Use the following directions to draw a figure in the box to the right.

   a. Draw two points: A and B.

   b. Use a straightedge to draw $\overrightarrow{AB}$.

   c. Draw a new point that is not on $\overrightarrow{AB}$. Label it C.

   d. Draw $\overline{AC}$.

   e. Draw a point not on $\overrightarrow{AB}$ or $\overline{AC}$. Call it D.

   f. Construct $\overleftrightarrow{CD}$.

   g. Use the points you've already labeled to name one angle. _____

2. Use the following directions to draw a figure in the box to the right.

   a. Draw two points: A and B.

   b. Use a straightedge to draw $\overline{AB}$.

   c. Draw a new point that is not on $\overline{AB}$. Label it C.

   d. Draw $\overrightarrow{BC}$.

   e. Draw a new point that is not on $\overline{AB}$ or $\overrightarrow{BC}$. Label it D.

   f. Construct $\overleftrightarrow{AD}$.

   g. Identify $\angle DAB$ by drawing an arc to indicate the position of the angle.

   h. Identify another angle by referencing points that you have already drawn. _____

This work is derived from Eureka Math ™ and licensed by Great Minds. ©2015 Great Minds. eureka-math.org
G4-M4-SE-1.3.0-05.2015

3. a.

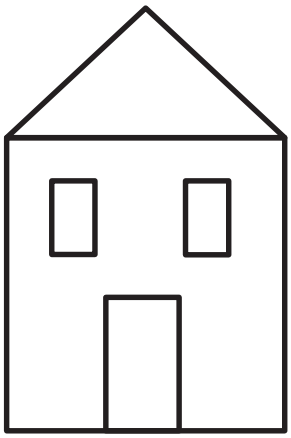

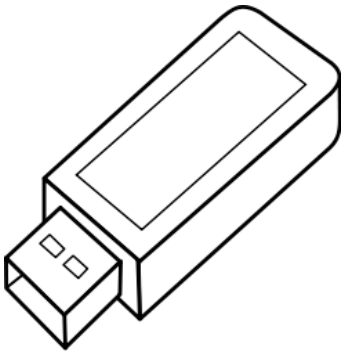

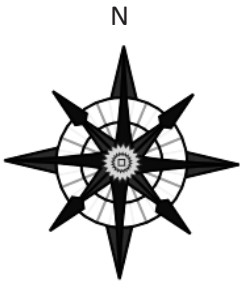

Observe the familiar figures below. Label some points on each figure.
   b. Use those points to label and name representations of each of the following in the table below: ray, line, line segment, and angle. Extend segments to show lines and rays.

	House	Flash drive	Compass rose
Ray			
Line			
Line segment			
Angle			

Extension: Draw a familiar figure. Label it with points, and then identify rays, lines, line segments, and angles as applicable.

This work is derived from Eureka Math ™ and licensed by Great Minds. ©2015 Great Minds. eureka-math.org
G4-M4-SE-1.3.0-05.2015

Name _____ Date _____

1. Use the following directions to draw a figure in the box to the right.

   a. Draw two points: W and X.

   b. Use a straightedge to draw $\overrightarrow{WX}$.

   c. Draw a new point that is not on $\overrightarrow{WX}$. Label it Y.

   d. Draw $\overline{WY}$.

   e. Draw a point not on $\overrightarrow{WX}$ or $\overline{WY}$. Call it Z.

   f. Construct $\overleftrightarrow{YZ}$.

   g. Use the points you've already labeled to name one angle. _____

2. Use the following directions to draw a figure in the box to the right.

   a. Draw two points: W and X.

   b. Use a straightedge to draw $\overline{WX}$.

   c. Draw a new point that is not on $\overline{WX}$. Label it Y.

   d. Draw $\overrightarrow{WY}$.

   e. Draw a new point that is not on $\overrightarrow{WY}$ or on the line containing $\overline{WX}$. Label it Z.

   f. Construct $\overleftrightarrow{WZ}$.

   g. Identify $\angle ZWX$ by drawing an arc to indicate the position of the angle.

   h. Identify another angle by referencing points that you have already drawn. _____

This work is derived from Eureka Math ™ and licensed by Great Minds. ©2015 Great Minds. eureka-math.org
G4-M4-SE-1.3.0-05.2015

3. a.

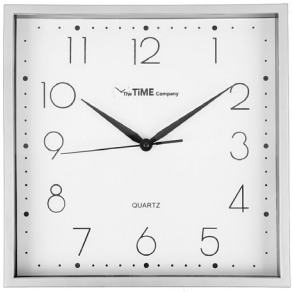

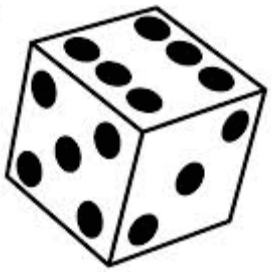

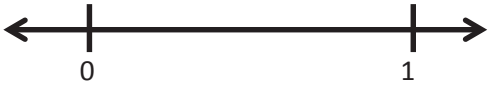

Observe the familiar figures below. Label some points on each figure.

   b. Use those points to label and name representations of each of the following in the table below: ray, line, line segment, and angle. Extend segments to show lines and rays.

	Clock	Die	Number line
Ray			
Line			
Line segment			
Angle			

Extension: Draw a familiar figure. Label it with points, and then identify rays, lines, line segments, and angles as applicable.

This work is derived from Eureka Math ™ and licensed by Great Minds. ©2015 Great Minds. eureka-math.org
G4-M4-SE-1.3.0-05.2015

Name _____ Date _____

1. Use the right angle template that you made in class to determine if each of the following angles is greater than, less than, or equal to a right angle. Label each as *greater than*, *less than*, or *equal to*, and then connect each angle to the correct label of acute, right, or obtuse.
The first one has been completed for you.

a.

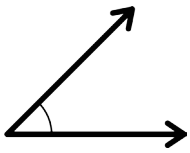

b.

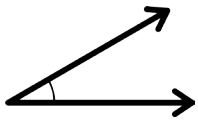

Less than

c.

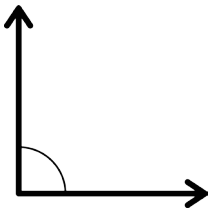

d.

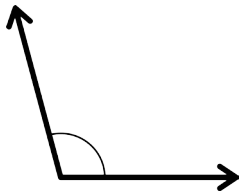

Acute

e.

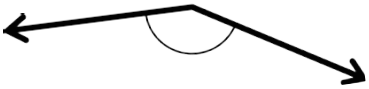

Right

f.

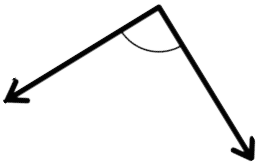

Obtuse

g.

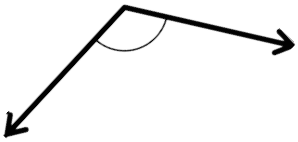

h.

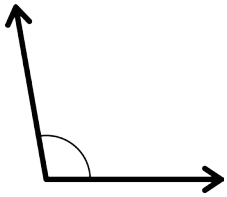

i.

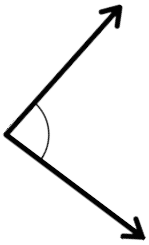

j.

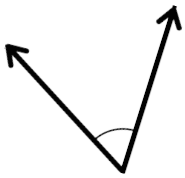

This work is derived from Eureka Math ™ and licensed by Great Minds. ©2015 Great Minds. eureka-math.org
G4-M4-SE-1.3.0-05.2015

2.

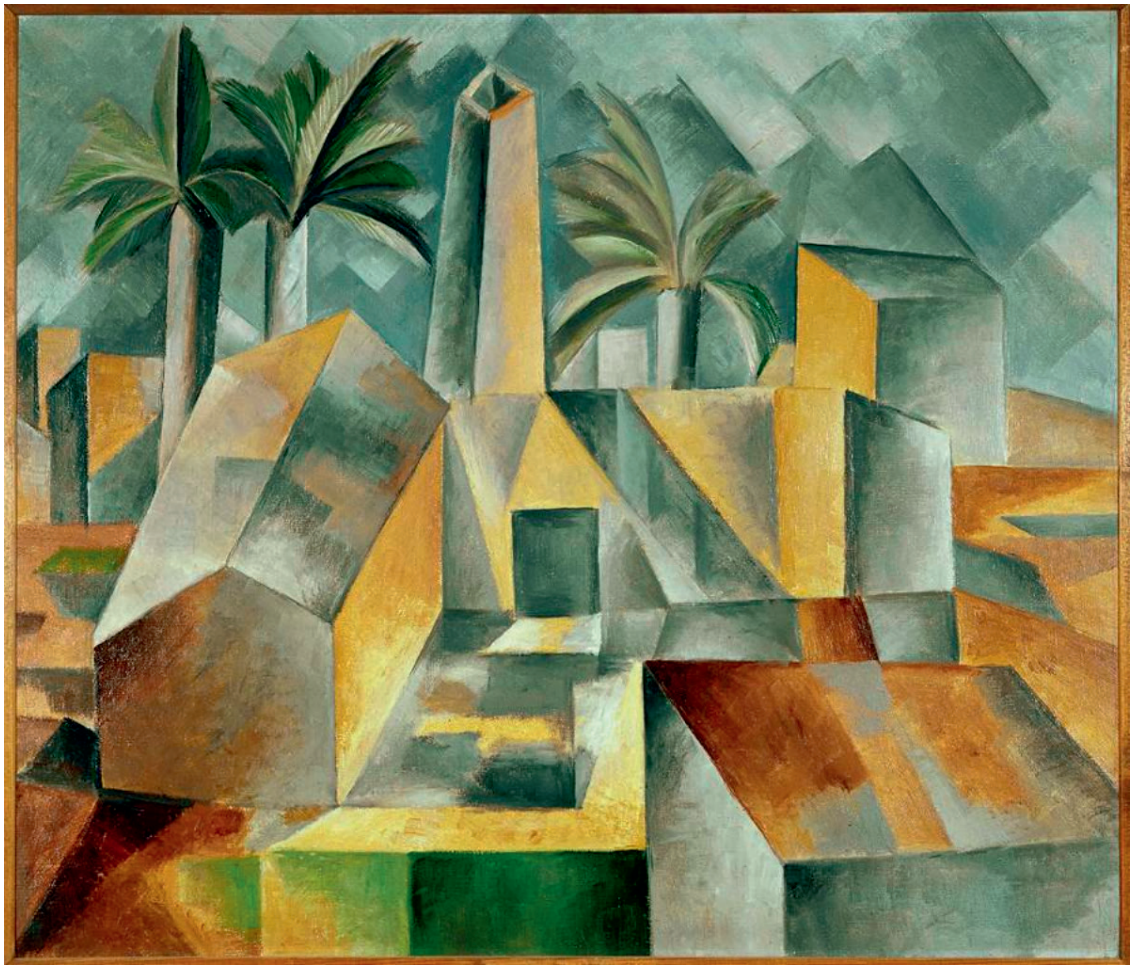

Use your right angle template to identify acute, obtuse, and right angles within Picasso's painting *Factory, Horta de Ebbo*. Trace at least two of each, label with points, and then name them in the table below the painting.

© 2013 Estate of Pablo Picasso / Artists Rights Society (ARS), New York
Photo: Erich Lessing / Art Resource, NY.

Acute angle		
Obtuse angle		
Right angle		

This work is derived from Eureka Math ™ and licensed by Great Minds. ©2015 Great Minds. eureka-math.org
G4-M4-SE-1.3.0-05.2015

3. Construct each of the following using a straightedge and the right angle template that you created. Explain the characteristics of each by comparing the angle to a right angle. Use the words *greater than*, *less than,* or *equal to* in your explanations.

   a. Acute angle

   b. Right angle

   c. Obtuse angle

This work is derived from Eureka Math ™ and licensed by Great Minds. ©2015 Great Minds. eureka-math.org
G4-M4-SE-1.3.0-05.2015

Name _____ Date _____

1. Use the right angle template that you made in class to determine if each of the following angles is greater than, less than, or equal to a right angle. Label each as *greater than*, *less than,* or *equal to*, and then connect each angle to the correct label of acute, right, or obtuse. The first one has been completed for you.

a.

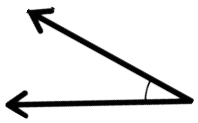

b.

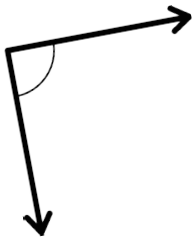

Less than

c.

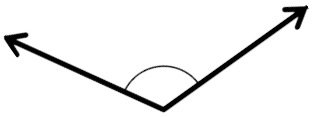

d.

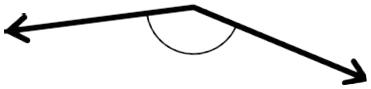

● **Acute** ●

e.

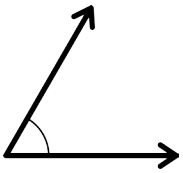

f.

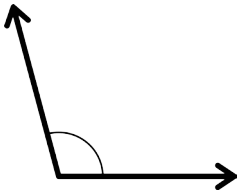

● **Right** ●

● **Obtuse** ●

g.

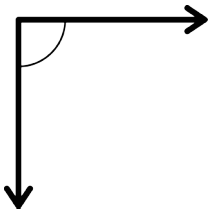

h.

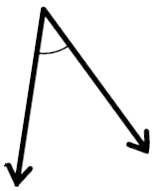

i.

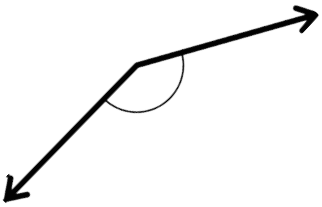

j.

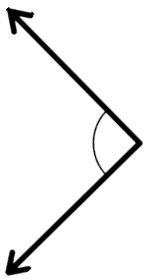

This work is derived from Eureka Math ™ and licensed by Great Minds. ©2015 Great Minds. eureka-math.org
G4-M4-SE-1.3.0-05.2015

2.

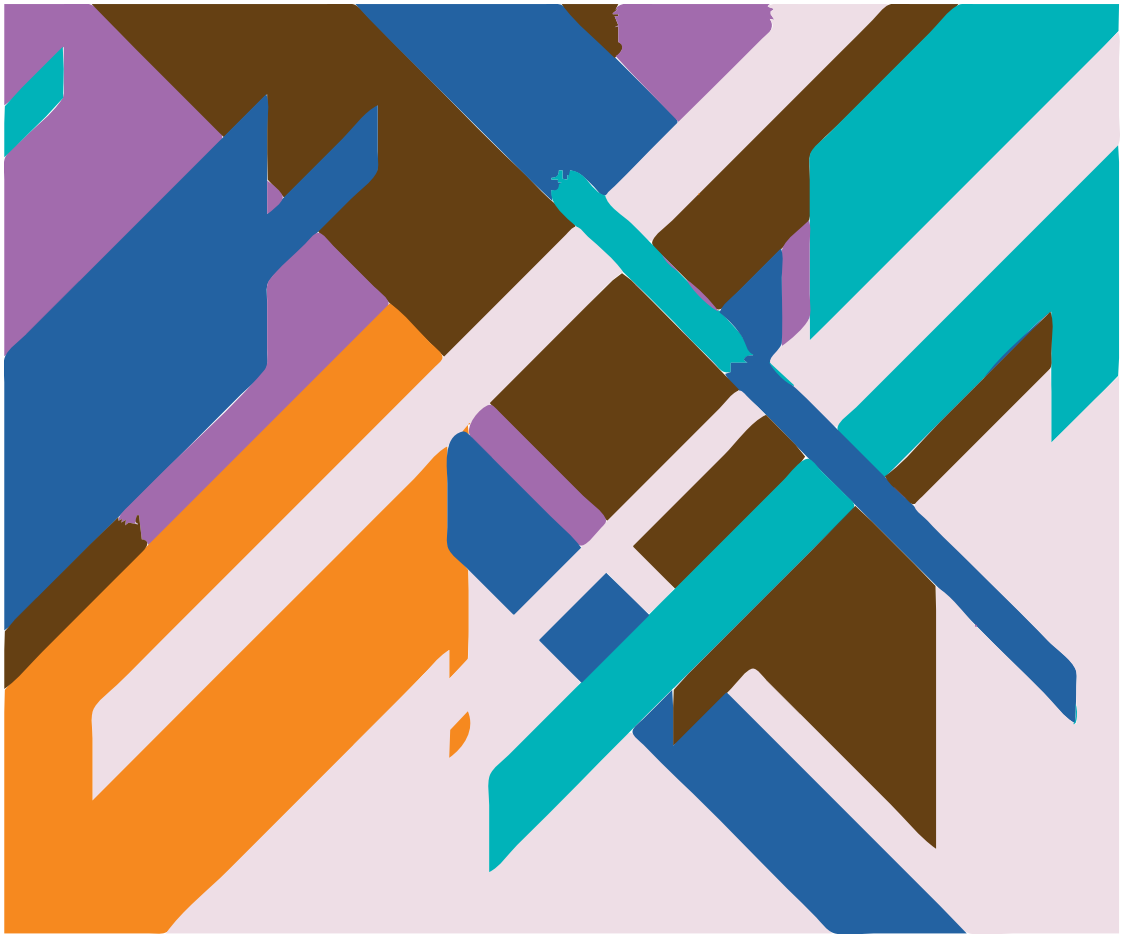

Use your right angle template to identify acute, obtuse, and right angles within this painting. Trace at least two of each, label with points, and then name them in the table below the painting.

Acute angle		
Obtuse angle		
Right angle		

This work is derived from Eureka Math ™ and licensed by Great Minds. ©2015 Great Minds. eureka-math.org
G4-M4-SE-1.3.0-05.2015

3. Construct each of the following using a straightedge and the right angle template that you created. Explain the characteristics of each by comparing the angle to a right angle. Use the words *greater than*, *less than,* or *equal to* in your explanations.

   a. Acute angle

   b. Right angle

   c. Obtuse angle

This work is derived from Eureka Math ™ and licensed by Great Minds. ©2015 Great Minds. eureka-math.org
G4-M4-SE-1.3.0-05.2015

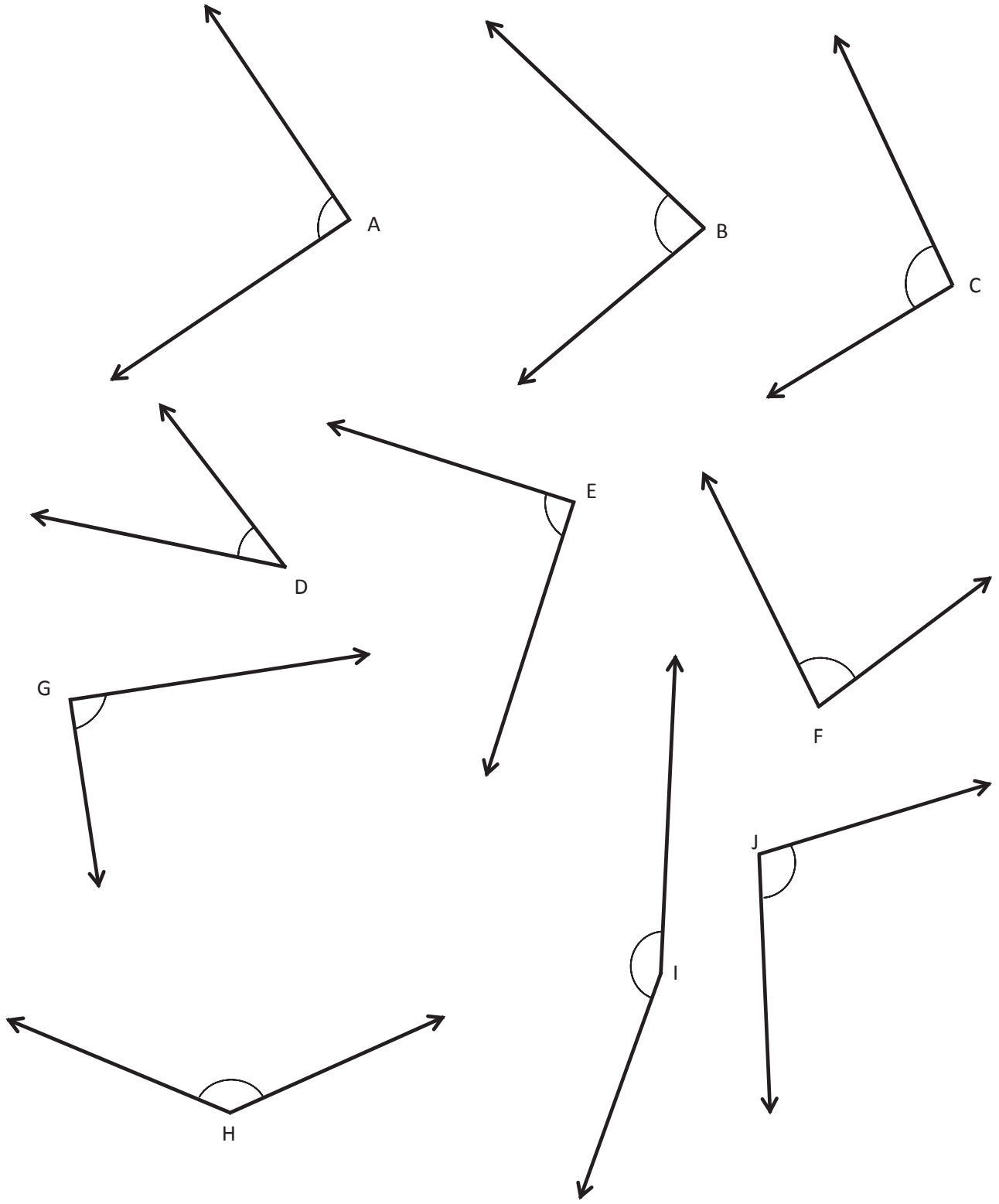

_____

angles

This work is derived from Eureka Math ™ and licensed by Great Minds. ©2015 Great Minds. eureka-math.org
G4-M4-SE-1.3.0-05.2015

Name _____ Date _____

1.

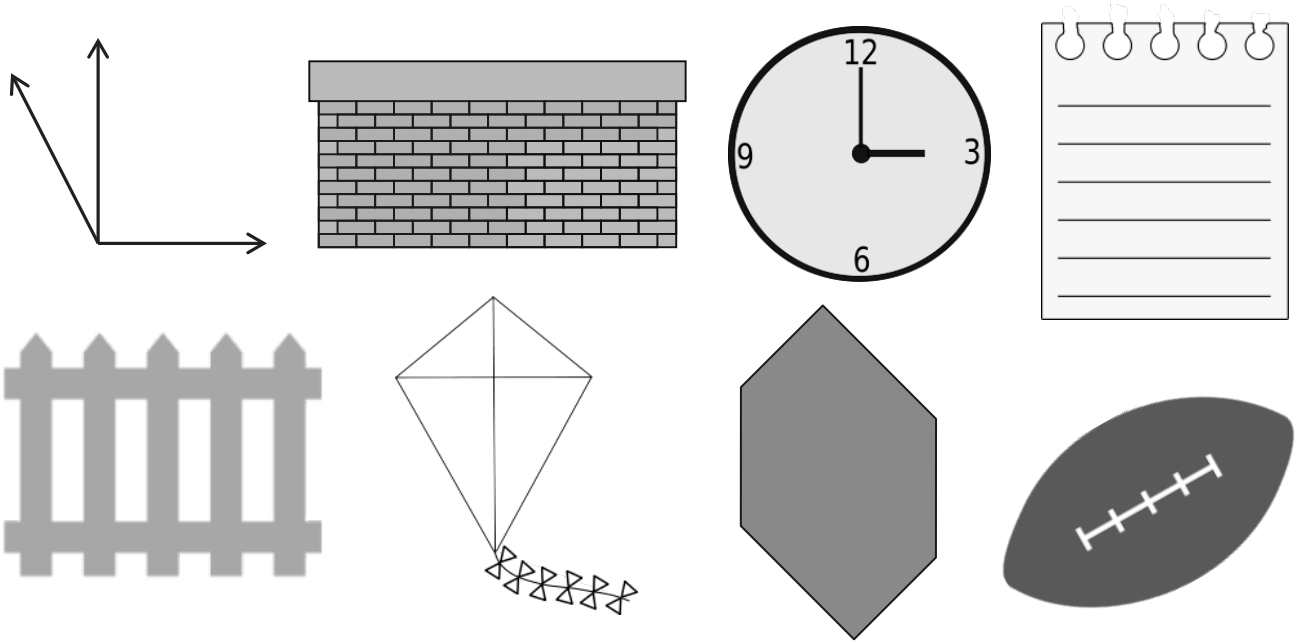

On each object, trace at least one pair of lines that appear to be perpendicular.

2. How do you know if two lines are perpendicular?

3.

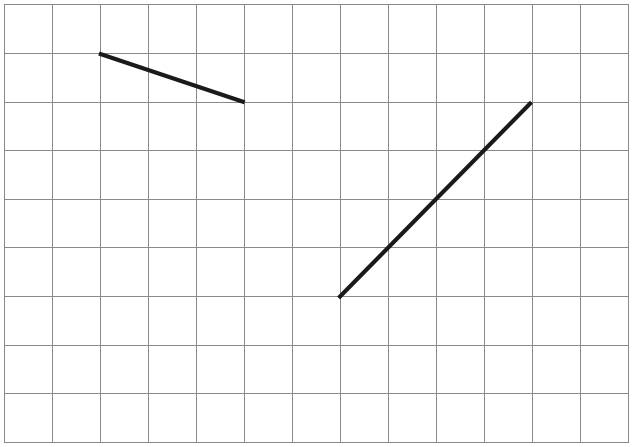

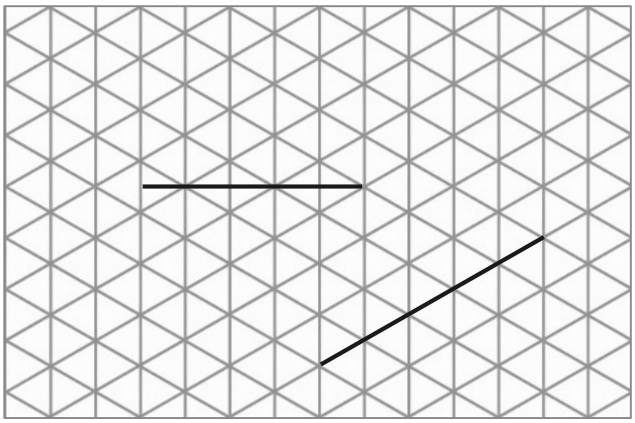

In the square and triangular grids below, use the given segments in each grid to draw a segment that is perpendicular using a straightedge.

This work is derived from Eureka Math ™ and licensed by Great Minds. ©2015 Great Minds. eureka-math.org
G4-M4-SE-1.3.0-05.2015

4. Use the right angle template that you created in class to determine which of the following figures have a right angle. Mark each right angle with a small square. For each right angle you find, name the corresponding pair of perpendicular sides. (Problem 4(a) has been started for you.)

a.

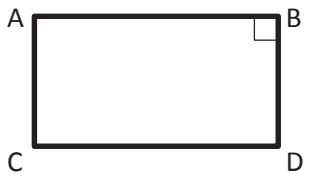

$\overline{AB} \perp \overline{BD}$

b.

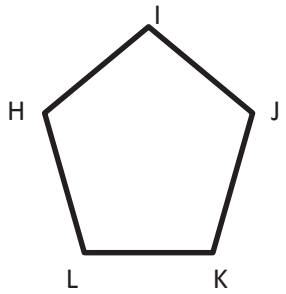

c.

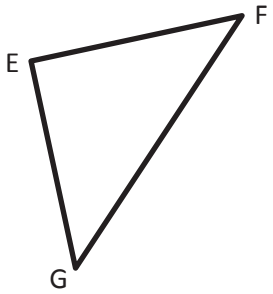

d.

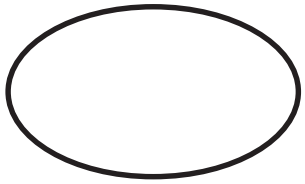

e.

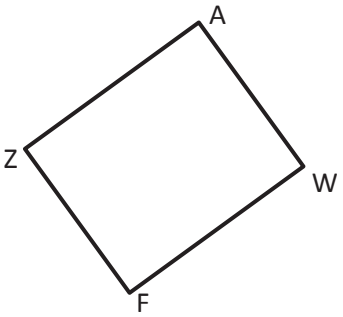

f.

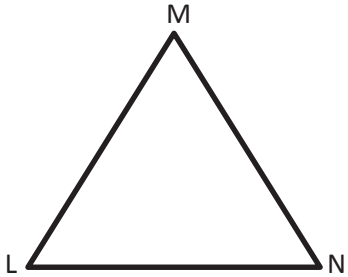

g.

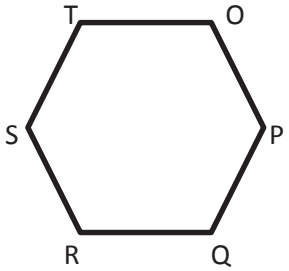

h.

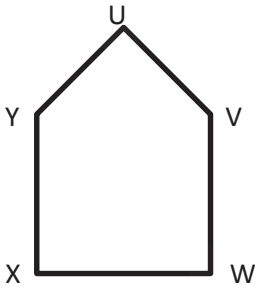

This work is derived from Eureka Math ™ and licensed by Great Minds. ©2015 Great Minds. eureka-math.org
G4-M4-SE-1.3.0-05.2015

5.

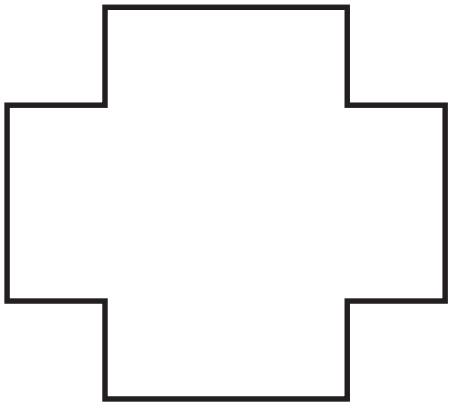

Mark each right angle on the following figure with a small square. (Note: A right angle does not have to be inside the figure.) How many pairs of perpendicular sides does this figure have?

6. True or false? Shapes that have at least one right angle also have at least one pair of perpendicular sides. Explain your thinking.

This work is derived from Eureka Math ™ and licensed by Great Minds. ©2015 Great Minds. eureka-math.org
G4-M4-SE-1.3.0-05.2015

Name _____ Date _____

1.

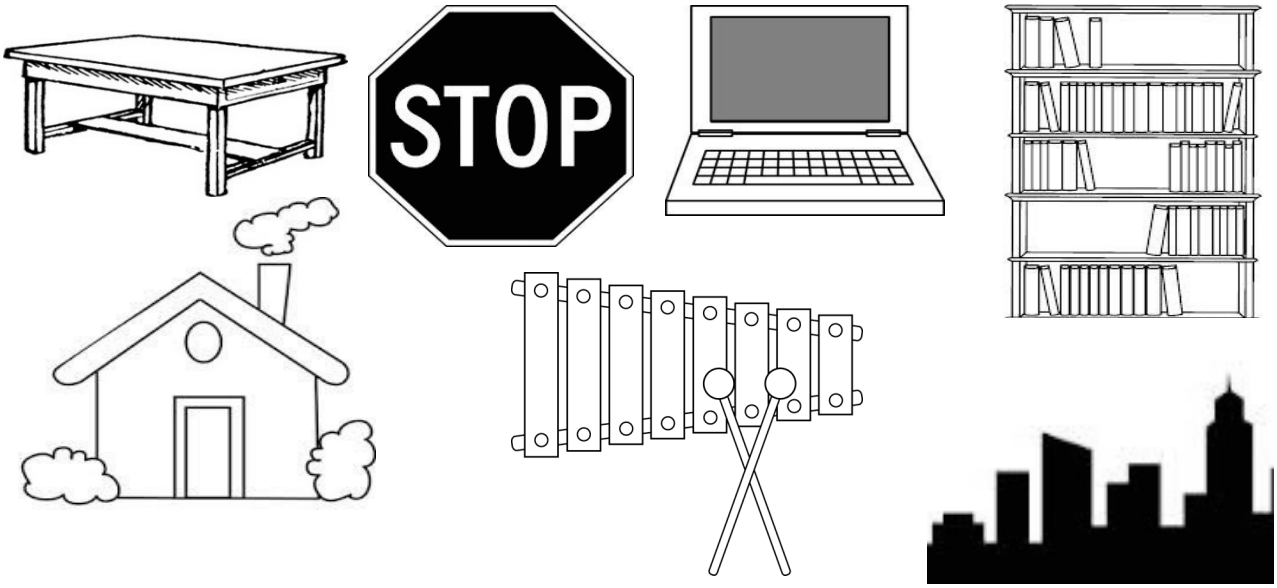

On each object, trace at least one pair of lines that appear to be perpendicular.

2. How do you know if two lines are perpendicular?

3.

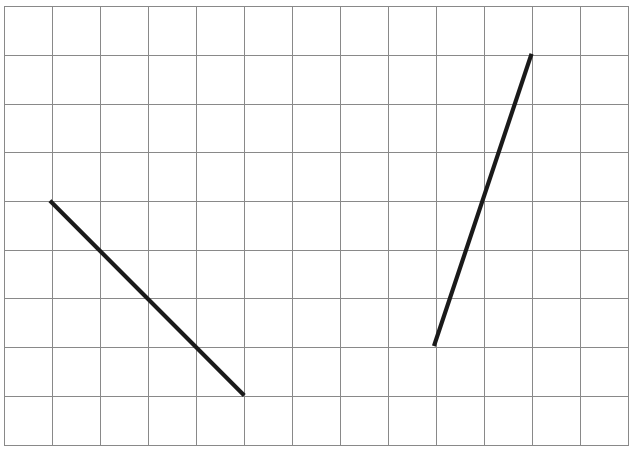

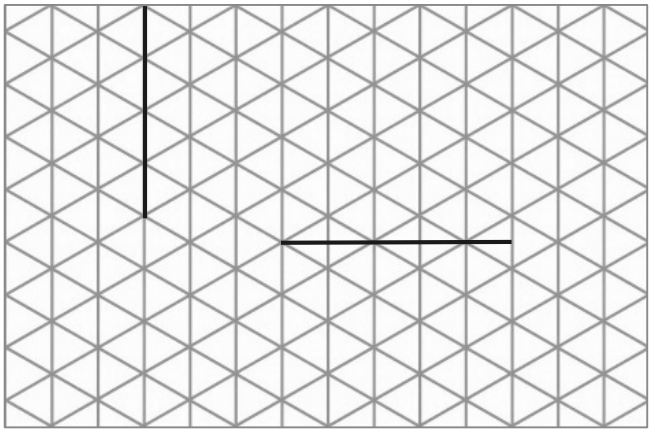

In the square and triangular grids below, use the given segments in each grid to draw a segment that is perpendicular. Use a straightedge.

This work is derived from Eureka Math ™ and licensed by Great Minds. ©2015 Great Minds. eureka-math.org
G4-M4-SE-1.3.0-05.2015

4. Use the right angle template that you created in class to determine which of the following figures have a right angle. Mark each right angle with a small square. For each right angle you find, name the corresponding pair of perpendicular sides. (Problem 4(a) has been started for you.)

a.

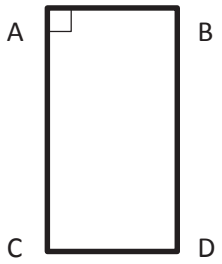

$\overline{CA} \perp \overline{AB}$

b.

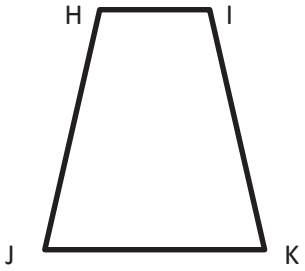

c.

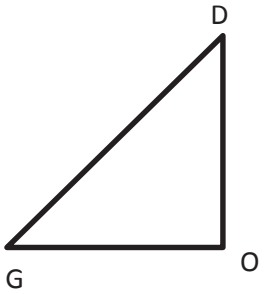

d.

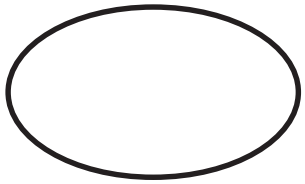

e.

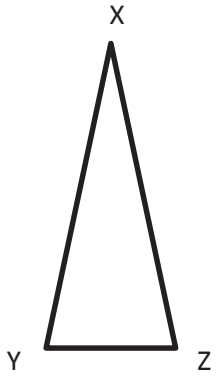

f.

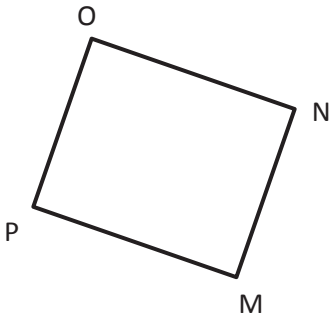

g.

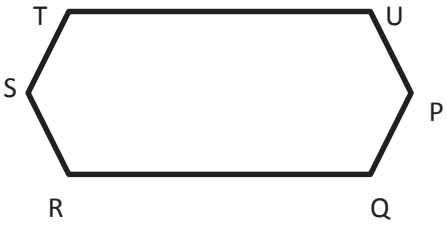

h.

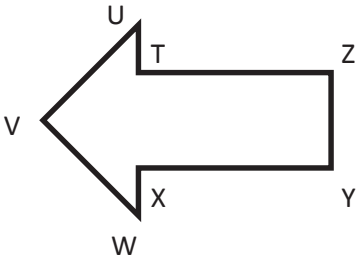

This work is derived from Eureka Math ™ and licensed by Great Minds. ©2015 Great Minds. eureka-math.org
G4-M4-SE-1.3.0-05.2015

5.

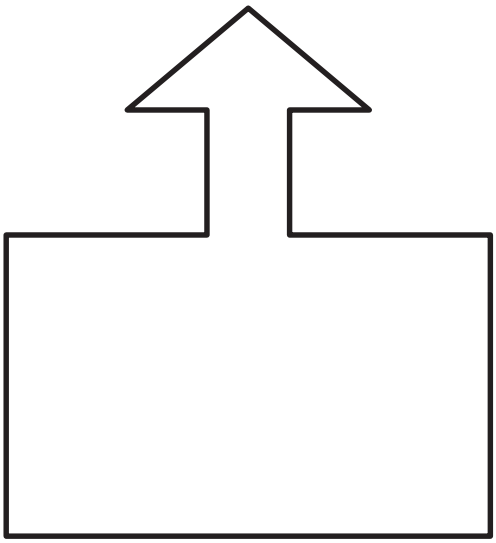

Use your right angle template as a guide, and mark each right angle in the following figure with a small square. (Note: A right angle does not have to be inside the figure.) How many pairs of perpendicular sides does this figure have?

6. True or false? Shapes that have no right angles also have no perpendicular segments. Draw some figures to help explain your thinking.

This work is derived from Eureka Math ™ and licensed by Great Minds. ©2015 Great Minds. eureka-math.org
G4-M4-SE-1.3.0-05.2015

Name _____ Date _____

1.

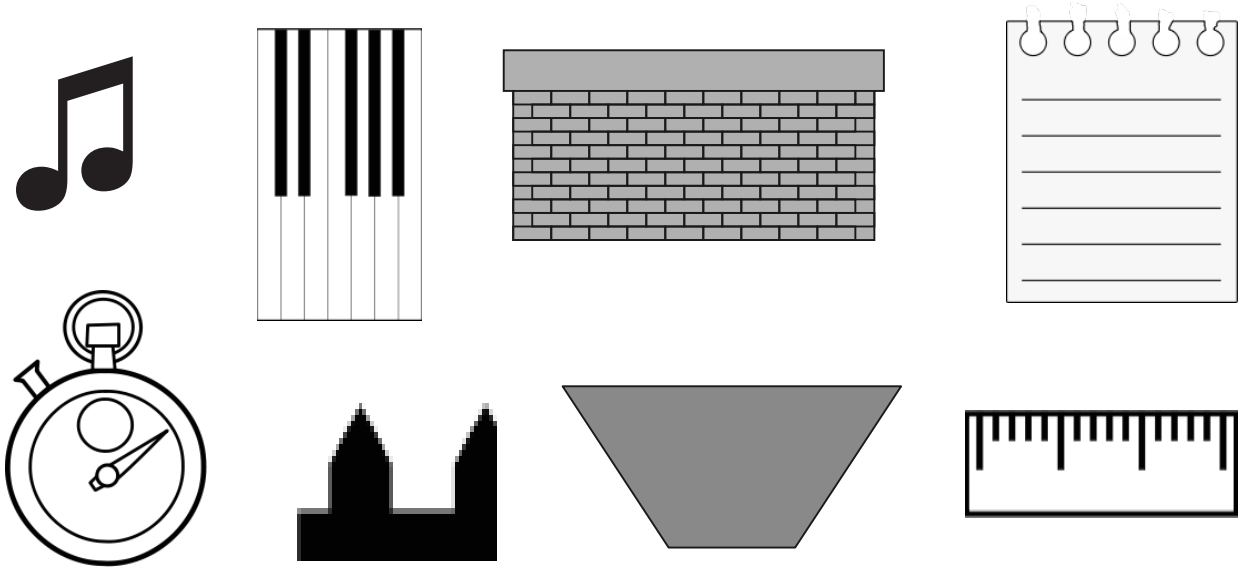

On each object, trace at least one pair of lines that appear to be parallel.

2. How do you know if two lines are parallel?

3.

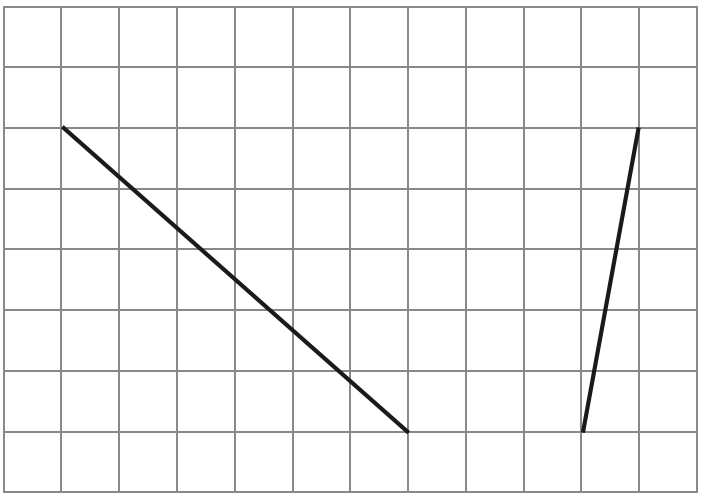

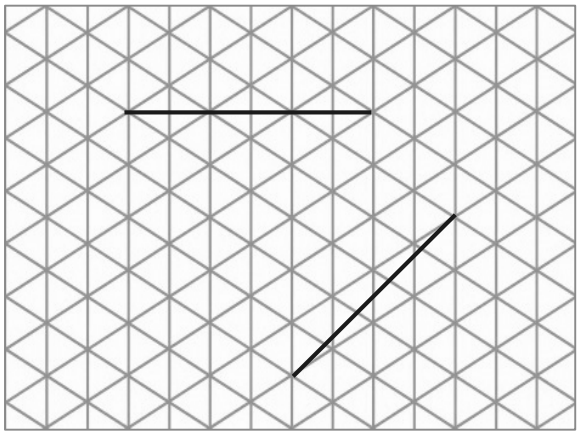

In the square and triangular grids below, use the given segments in each grid to draw a segment that is parallel using a straightedge.

This work is derived from Eureka Math ™ and licensed by Great Minds. ©2015 Great Minds. eureka-math.org
G4-M4-SE-1.3.0-05.2015

4. Determine which of the following figures have sides that are parallel by using a straightedge and the right angle template that you created. Circle the letter of the shapes that have at least one pair of parallel sides. Mark each pair of parallel sides with arrowheads, and then identify the parallel sides with a statement modeled after the one in 4(a).

a.

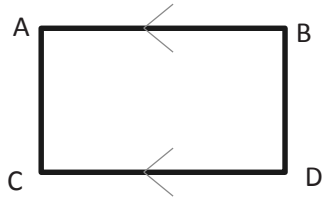

$\overline{AB} \parallel \overline{CD}$

b.

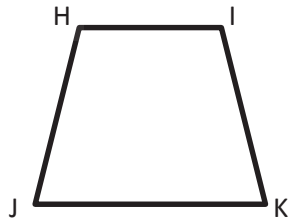

c.

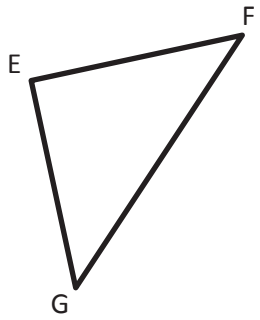

d.

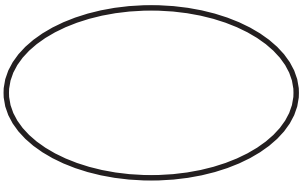

e.

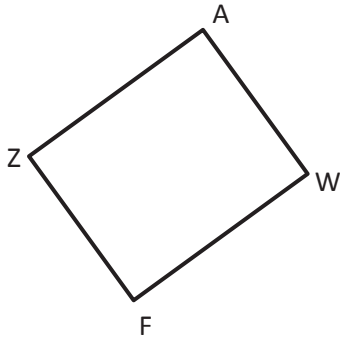

f.

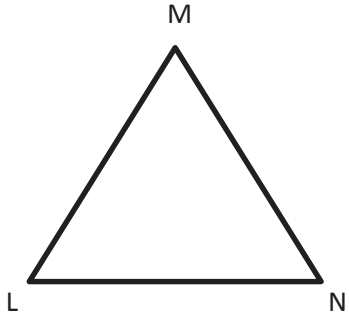

g.

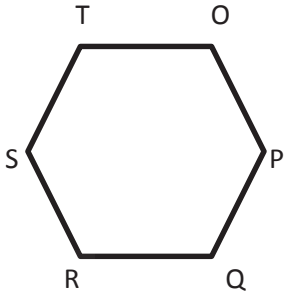

h.

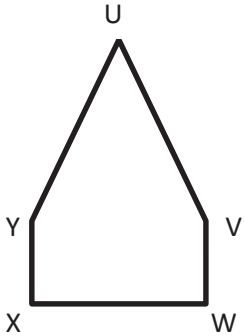

This work is derived from Eureka Math ™ and licensed by Great Minds. ©2015 Great Minds. eureka-math.org
G4-M4-SE-1.3.0-05.2015

5. True or false? A triangle cannot have sides that are parallel. Explain your thinking.

6.

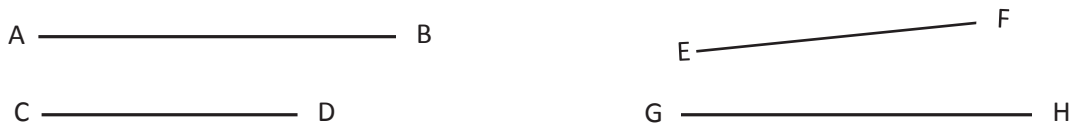

Explain why $\overline{AB}$ and $\overline{CD}$ are parallel, but $\overline{EF}$ and $\overline{GH}$ are not.

7. Draw a line using your straightedge. Now, use your right angle template and straightedge to construct a line parallel to the first line you drew.

This work is derived from Eureka Math ™ and licensed by Great Minds. ©2015 Great Minds. eureka-math.org
G4-M4-SE-1.3.0-05.2015

Name _____ Date _____

1.

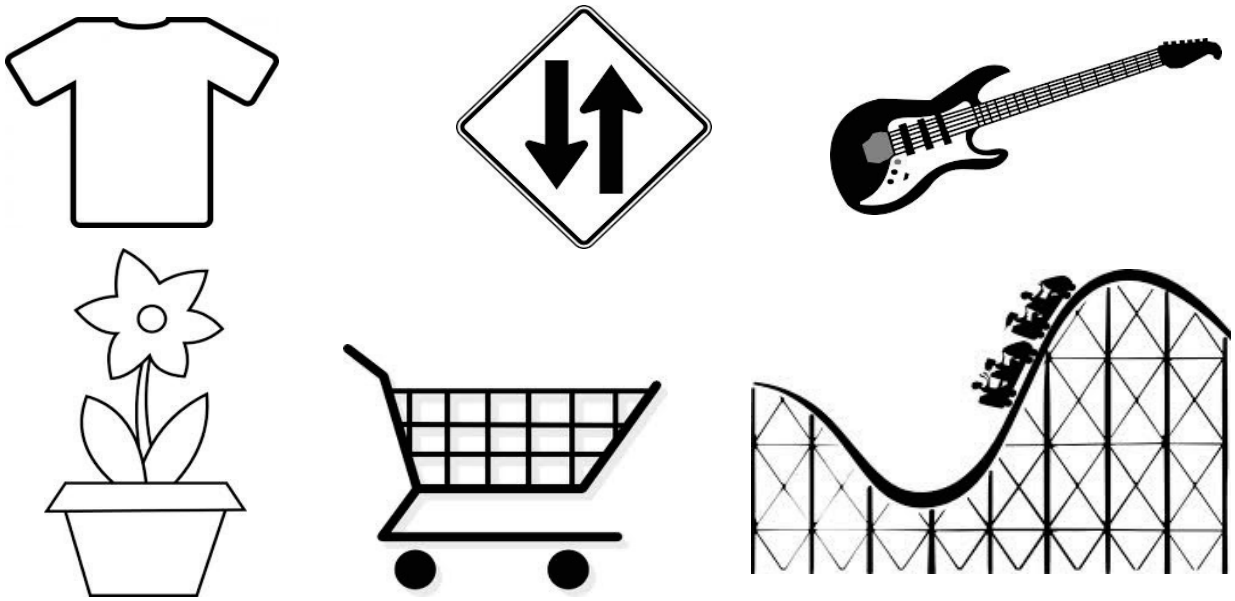

On each object, trace at least one pair of lines that appear to be parallel.

2. How do you know if two lines are parallel?

3.

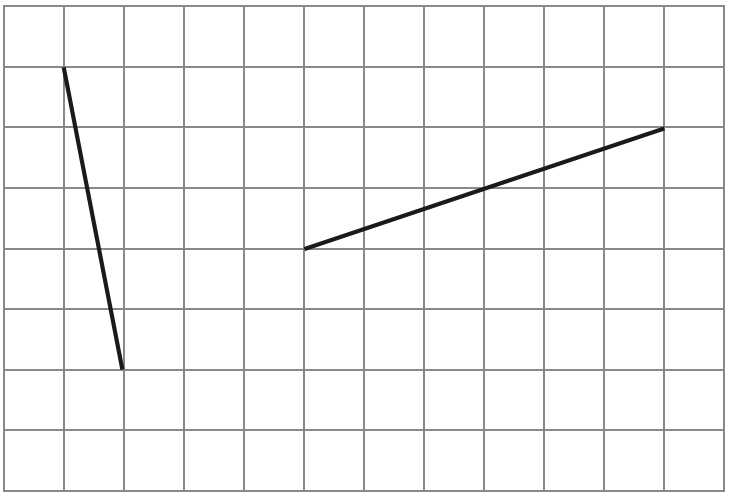

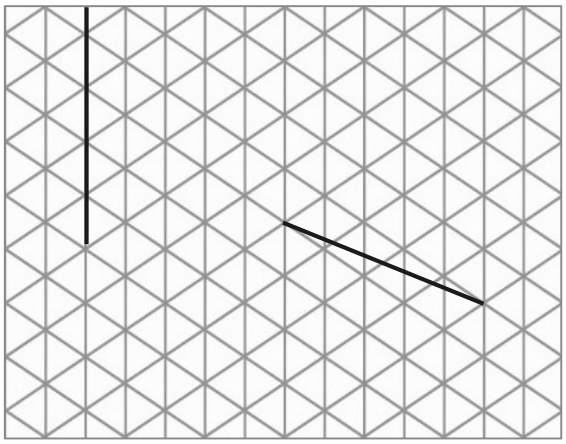

In the square and triangular grids below, use the given segments in each grid to draw a segment that is parallel using a straightedge.

This work is derived from Eureka Math ™ and licensed by Great Minds. ©2015 Great Minds. eureka-math.org
G4-M4-SE-1.3.0-05.2015

4. Determine which of the following figures have sides that are parallel by using a straightedge and the right angle template that you created. Circle the letter of the shapes that have at least one pair of parallel sides. Mark each pair of parallel sides with arrows, and then identify the parallel sides with a statement modeled after the one in 4(a).

a.

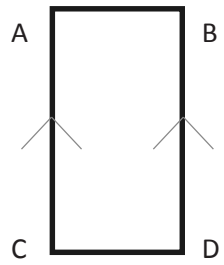

$\overline{AC} \parallel \overline{BD}$

b.

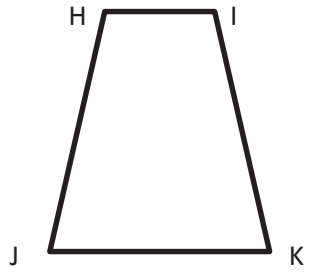

c.

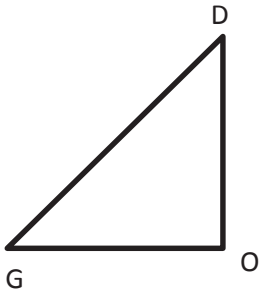

d.

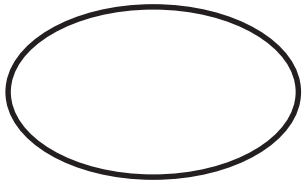

e.

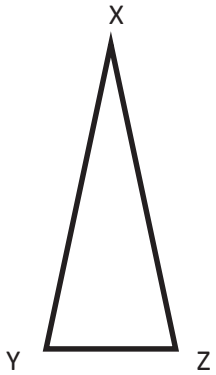

f.

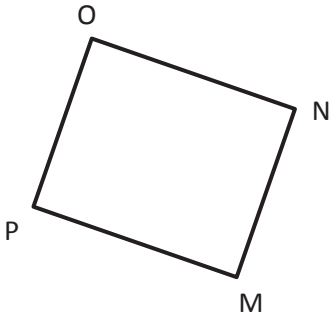

g.

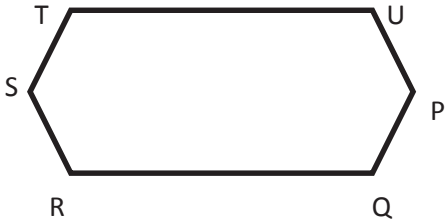

h.

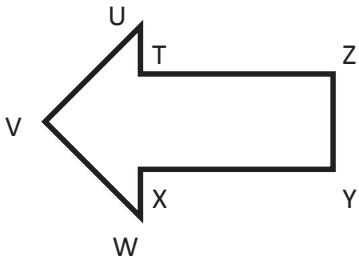

This work is derived from Eureka Math ™ and licensed by Great Minds. ©2015 Great Minds. eureka-math.org
G4-M4-SE-1.3.0-05.2015

5. True or false? All shapes with a right angle have sides that are parallel. Explain your thinking.

6.

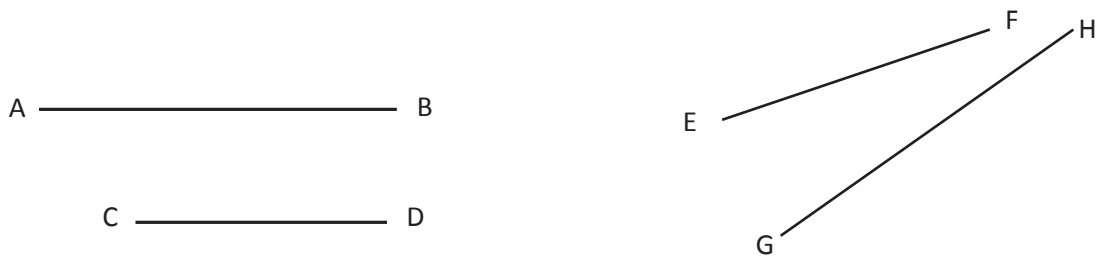

Explain why $\overline{AB}$ and $\overline{CD}$ are parallel, but $\overline{EF}$ and $\overline{GH}$ are not.

7. Draw a line using your straightedge. Now, use your right angle template and straightedge to construct a line parallel to the first line you drew.

This work is derived from Eureka Math ™ and licensed by Great Minds. ©2015 Great Minds. eureka-math.org
G4-M4-SE-1.3.0-05.2015

Name _____ Date _____

1. Make a list of the measures of the benchmark angles you drew, starting with Set A. Round each angle measure to the nearest 5°. Both sets have been started for you.

   a. Set A: 45°, 90°,

   b. Set B: 30°, 60°,

2. Circle any angle measures that appear on both lists. What do you notice about them?

3. List the angle measures from Problem 1 that are acute. Trace each angle with your finger as you say its measurement.

4. List the angle measures from Problem 1 that are obtuse. Trace each angle with your finger as you say its measurement.

This work is derived from Eureka Math ™ and licensed by Great Minds. ©2015 Great Minds. eureka-math.org
G4-M4-SE-1.3.0-05.2015

5. We found out today that 1° is $\frac{1}{360}$ of a whole turn. It is 1 out of 360°. That means a 2° angle is $\frac{2}{360}$ of a whole turn. What fraction of a whole turn is each of the benchmark angles you listed in Problem 1?

6. How many 45° angles does it take to make a full turn?

7. How many 30° angles does it take to make a full turn?

8. If you didn't have a protractor, how could you reconstruct a quarter of it from 0° to 90°?

This work is derived from Eureka Math ™ and licensed by Great Minds. ©2015 Great Minds. eureka-math.org
G4-M4-SE-1.3.0-05.2015

Name _____ Date _____

1. Identify the measures of the following angles.

a.

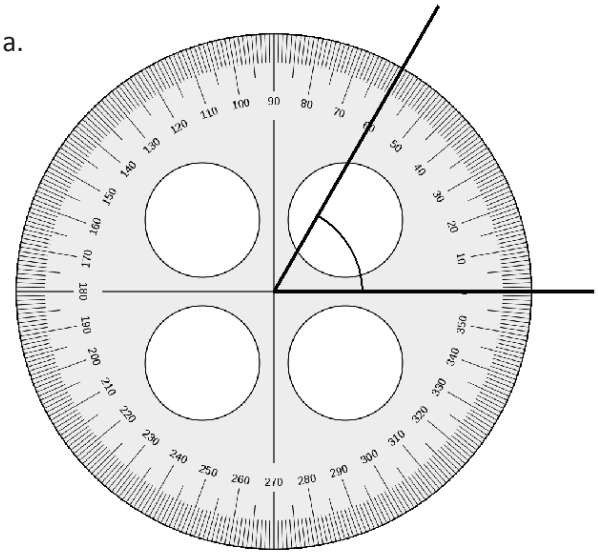

b.

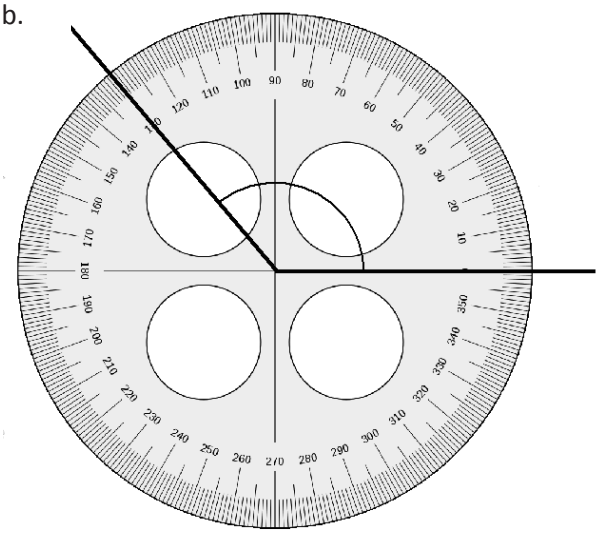

c.

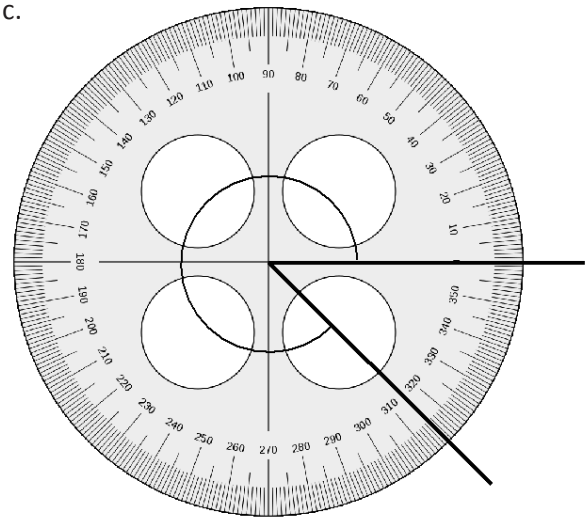

d.

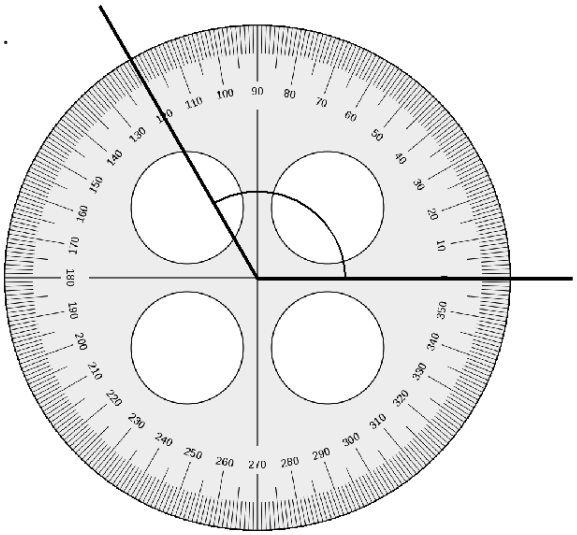

This work is derived from Eureka Math ™ and licensed by Great Minds. ©2015 Great Minds. eureka-math.org
G4-M4-SE-1.3.0-05.2015

2. If you didn't have a protractor, how could you construct one? Use words, pictures, or numbers to explain in the space below.

This work is derived from Eureka Math ™ and licensed by Great Minds. ©2015 Great Minds. eureka-math.org
G4-M4-SE-1.3.0-05.2015

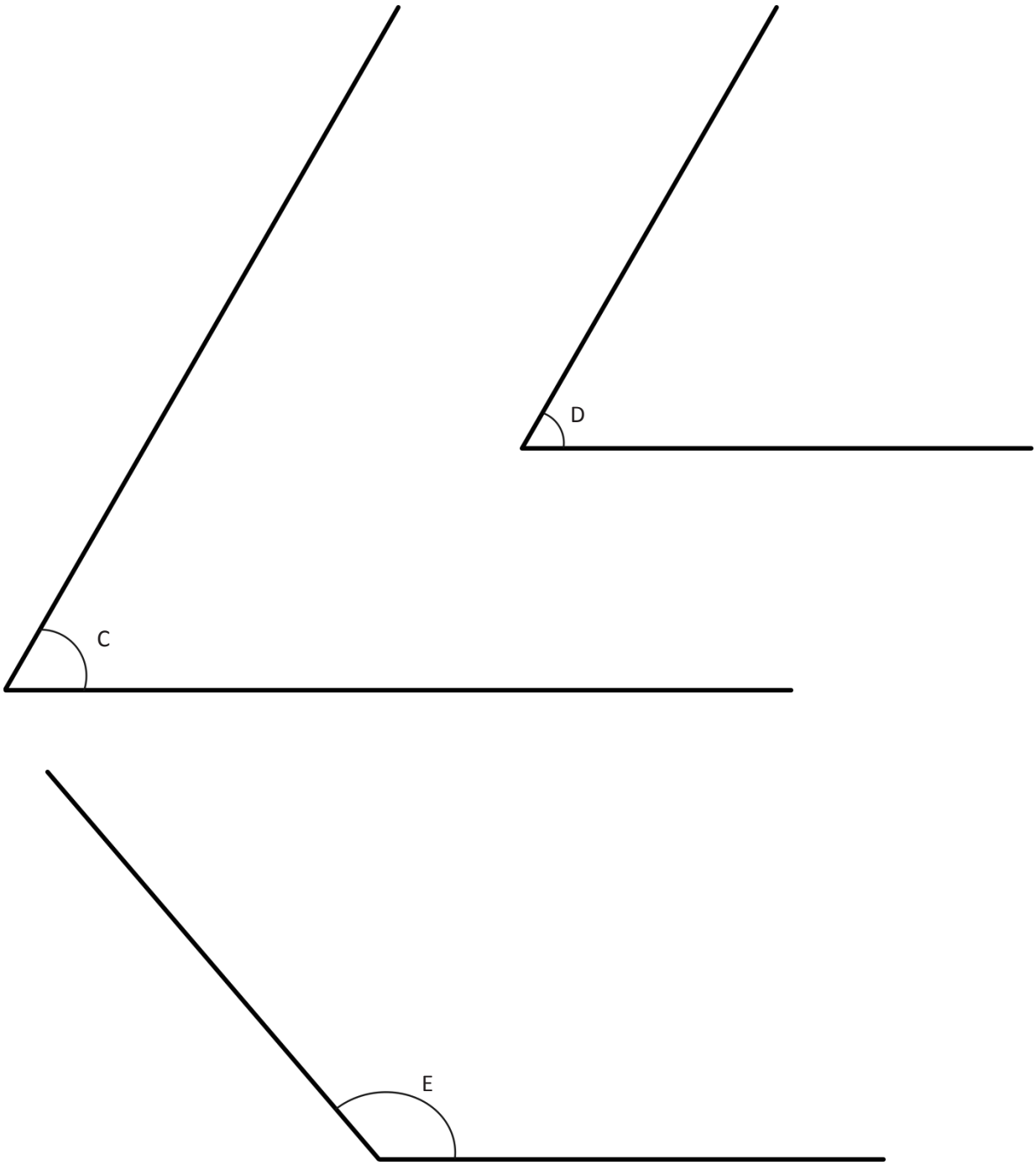

Name _____ Date _____

This work is derived from Eureka Math ™ and licensed by Great Minds. ©2015 Great Minds. eureka-math.org
G4-M4-SE-1.3.0-05.2015

Name _____ Date _____

1. Use a protractor to measure the angles, and then record the measurements in degrees.

a.

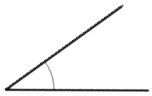

b.

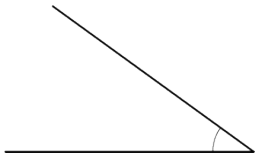

c.

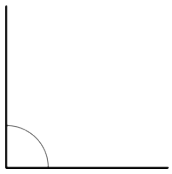

d.

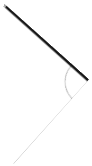

This work is derived from Eureka Math ™ and licensed by Great Minds. ©2015 Great Minds. eureka-math.org
G4-M4-SE-1.3.0-05.2015

e.

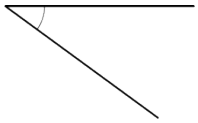

f.

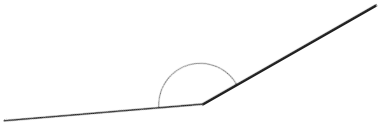

g.

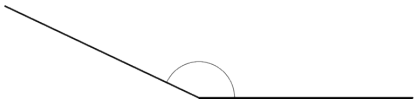

h.

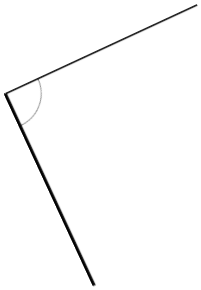

i.

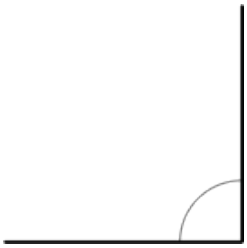

j.

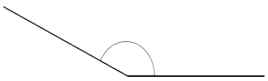

This work is derived from Eureka Math ™ and licensed by Great Minds. ©2015 Great Minds. eureka-math.org
G4-M4-SE-1.3.0-05.2015

2. a.

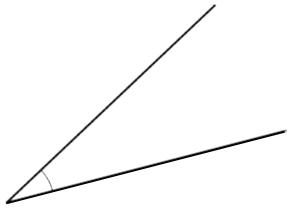

Use three different-size protractors to measure the angle. Extend the lines as needed using a straightedge.

Protractor #1: _____ °

Protractor #2: _____ °

Protractor #3: _____ °

b. What do you notice about the measurement of the above angle using each of the protractors?

3. Use a protractor to measure each angle. Extend the length of the segments as needed. When you extend the segments, does the angle measure stay the same? Explain how you know.

a.

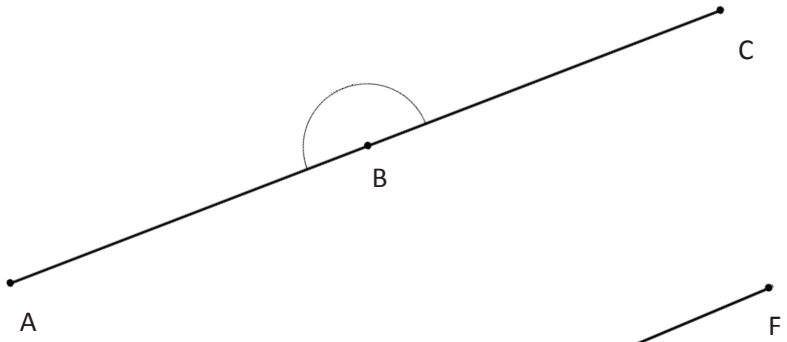

b.

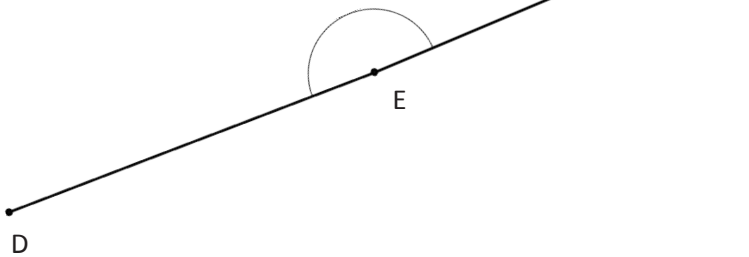

This work is derived from Eureka Math ™ and licensed by Great Minds. ©2015 Great Minds. eureka-math.org
G4-M4-SE-1.3.0-05.2015

Name _____ Date _____

1. Use a protractor to measure the angles, and then record the measurements in degrees.

a.

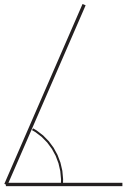

b.

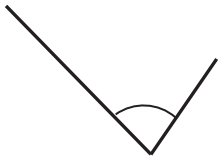

c.

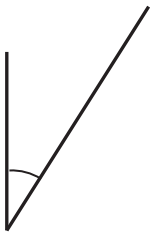

d.

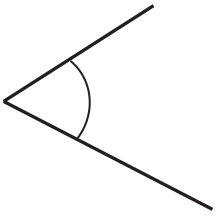

This work is derived from Eureka Math ™ and licensed by Great Minds. ©2015 Great Minds. eureka-math.org
G4-M4-SE-1.3.0-05.2015

e.

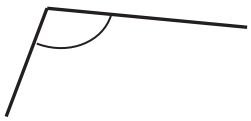

f.

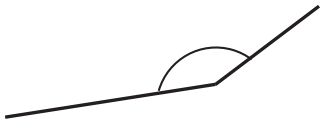

g.

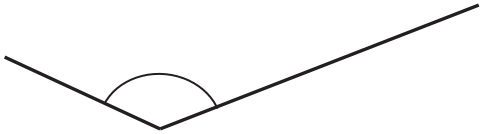

h.

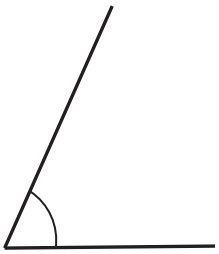

i.

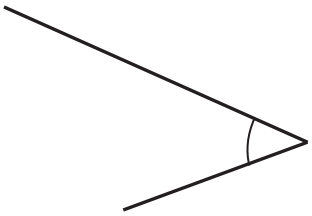

j.

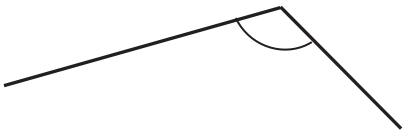

This work is derived from Eureka Math ™ and licensed by Great Minds. ©2015 Great Minds. eureka-math.org
G4-M4-SE-1.3.0-05.2015

2.

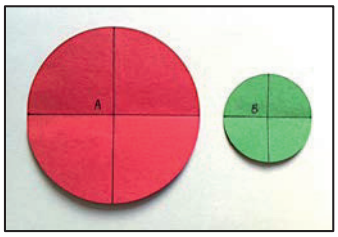

Using the green and red circle cutouts from today's lesson, explain to someone at home how the cutouts can be used to show that the angle measures are the same even though the circles are different sizes. Write words to explain what you told him or her.

3. Use a protractor to measure each angle. Extend the length of the segments as needed. When you extend the segments, does the angle measure stay the same? Explain how you know.

a.

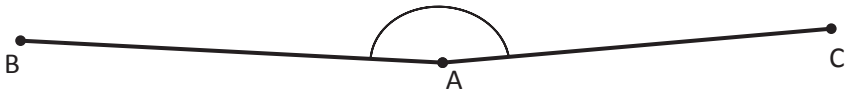

b.

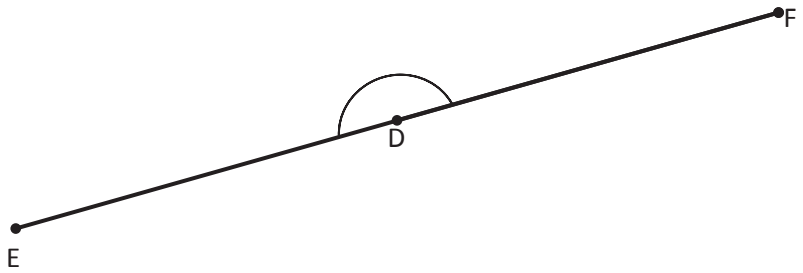

This work is derived from Eureka Math ™ and licensed by Great Minds. ©2015 Great Minds. eureka-math.org
G4-M4-SE-1.3.0-05.2015

Name _____ Date _____

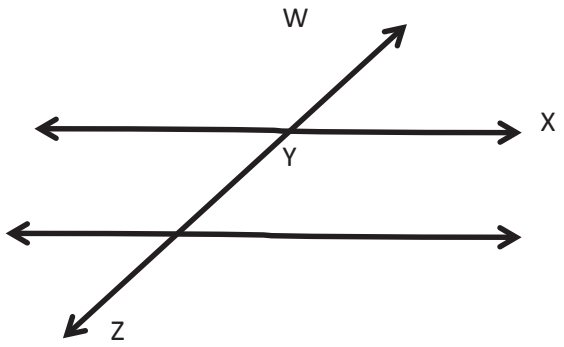

Figure 1

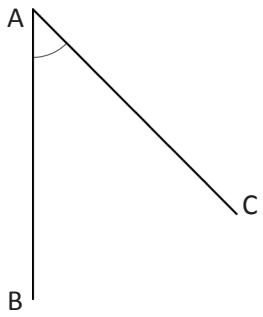

Figure 2

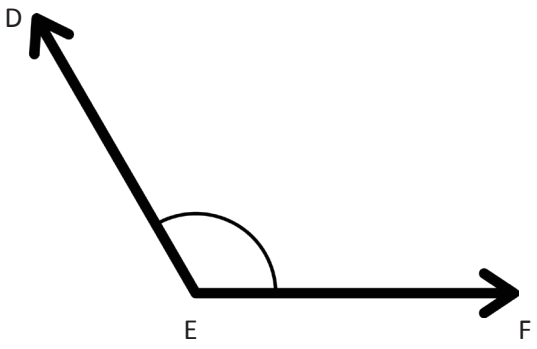

Figure 3

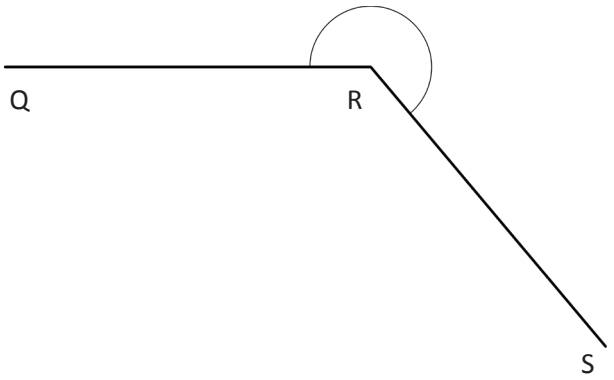

Figure 4

This work is derived from Eureka Math ™ and licensed by Great Minds. ©2015 Great Minds. eureka-math.org
G4-M4-SE-1.3.0-05.2015

Name _____ Date _____

Construct angles that measure the given number of degrees. For Problems 1–4, use the ray shown as one of the rays of the angle with its endpoint as the vertex of the angle. Draw an arc to indicate the angle that was measured.

1. 30°

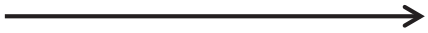

2. 65°

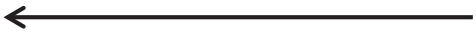

3.

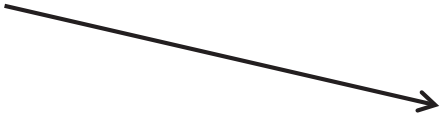

115°

4.

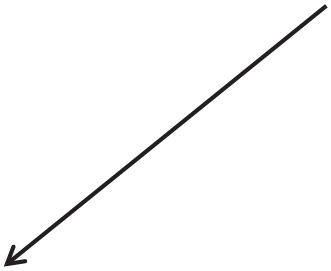

135°

This work is derived from Eureka Math ™ and licensed by Great Minds. ©2015 Great Minds. eureka-math.org
G4-M4-SE-1.3.0-05.2015

5. 5°

6. 175°

7. 27°

8. 117°

9. 48°

10. 132°

This work is derived from Eureka Math ™ and licensed by Great Minds. ©2015 Great Minds. eureka-math.org
G4-M4-SE-1.3.0-05.2015

Name _____ Date _____

Construct angles that measure the given number of degrees. For Problems 1–4, use the ray shown as one of the rays of the angle with its endpoint as the vertex of the angle. Draw an arc to indicate the angle that was measured.

1. 25°

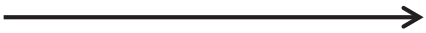

2. 85°

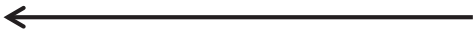

3.

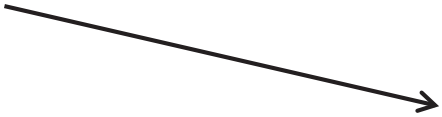

140°

4. 83°

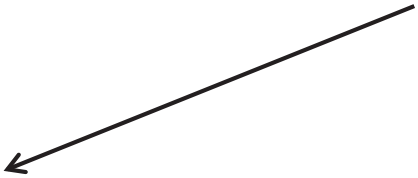

This work is derived from Eureka Math ™ and licensed by Great Minds. ©2015 Great Minds. eureka-math.org
G4-M4-SE-1.3.0-05.2015

5. 108°

6. 72°

7. 25°

8. 155°

9. 45°

10. 135°

This work is derived from Eureka Math ™ and licensed by Great Minds. ©2015 Great Minds. eureka-math.org
G4-M4-SE-1.3.0-05.2015

Name _____ Date _____

1.

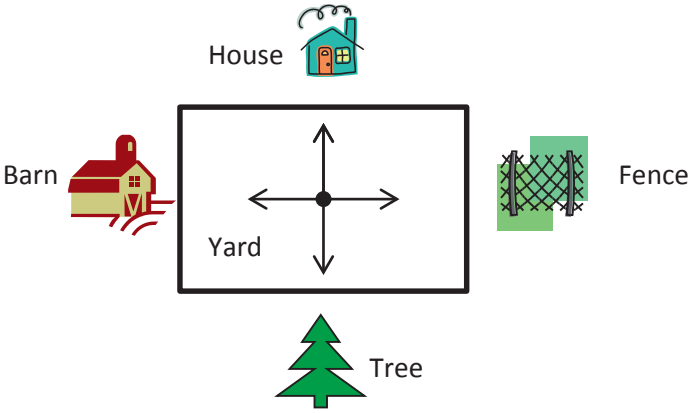

Joe, Steve, and Bob stood in the middle of the yard and faced the house. Joe turned 90° to the right. Steve turned 180° to the right. Bob turned 270° to the right. Name the object that each boy is now facing.

   Joe _____

   Steve _____

   Bob _____

2.

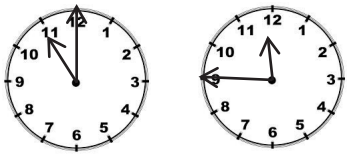

Monique looked at the clock at the beginning of class and at the end of class. How many degrees did the minute hand turn from the beginning of class until the end?

Beginning End

3. The skater jumped into the air and did a 360. What does that mean?

4.

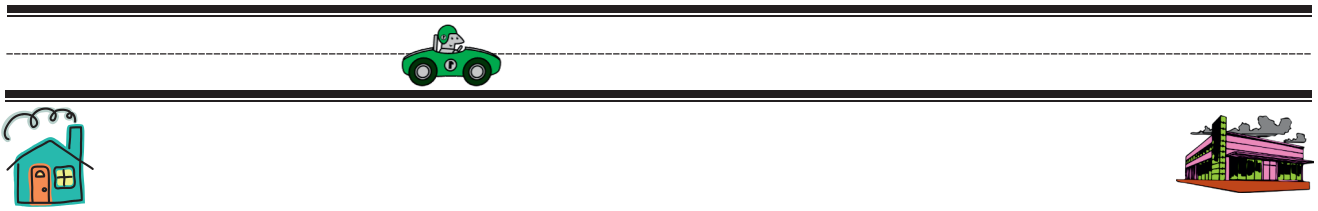

Mr. Martin drove away from his house without his wallet. He did a 180. Where is he heading now?

House Store

This work is derived from Eureka Math ™ and licensed by Great Minds. ©2015 Great Minds. eureka-math.org
G4-M4-SE-1.3.0-05.2015

5.

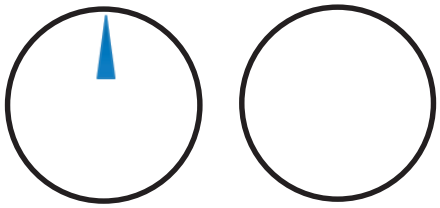

John turned the knob of the shower 270° to the right. Draw a picture showing the position of the knob after he turned it.

Before After

6.

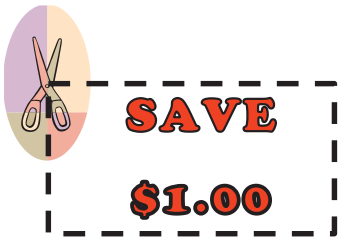

Barb used her scissors to cut out a coupon from the newspaper. How many quarter-turns does she need to turn the paper in order to stay on the lines?

7.

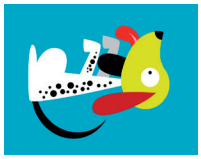

How many quarter-turns does the picture need to be rotated in order for it to be upright?

8.

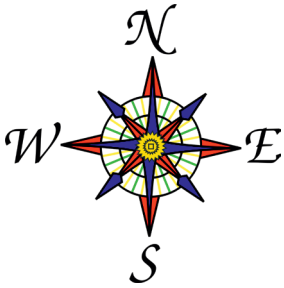

Meredith faced north. She turned 90° to the right, and then 180° more. In which direction is she now facing?

This work is derived from Eureka Math ™ and licensed by Great Minds. ©2015 Great Minds. eureka-math.org
G4-M4-SE-1.3.0-05.2015

Name _____ Date _____

1.

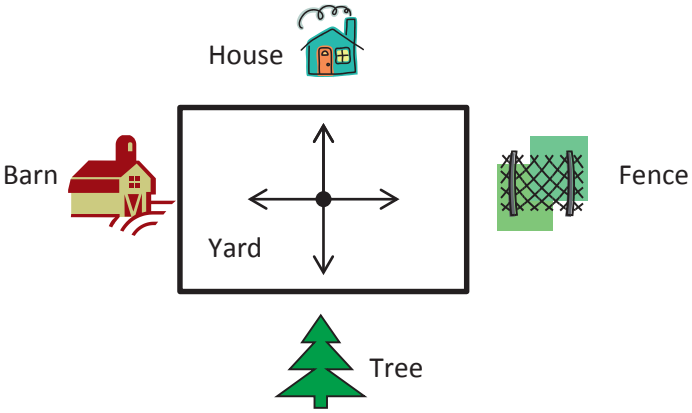

Jill, Shyan, and Barb stood in the middle of the yard and faced the barn. Jill turned 90° to the right. Shyan turned 180° to the left. Barb turned 270° to the left. Name the object that each girl is now facing.

Jill _____

Shyan _____

Barb _____

2.

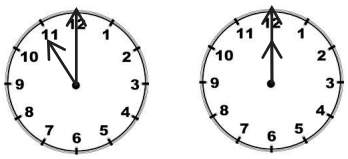

Allison looked at the clock at the beginning of class and at the end of class. How many degrees did the minute hand turn from the beginning of class until the end?

3. The snowboarder went off a jump and did a 180. In which direction was the snowboarder facing when he landed? How do you know?

4. As she drove down the icy road, Mrs. Campbell slammed on her brakes. Her car did a 360. Explain what happened to Mrs. Campbell's car.

This work is derived from Eureka Math ™ and licensed by Great Minds. ©2015 Great Minds. eureka-math.org
G4-M4-SE-1.3.0-05.2015

5.

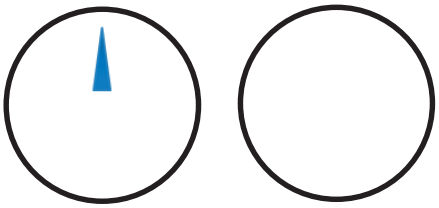

Jonah turned the knob of the stove two quarter-turns. Draw a picture showing the position of the knob after he turned it.

Before After

6.

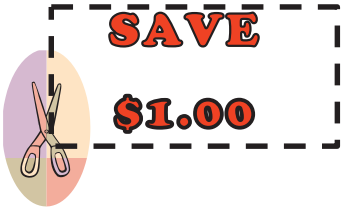

Betsy used her scissors to cut out a coupon from the newspaper. How many total quarter-turns will she need to rotate the paper in order to cut out the entire coupon?

7.

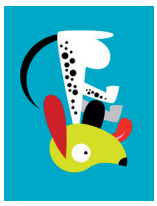

How many quarter-turns does the picture need to be rotated in order for it to be upright?

8.

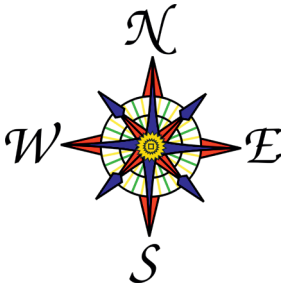

David faced north. He turned 180° to the right, and then 270° to the left. In which direction is he now facing?

This work is derived from Eureka Math ™ and licensed by Great Minds. ©2015 Great Minds. eureka-math.org
G4-M4-SE-1.3.0-05.2015

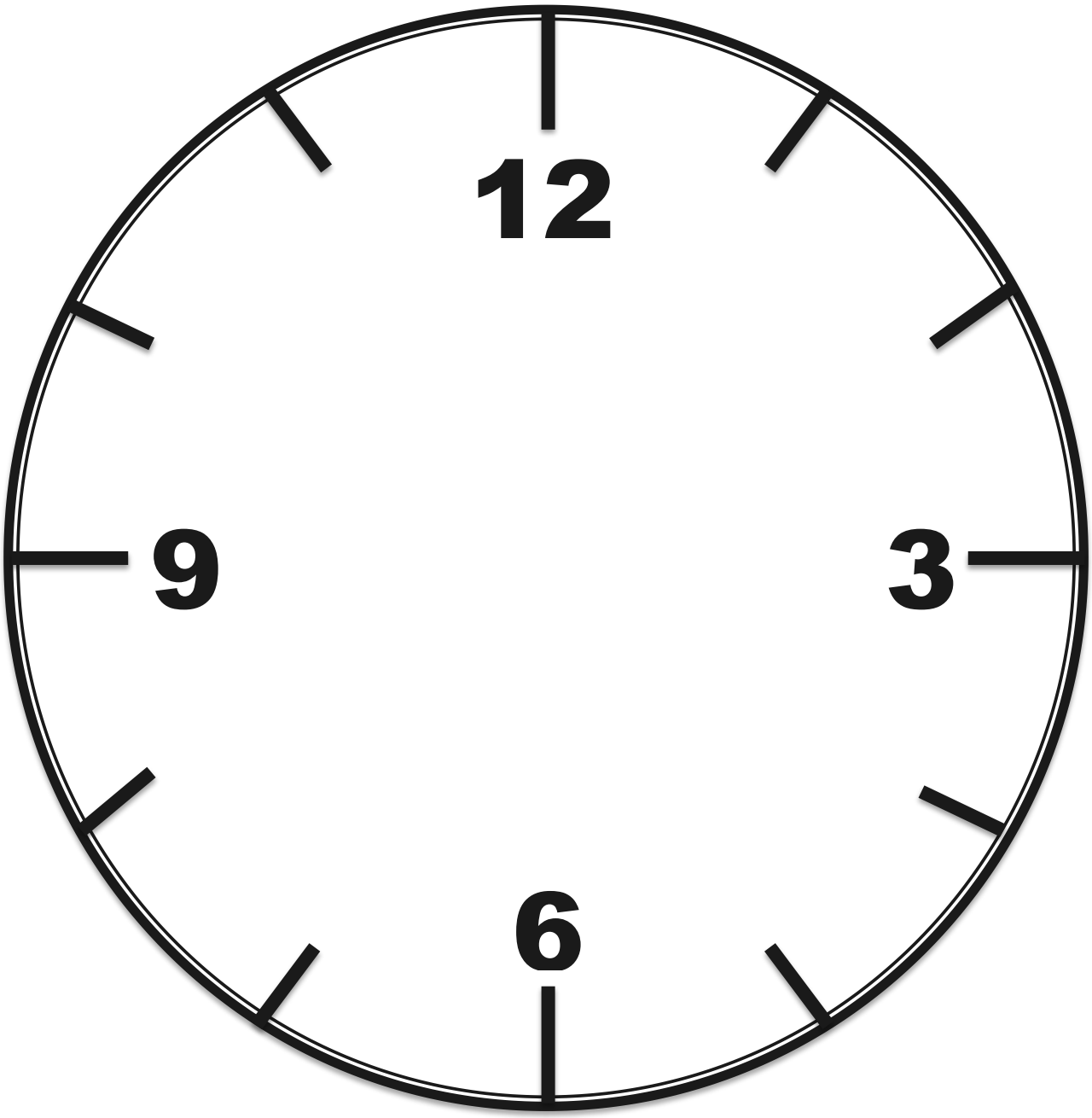

clock

This work is derived from Eureka Math ™ and licensed by Great Minds. ©2015 Great Minds. eureka-math.org
G4-M4-SE-1.3.0-05.2015

Name _____ Date _____

1. Complete the table.

Pattern block	Total number that fit around 1 vertex	One interior angle measures…	Sum of the angles around a vertex
a. 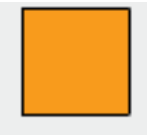		360° ÷ ____ = ____	____ + ____ + ____ + ____ = 360°
b. 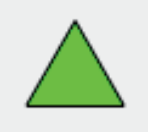			
c. 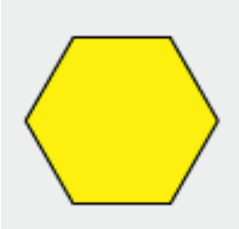			____ +____ + ____ = 360°
d. 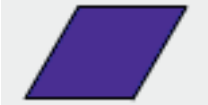 (Acute angle)			
e. 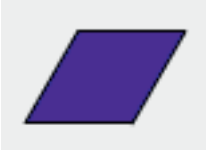 (Obtuse angle)			
f. 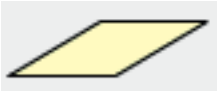 (Acute angle)			

This work is derived from Eureka Math ™ and licensed by Great Minds. ©2015 Great Minds. eureka-math.org
G4-M4-SE-1.3.0-05.2015

2. Find the measurements of the angles indicated by the arcs.

Pattern blocks	Angle measure	Addition sentence
a. 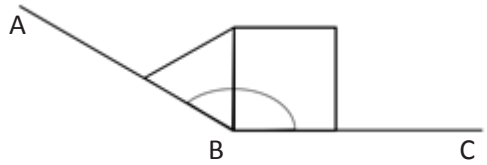		
b. 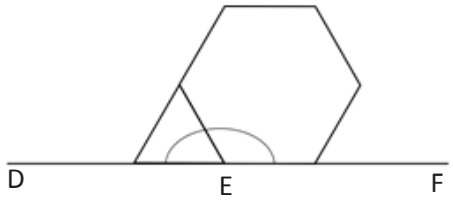		
c. 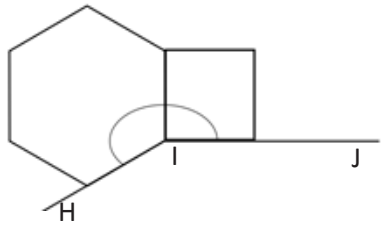		

3. Use two or more pattern blocks to figure out the measurements of the angles indicated by the arcs.

Pattern blocks	Angle measure	Addition sentence
a. 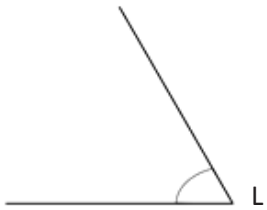		
b. 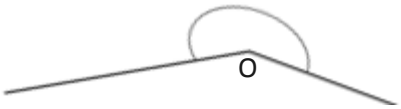		
c. 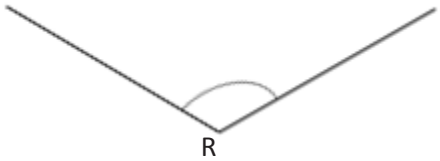		

This work is derived from Eureka Math ™ and licensed by Great Minds. ©2015 Great Minds. eureka-math.org
G4-M4-SE-1.3.0-05.2015

Name _____ Date _____

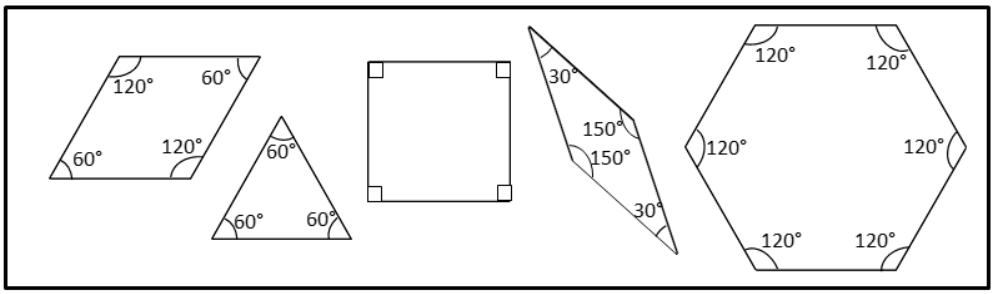

Sketch two different ways to compose the given angles using two or more pattern blocks.
Write an addition sentence to show how you composed the given angle.

1.

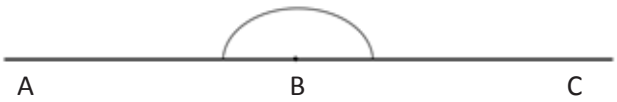

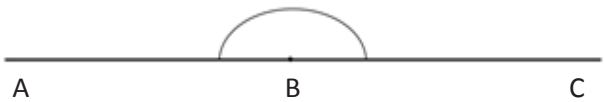

Points A, B, and C form a straight line.

180° = _____ 180° = _____

2.

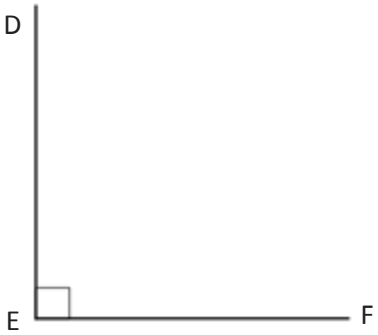

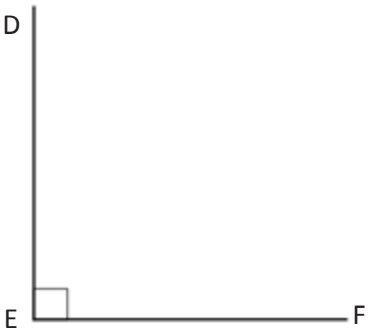

$\angle DEF$ = 90°

90° = _____ 90° = _____

This work is derived from Eureka Math ™ and licensed by Great Minds. ©2015 Great Minds. eureka-math.org
G4-M4-SE-1.3.0-05.2015

3.

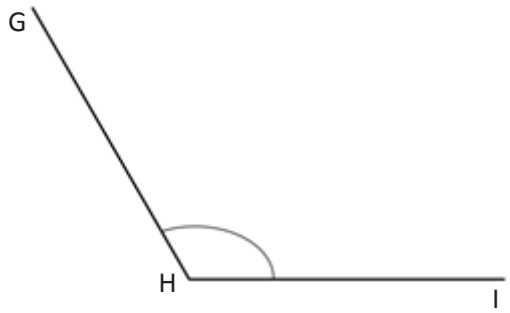

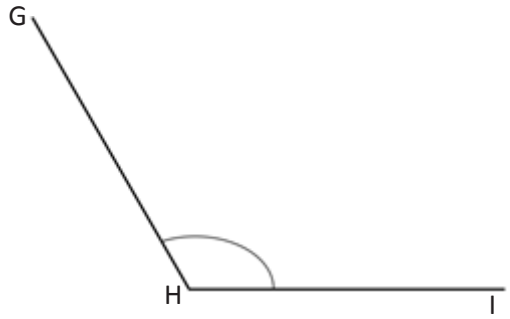

$\angle GHI$ = 120°

120° = _____

120° = _____

4.

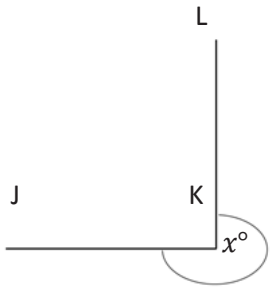

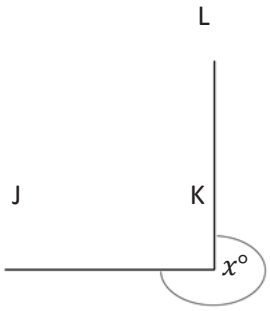

$x° = 270°$

270° = _____

270°= _____

5.

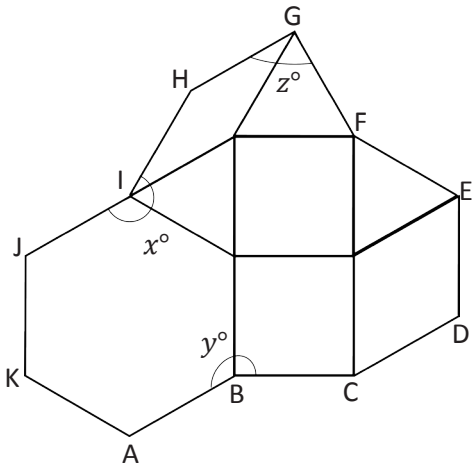

Micah built the following shape with his pattern blocks. Write an addition sentence for each angle indicated by an arc and solve. The first one is done for you.

a. $y° = 120° + 90°$

$y° = 210°$

b. $z° =$ _____

$z° =$ _____

c. $x° =$ _____

$x° =$ _____

This work is derived from Eureka Math ™ and licensed by Great Minds. ©2015 Great Minds. eureka-math.org
G4-M4-SE-1.3.0-05.2015

Name _____ Date _____

Write an equation, and solve for the measure of $\angle x$. Verify the measurement using a protractor.

1.

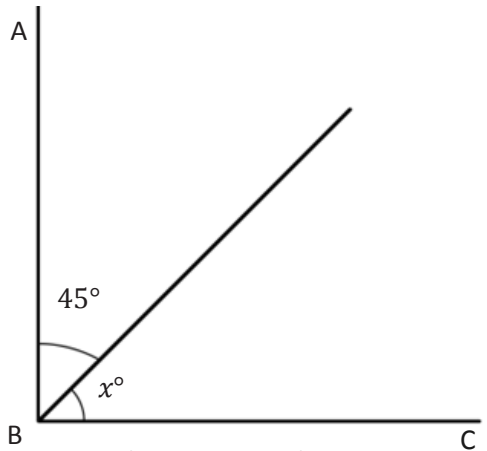

$\angle CBA$ is a right angle.

45° + _____ = 90°

x° = _____

2.

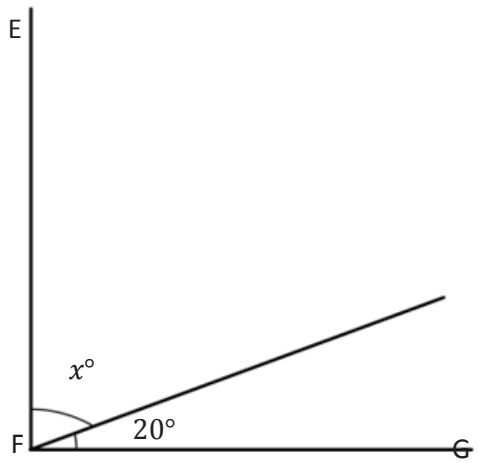

$\angle GFE$ is a right angle.

_____ + _____ = _____

x° = _____

3.

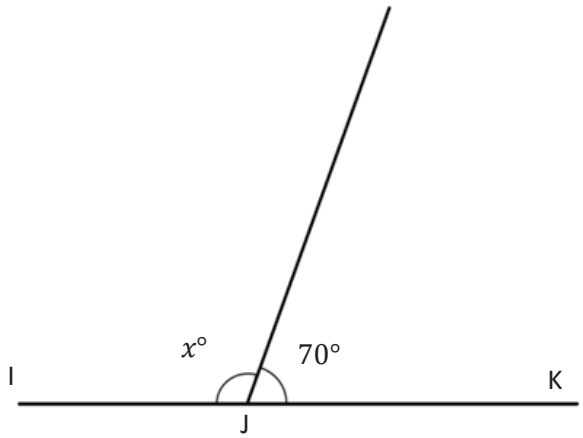

$\angle IJK$ is a straight angle.

_____ + 70° = 180°

x° = _____

4.

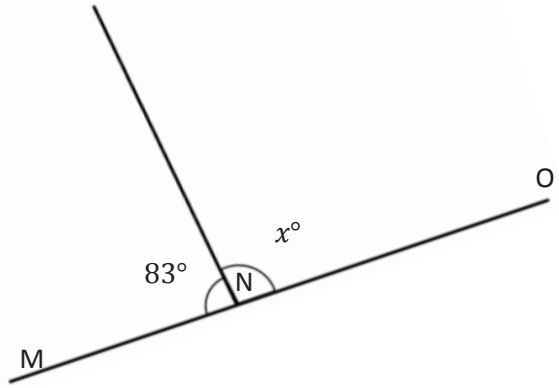

$\angle MNO$ is a straight angle.

_____ + _____ = _____

x° = _____

This work is derived from Eureka Math ™ and licensed by Great Minds. ©2015 Great Minds. eureka-math.org
G4-M4-SE-1.3.0-05.2015

Solve for the unknown angle measurements. Write an equation to solve.

5.

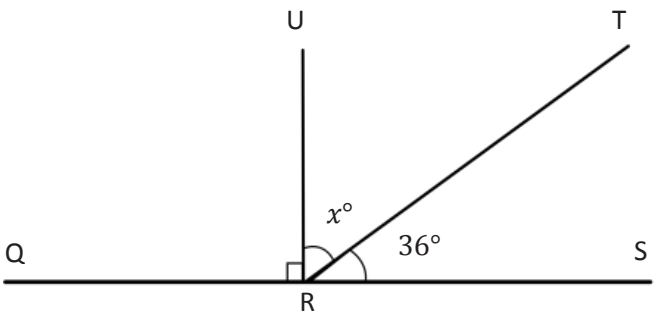

Solve for the measurement of $\angle TRU$.
$\angle QRS$ is a straight angle.

6.

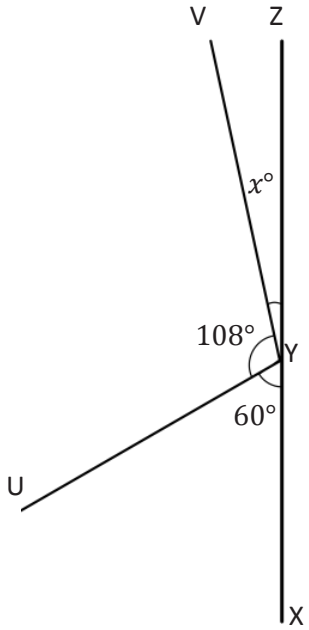

Solve for the measurement of $\angle ZYV$.
$\angle XYZ$ is a straight angle.

7.

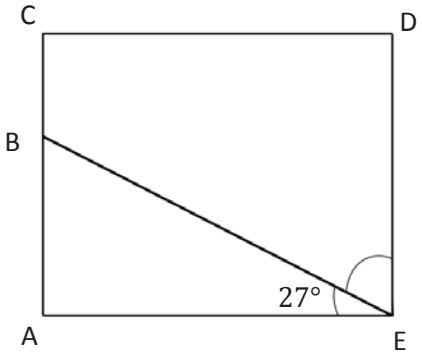

In the following figure, $ACDE$ is a rectangle. Without using a protractor, determine the measurement of $\angle DEB$. Write an equation that could be used to solve the problem.

8. Complete the following directions in the space to the right.
   a. Draw 2 points: M and N. Using a straightedge, draw $\overleftrightarrow{MN}$.
   b. Plot a point O somewhere between points M and N.
   c. Plot a point P, which is not on $\overleftrightarrow{MN}$.
   d. Draw $\overline{OP}$.
   e. Find the measure of $\angle MOP$ and $\angle NOP$.
   f. Write an equation to show that the angles add to the measure of a straight angle.

This work is derived from Eureka Math ™ and licensed by Great Minds. ©2015 Great Minds. eureka-math.org
G4-M4-SE-1.3.0-05.2015

Name _____ Date _____

Write an equation, and solve for the measurement of $\angle x$. Verify the measurement using a protractor.

1.

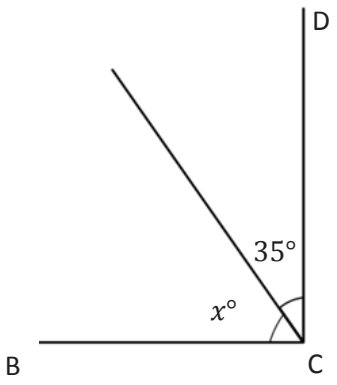

$\angle DCB$ is a right angle.

_____ + 35° = 90°

x° = _____

2.

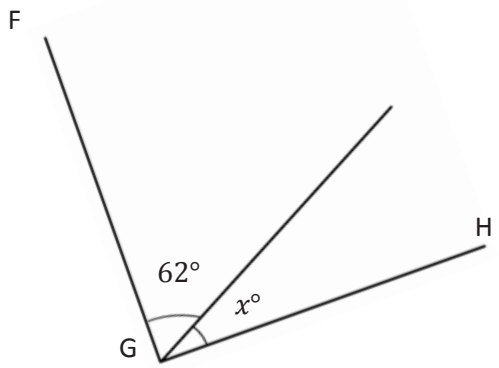

$\angle HGF$ is a right angle.

_____ + _____ = ____

x° = _____

3.

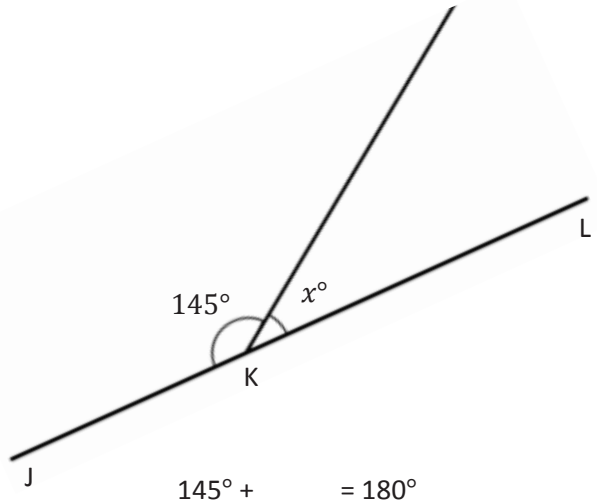

$\angle JKL$ is a straight angle.

145° + _____ = 180°

x° = _____

4.

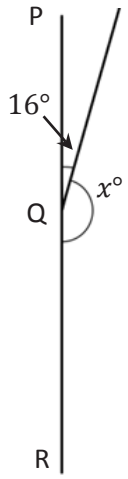

$\angle PQR$ is a straight angle.

_____ + _____ = ____

x° = _____

This work is derived from Eureka Math ™ and licensed by Great Minds. ©2015 Great Minds. eureka-math.org
G4-M4-SE-1.3.0-05.2015

Write an equation, and solve for the unknown angle measurements.

5.

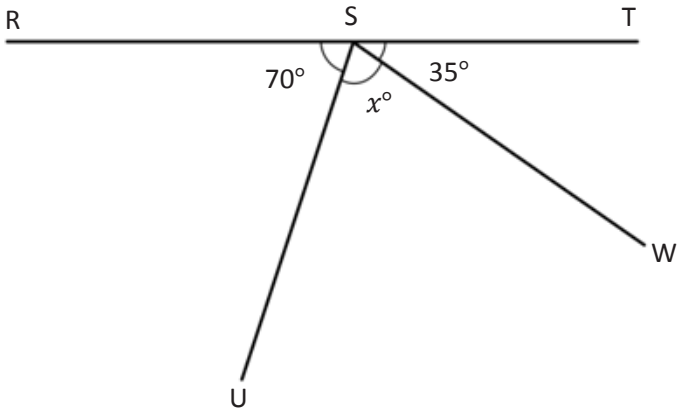

Solve for the measurement of $\angle USW$.
$\angle RST$ is a straight angle.

6.

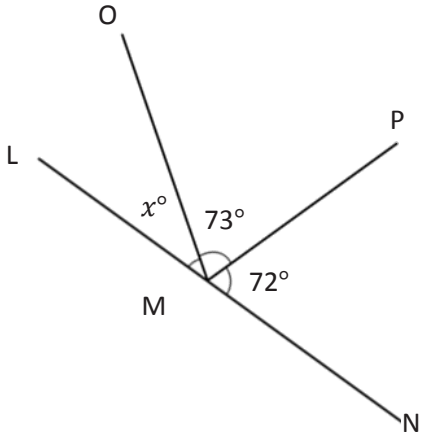

Solve for the measurement of $\angle OML$.
$\angle LMN$ is a straight angle.

7.

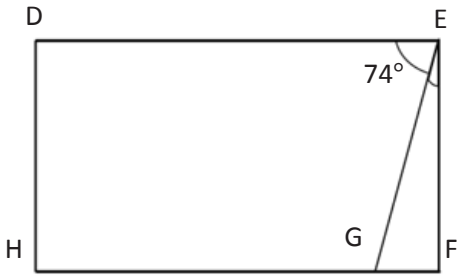

In the following figure, $DEFH$ is a rectangle. Without using a protractor, determine the measurement of $\angle GEF$. Write an equation that could be used to solve the problem.

8. Complete the following directions in the space to the right.

a. Draw 2 points: Q and R. Using a straightedge, draw $\overleftrightarrow{QR}$.
b. Plot a point S somewhere between points Q and R.
c. Plot a point T, which is not on $\overleftrightarrow{QR}$.
d. Draw $\overline{TS}$.
e. Find the measure of $\angle QST$ and $\angle RST$.
f. Write an equation to show that the angles add to the measure of a straight angle.

This work is derived from Eureka Math ™ and licensed by Great Minds. ©2015 Great Minds. eureka-math.org
G4-M4-SE-1.3.0-05.2015

Name _____ Date _____

Write an equation, and solve for the unknown angle measurements numerically.

1.

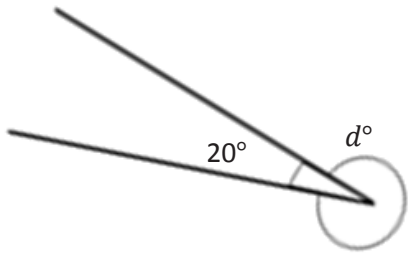

_____° + 20° = 360°

d° = _____°

2.

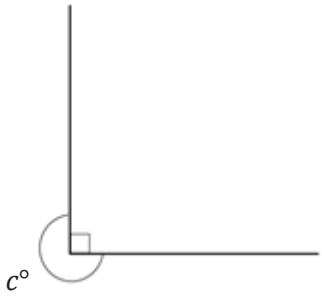

_____° + _____° = 360°

c° = _____°

3.

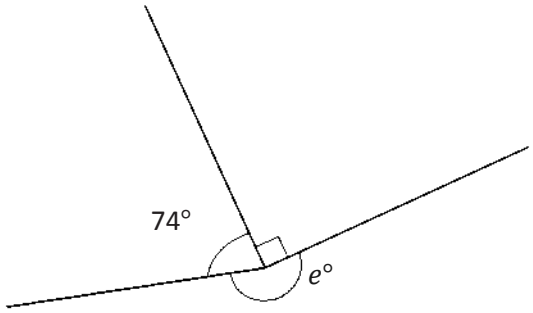

_____° + _____° + _____° = _____°

e° = _____°

4.

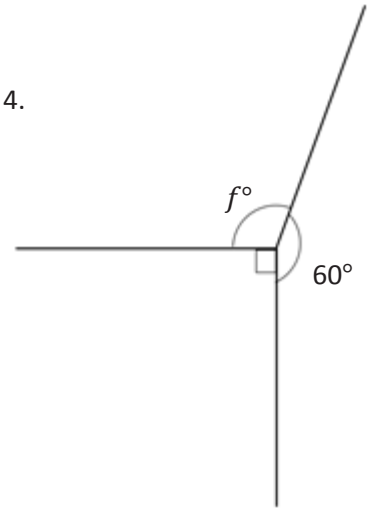

_____° + _____° + _____° = _____°

f° = _____°

This work is derived from Eureka Math ™ and licensed by Great Minds. ©2015 Great Minds. eureka-math.org
G4-M4-SE-1.3.0-05.2015

Write an equation, and solve for the unknown angles numerically.

5.

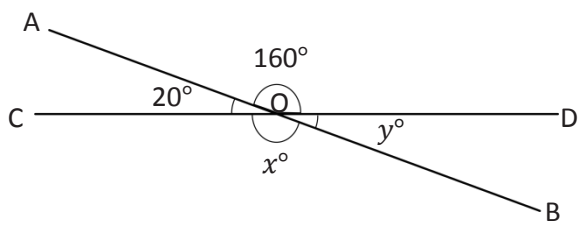

O is the intersection of $\overline{AB}$ and $\overline{CD}$. $\angle DOA$ is 160°, and $\angle AOC$ is 20°.

$x°$ = _____ $y°$ = _____

6.

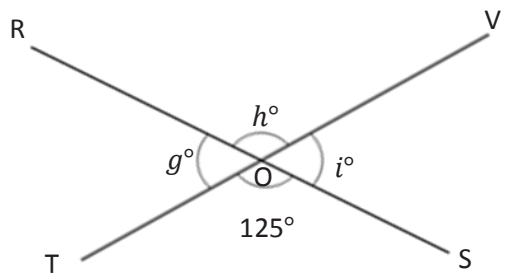

O is the intersection of $\overline{RS}$ and $\overline{TV}$. $\angle TOS$ is 125°.

$g°$ = _____ $h°$ = _____ $i°$ = _____

7.

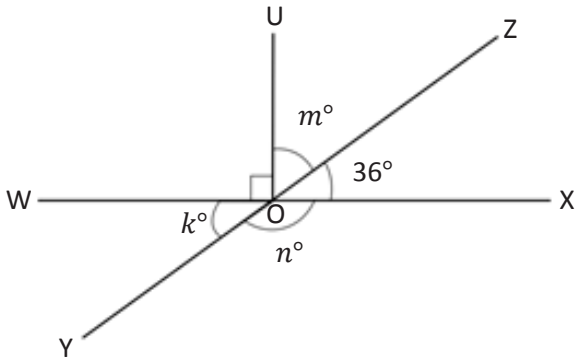

O is the intersection of $\overline{WX}$, $\overline{YZ}$, and $\overline{UO}$. $\angle XOZ$ is 36°.

$k°$ = _____ $m°$ = _____ $n°$ =_____

This work is derived from Eureka Math ™ and licensed by Great Minds. ©2015 Great Minds. eureka-math.org
G4-M4-SE-1.3.0-05.2015

Name _____ Date _____

Write an equation, and solve for the unknown angle measurements numerically.

1.

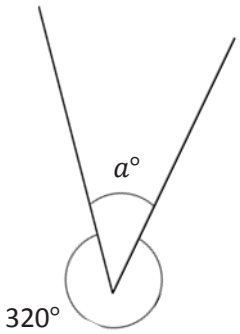

_____° + 320° = 360°

$a°$ = _____°

2.

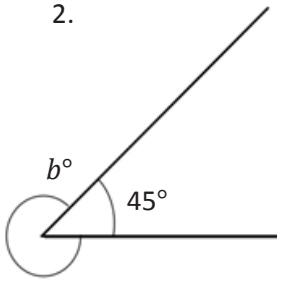

_____° + _____° = 360°

$b°$ = _____°

3.

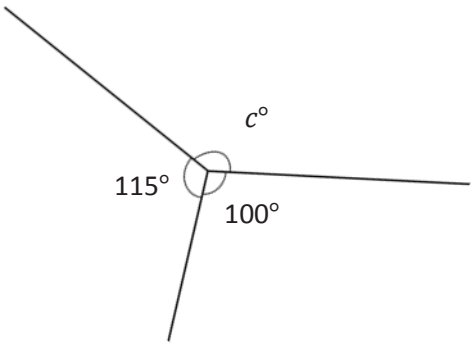

_____° + _____° + _____° = _____°

$c°$ = _____°

4.

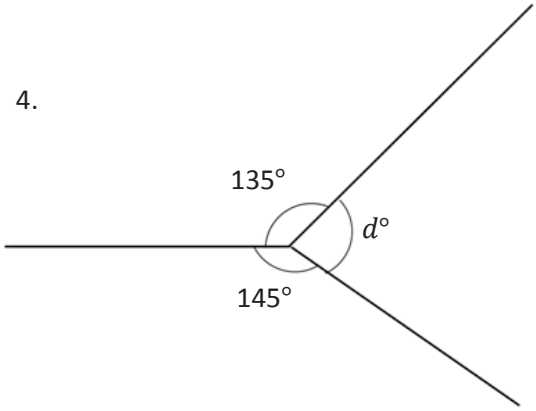

_____° + _____° + _____° = _____°

$d°$ = _____°

This work is derived from Eureka Math ™ and licensed by Great Minds. ©2015 Great Minds. eureka-math.org
G4-M4-SE-1.3.0-05.2015

Write an equation, and solve for the unknown angles numerically.

5.

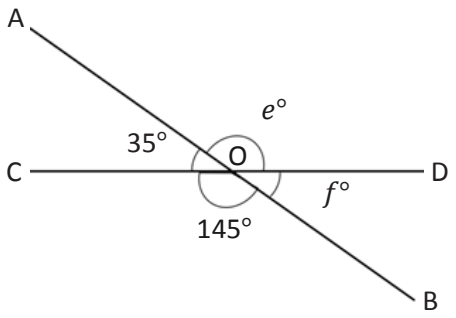

O is the intersection of $\overline{AB}$ and $\overline{CD}$. $\angle COB$ is 145°, and $\angle AOC$ is 35°.

$e°$ = _____ $f°$ = _____

6.

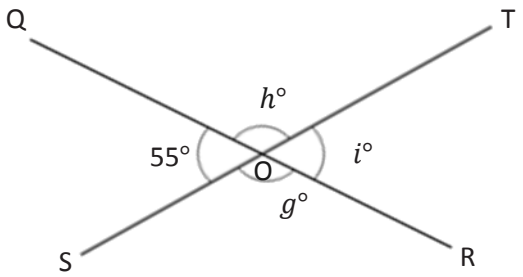

O is the intersection of $\overline{QR}$ and $\overline{ST}$. $\angle QOS$ is 55°.

$g°$ = _____ $h°$ = _____ $i°$ = _____

7.

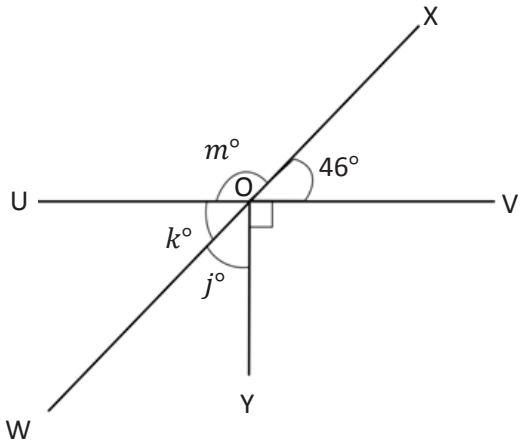

O is the intersection of $\overline{UV}$, $\overline{WX}$, and $\overline{YO}$. $\angle VOX$ is 46°.

$j°$ = _____ $k°$ = _____ $m°$ = _____

This work is derived from Eureka Math ™ and licensed by Great Minds. ©2015 Great Minds. eureka-math.org
G4-M4-SE-1.3.0-05.2015

Name _____ Date _____

1. Circle the figures that have a correct line of symmetry drawn.

a. 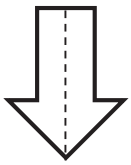

b. 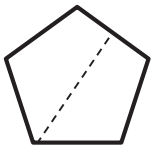

c. 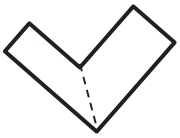

d. 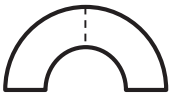

2. Find and draw all lines of symmetry for the following figures. Write the number of lines of symmetry that you found in the blank underneath the shape.

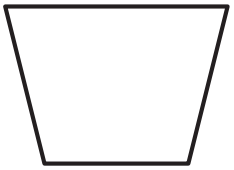

a. _____

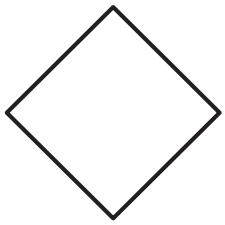

b. _____

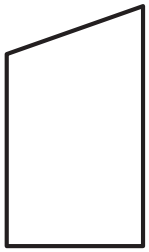

c. _____

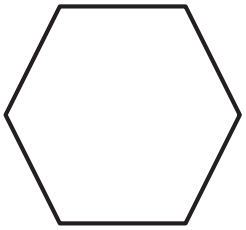

d. _____

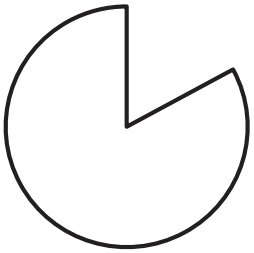

e. _____

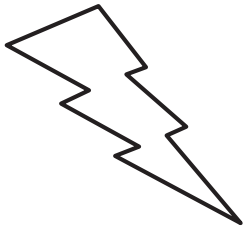

f. _____

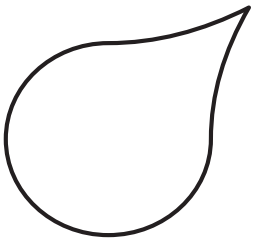

g. _____

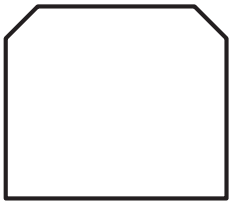

h. _____

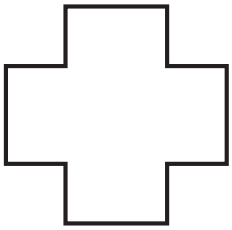

i. _____

This work is derived from Eureka Math ™ and licensed by Great Minds. ©2015 Great Minds. eureka-math.org
G4-M4-SE-1.3.0-05.2015

3. Half of each figure below has been drawn. Use the line of symmetry, represented by the dashed line, to complete each figure.

a.

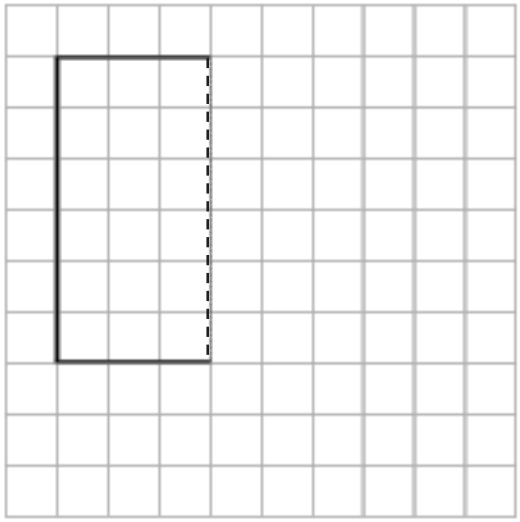

b.

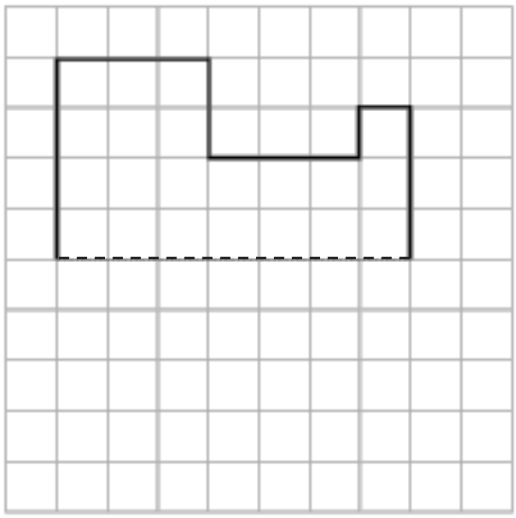

c.

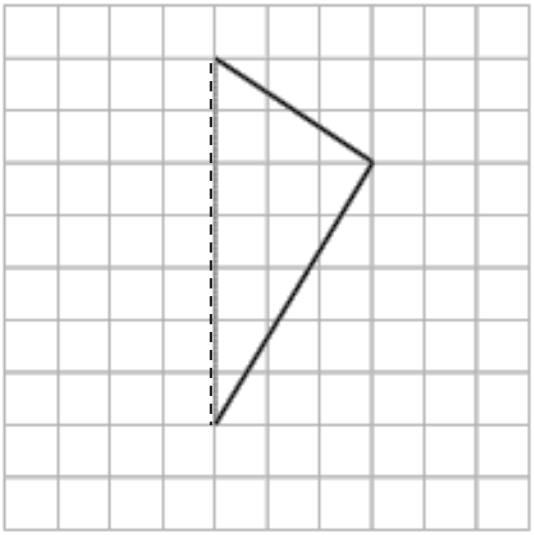

d.

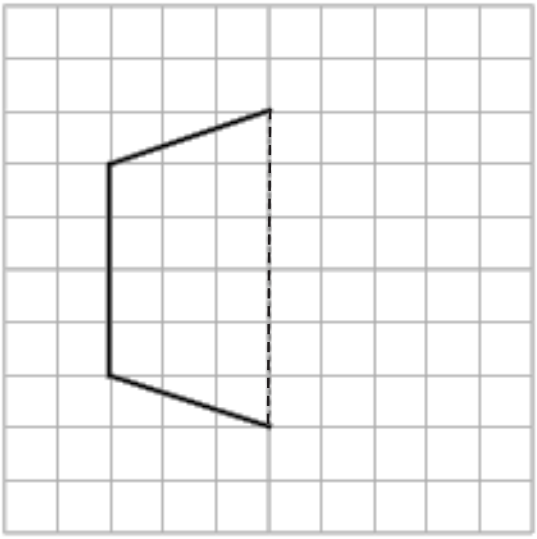

4.

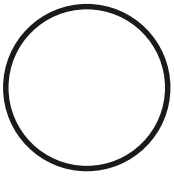

The figure below is a circle. How many lines of symmetry does the figure have? Explain.

This work is derived from Eureka Math ™ and licensed by Great Minds. ©2015 Great Minds. eureka-math.org
G4-M4-SE-1.3.0-05.2015

Name _____ Date _____

1. Circle the figures that have a correct line of symmetry drawn.

a. 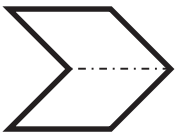

b. 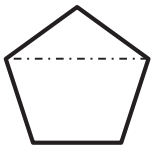

c. 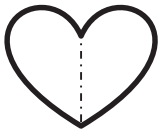

d. 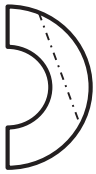

2. Find and draw all lines of symmetry for the following figures. Write the number of lines of symmetry that you found in the blank underneath the shape.

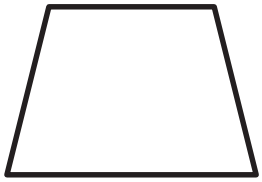

a. _____

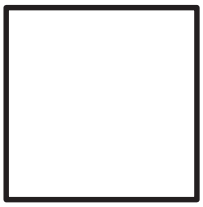

b. _____

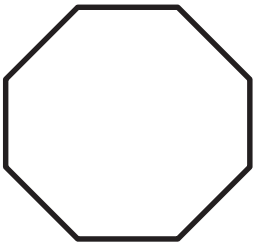

c. _____

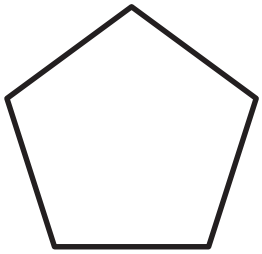

d. _____

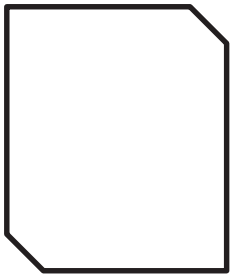

e. _____

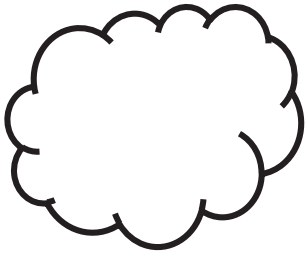

f. _____

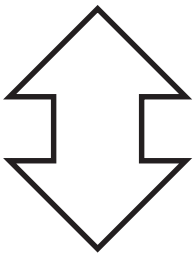

g. _____

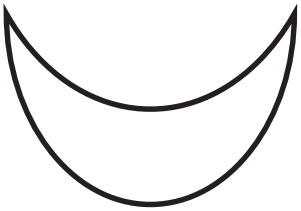

h. _____

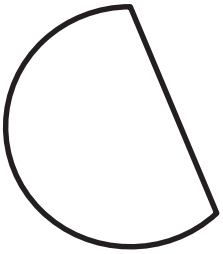

i. _____

This work is derived from Eureka Math ™ and licensed by Great Minds. ©2015 Great Minds. eureka-math.org
G4-M4-SE-1.3.0-05.2015

3. Half of each figure below has been drawn. Use the line of symmetry, represented by the dashed line, to complete each figure.

a.

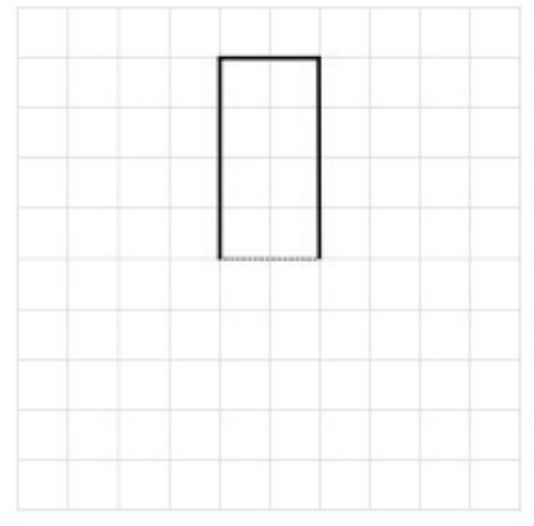

b.

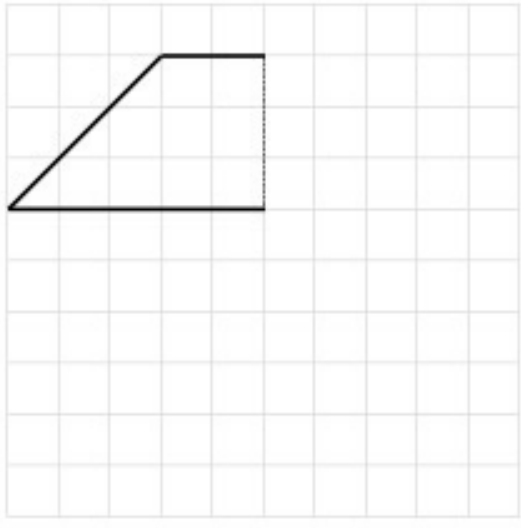

c.

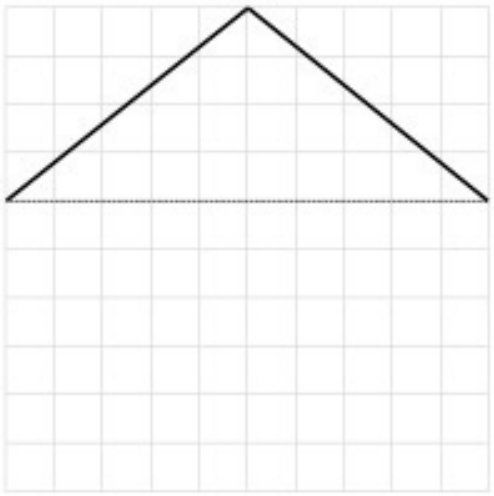

d.

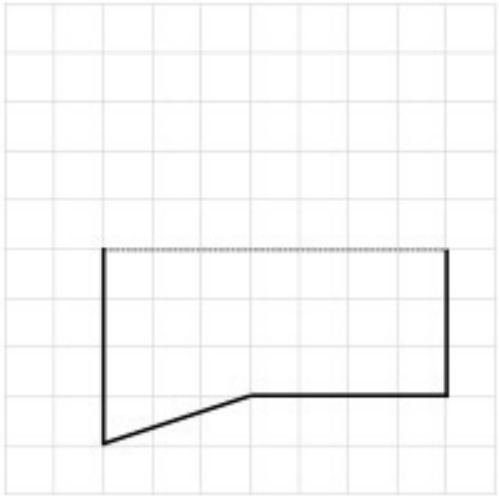

4.

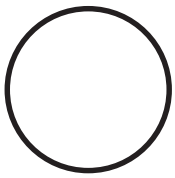

Is there another shape that has the same number of lines of symmetry as a circle? Explain.

This work is derived from Eureka Math ™ and licensed by Great Minds. ©2015 Great Minds. eureka-math.org
G4-M4-SE-1.3.0-05.2015

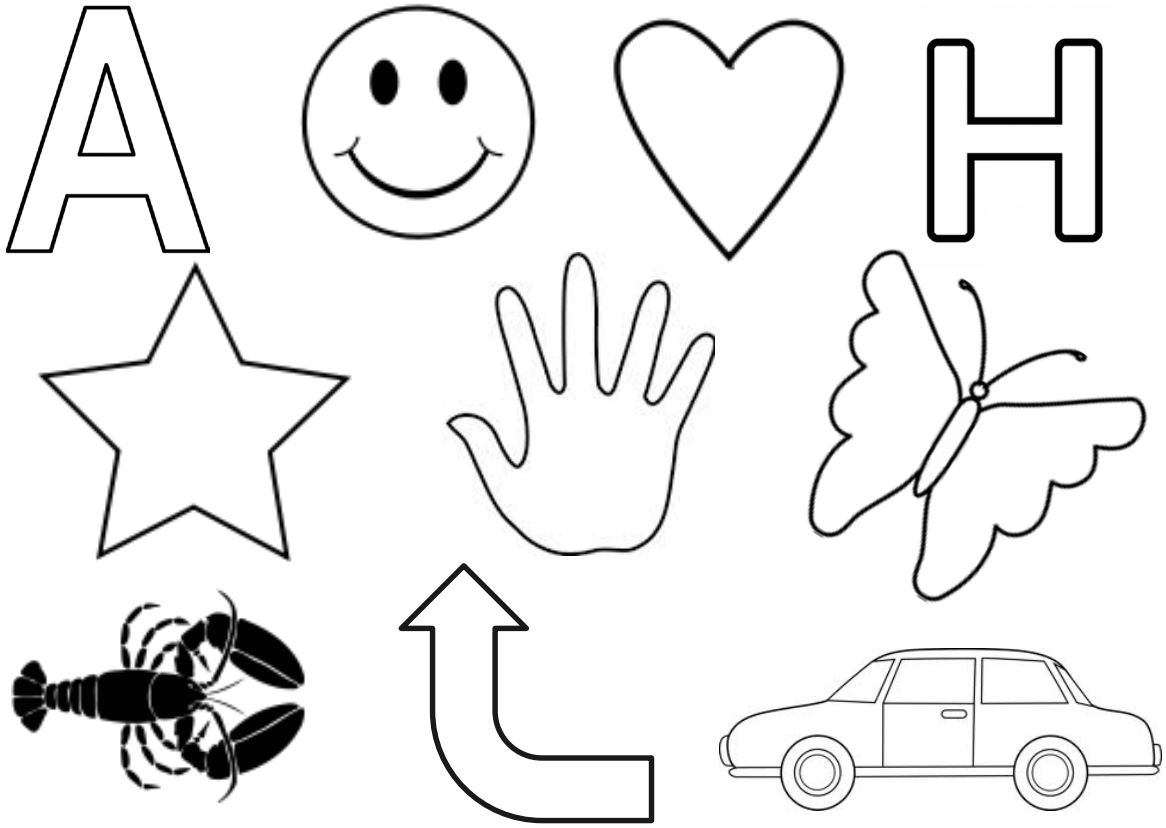

Figure 1

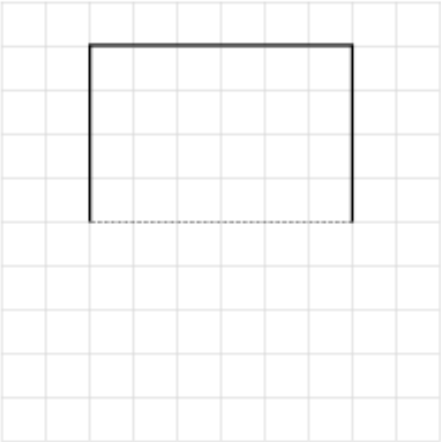

Figure 2

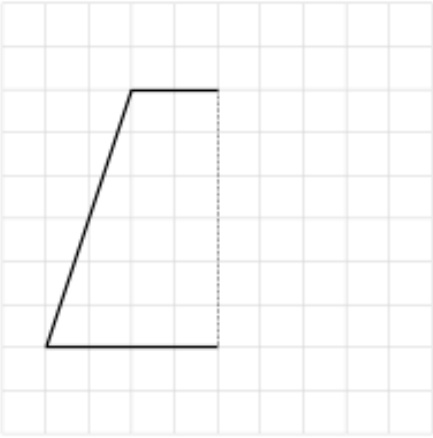

lines of symmetry

This work is derived from Eureka Math ™ and licensed by Great Minds. ©2015 Great Minds. eureka-math.org
G4-M4-SE-1.3.0-05.2015

Name _____ Date _____

Sketch of Triangle	Attributes (Include side lengths and angle measures.)	Classification	
A			
B			
C			
D			
E			
F			

This work is derived from Eureka Math ™ and licensed by Great Minds. ©2015 Great Minds. eureka-math.org
G4-M4-SE-1.3.0-05.2015

Name _____ Date _____

1. Classify each triangle by its side lengths and angle measurements. Circle the correct names.

	Classify Using Side Lengths	Classify Using Angle Measurements
a. 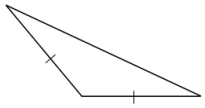	Equilateral Isosceles Scalene	Acute Right Obtuse
b. 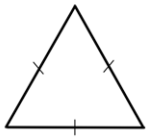	Equilateral Isosceles Scalene	Acute Right Obtuse
c. 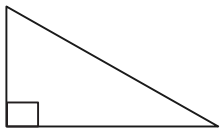	Equilateral Isosceles Scalene	Acute Right Obtuse
d. 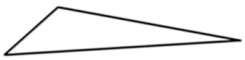	Equilateral Isosceles Scalene	Acute Right Obtuse

2.

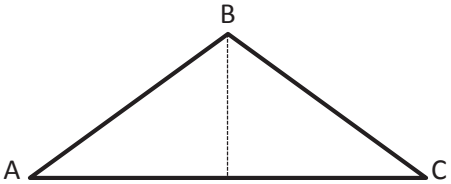

$\triangle ABC$ has one line of symmetry as shown. What does this tell you about the measures of $\angle A$ and $\angle C$?

3.

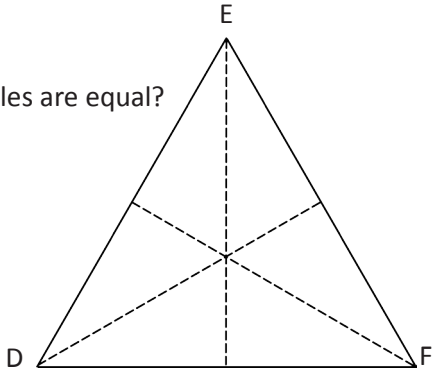

$\triangle DEF$ has three lines of symmetry as shown.

a. How can the lines of symmetry help you to figure out which angles are equal?

b. $\triangle DEF$ has a perimeter of 30 cm. Label the side lengths.

This work is derived from Eureka Math ™ and licensed by Great Minds. ©2015 Great Minds. eureka-math.org
G4-M4-SE-1.3.0-05.2015

4.

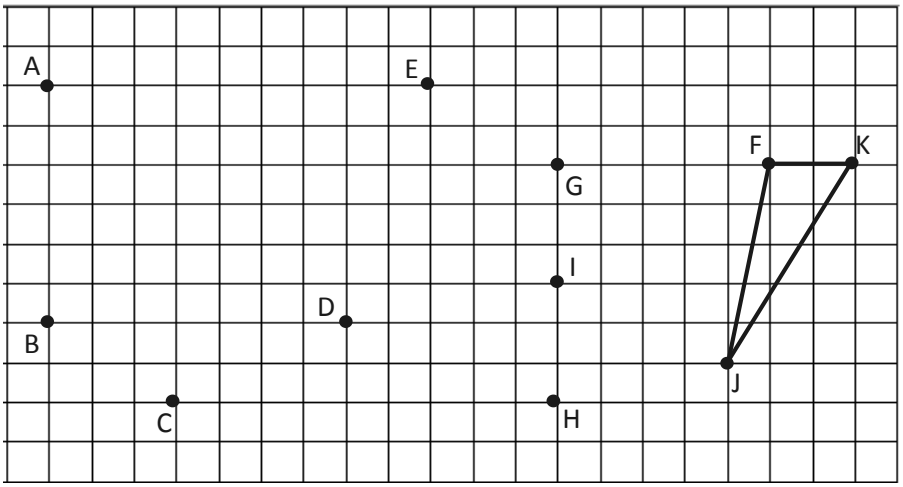

Use a ruler to connect points to form two other triangles. Use each point only once. None of the triangles may overlap. One or two points will be unused. Name and classify the three triangles below. The first one has been done for you.

Name the Triangles Using Vertices	Classify by Side Length	Classify by Angle Measurement
$\triangle FJK$	Scalene	Obtuse

5. a. List three points from the grid above that, when connected by segments, do not result in a triangle.

   b. Why didn't the three points you listed result in a triangle when connected by segments?

6. Can a triangle have two right angles? Explain.

This work is derived from Eureka Math ™ and licensed by Great Minds. ©2015 Great Minds. eureka-math.org
G4-M4-SE-1.3.0-05.2015

Name _____ Date _____

1. Classify each triangle by its side lengths and angle measurements. Circle the correct names.

	Classify Using Side Lengths	Classify Using Angle Measurements
a. 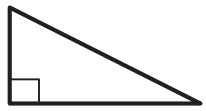	Equilateral Isosceles Scalene	Acute Right Obtuse
b. 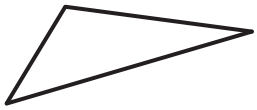	Equilateral Isosceles Scalene	Acute Right Obtuse
c. 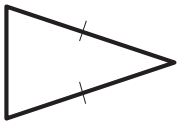	Equilateral Isosceles Scalene	Acute Right Obtuse
d. 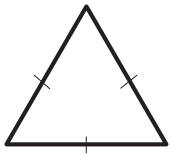	Equilateral Isosceles Scalene	Acute Right Obtuse

2. a.

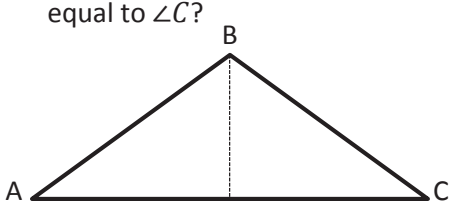

$\triangle ABC$ has one line of symmetry as shown. Is the measure of $\angle A$ greater than, less than, or equal to $\angle C$?

b.

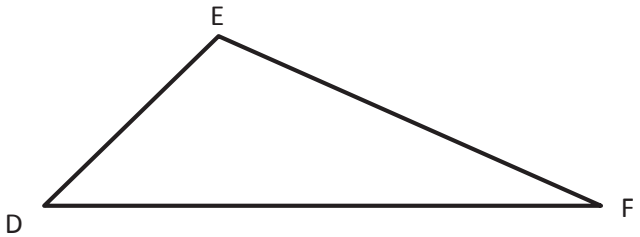

$\triangle DEF$ is scalene. What do you observe about its angles? Explain.

This work is derived from Eureka Math ™ and licensed by Great Minds. ©2015 Great Minds. eureka-math.org
G4-M4-SE-1.3.0-05.2015

3.

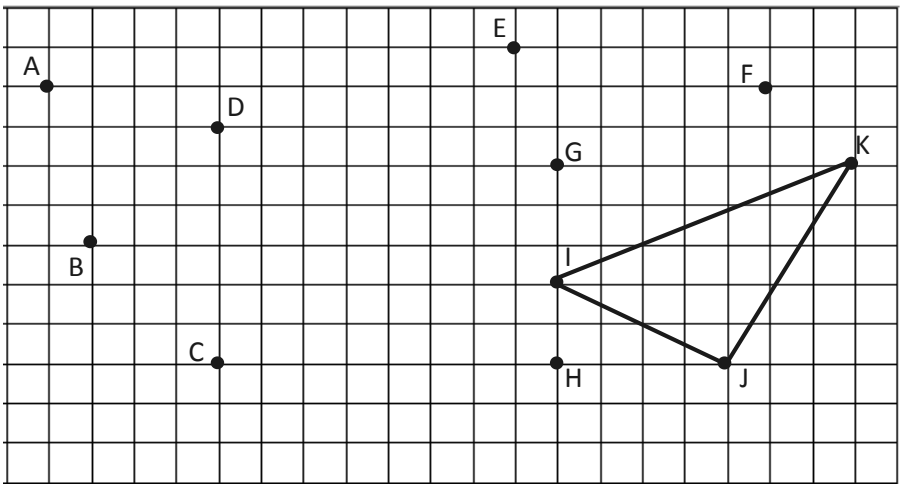

Use a ruler to connect points to form two other triangles. Use each point only once. None of the triangles may overlap. Two points will be unused. Name and classify the three triangles below.

Name the Triangles Using Vertices	Classify by Side Length	Classify by Angle Measurement
$\triangle IJK$		

4. If the perimeter of an equilateral triangle is 15 cm, what is the length of each side?

5. Can a triangle have more than one obtuse angle? Explain.

6. Can a triangle have one obtuse angle and one right angle? Explain.

This work is derived from Eureka Math ™ and licensed by Great Minds. ©2015 Great Minds. eureka-math.org
G4-M4-SE-1.3.0-05.2015

Name _____ Date _____

1. Draw triangles that fit the following classifications. Use a ruler and protractor. Label the side lengths and angles.

   a. Right and isosceles

   b. Obtuse and scalene

   c. Acute and scalene

   d. Acute and isosceles

2. Draw all possible lines of symmetry in the triangles above. Explain why some of the triangles do not have lines of symmetry.

This work is derived from Eureka Math ™ and licensed by Great Minds. ©2015 Great Minds. eureka-math.org
G4-M4-SE-1.3.0-05.2015

Are the following statements true or false? Explain using pictures or words.

3.

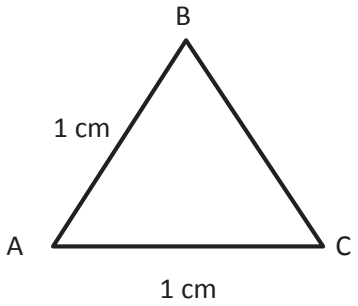

If $\triangle ABC$ is an equilateral triangle, $\overline{BC}$ must be 2 cm. True or False?

4. A triangle cannot have one obtuse angle and one right angle. True or False?

5.

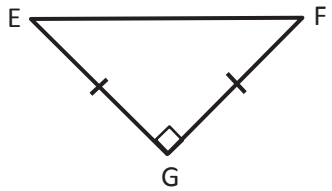

$\triangle EFG$ can be described as a right triangle and an isosceles triangle. True or False?

6. An equilateral triangle is isosceles. True or False?

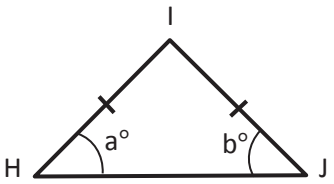

Extension: In $\triangle HIJ$, a = b. True or False?

This work is derived from Eureka Math ™ and licensed by Great Minds. ©2015 Great Minds. eureka-math.org
G4-M4-SE-1.3.0-05.2015

Name _____ Date _____

1. Draw triangles that fit the following classifications. Use a ruler and protractor. Label the side lengths and angles.

   a. Right and isosceles

   b. Right and scalene

   c. Obtuse and isosceles

   d. Acute and scalene

2. Draw all possible lines of symmetry in the triangles above. Explain why some of the triangles do not have lines of symmetry.

This work is derived from Eureka Math ™ and licensed by Great Minds. ©2015 Great Minds. eureka-math.org
G4-M4-SE-1.3.0-05.2015

Are the following statements true or false? Explain.

3.

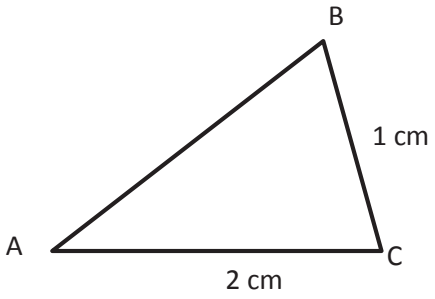

$\triangle ABC$ is an isosceles triangle. $\overline{AB}$ must be 2 cm. True or False?

4. A triangle cannot have both an acute angle and a right angle. True or False?

5.

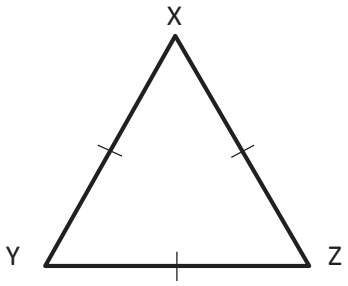

$\triangle XYZ$ can be described as both equilateral and acute. True or False?

6. A right triangle is always scalene. True or False?

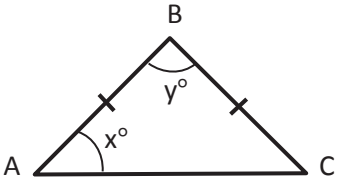

Extension: In $\triangle ABC$, x = y. True or False?

This work is derived from Eureka Math ™ and licensed by Great Minds. ©2015 Great Minds. eureka-math.org
G4-M4-SE-1.3.0-05.2015

Name _____ Date _____

Construct the figures with the given attributes. Name the shape you created. Be as specific as possible. Use extra blank paper as needed.

1. Construct quadrilaterals with at least one set of parallel sides.

2. Construct a quadrilateral with two sets of parallel sides.

3. Construct a parallelogram with four right angles.

4. Construct a rectangle with all sides the same length.

This work is derived from Eureka Math ™ and licensed by Great Minds. ©2015 Great Minds. eureka-math.org
G4-M4-SE-1.3.0-05.2015

5. Use the word bank to name each shape, being as specific as possible.

Parallelogram	Trapezoid	Rectangle	Square

a. 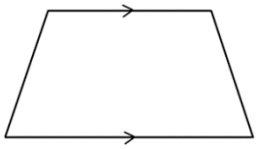

_____

b. 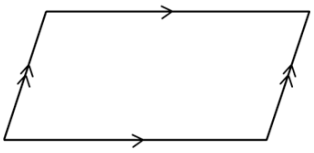

_____

c. 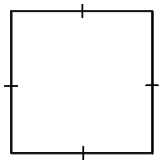

_____

d. 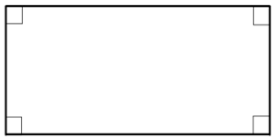

_____

6. Explain the attribute that makes a square a special rectangle.

7. Explain the attribute that makes a rectangle a special parallelogram.

8. Explain the attribute that makes a parallelogram a special trapezoid.

This work is derived from Eureka Math ™ and licensed by Great Minds. ©2015 Great Minds. eureka-math.org
G4-M4-SE-1.3.0-05.2015

Name _____ Date _____

1. Use the word bank to name each shape, being as specific as possible.

Parallelogram	Trapezoid	Rectangle	Square

a. 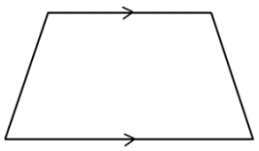

_____

b. 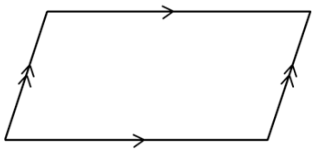

_____

c. 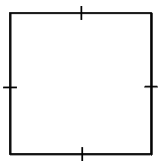

_____

d. 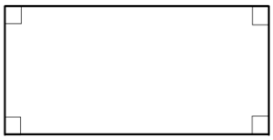

_____

2. Explain the attribute that makes a square a special rectangle.

3. Explain the attribute that makes a rectangle a special parallelogram.

4. Explain the attribute that makes a parallelogram a special trapezoid.

This work is derived from Eureka Math ™ and licensed by Great Minds. ©2015 Great Minds. eureka-math.org
G4-M4-SE-1.3.0-05.2015

5. Construct the following figures based on the given attributes. Give a name to each figure you construct. Be as specific as possible.

   a. A quadrilateral with four sides the same length and four right angles.

   b. A quadrilateral with two sets of parallel sides.

   c. A quadrilateral with only one set of parallel sides.

   d. A parallelogram with four right angles.

This work is derived from Eureka Math ™ and licensed by Great Minds. ©2015 Great Minds. eureka-math.org
G4-M4-SE-1.3.0-05.2015

Name _____ Date _____

1. On the grid paper, draw at least one quadrilateral to fit the description. Use the given segment as one segment of the quadrilateral. Name the figure you drew using one of the terms below.

Parallelogram	Trapezoid	Rectangle
Square		Rhombus

a.

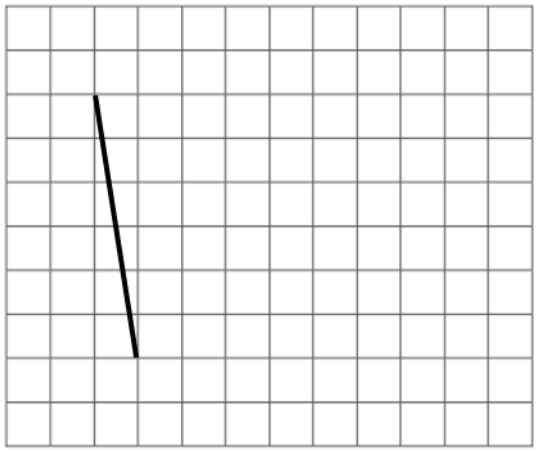

A quadrilateral that has at least one pair of parallel sides.

b.

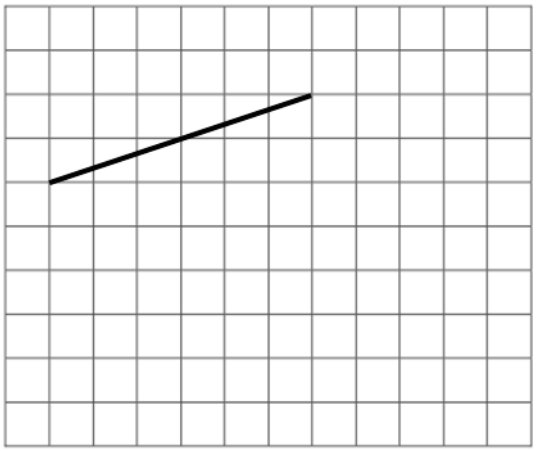

A quadrilateral that has four right angles.

c.

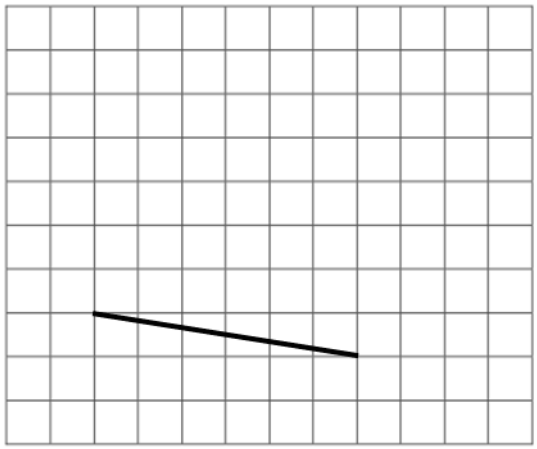

A quadrilateral that has two pairs of parallel side

d.

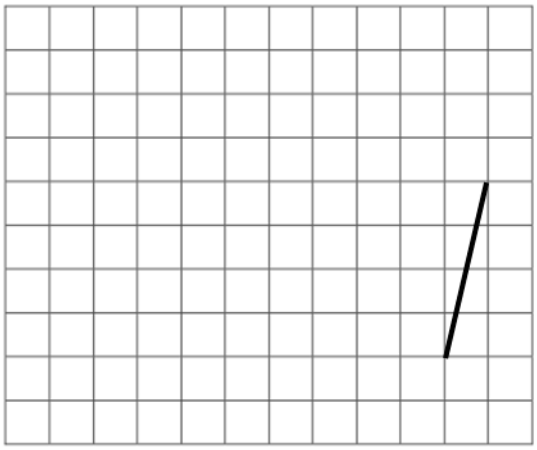

A quadrilateral that has at least one pair of perpendicular sides and at least one pair of parallel sides.

This work is derived from Eureka Math ™ and licensed by Great Minds. ©2015 Great Minds. eureka-math.org
G4-M4-SE-1.3.0-05.2015

2. On the grid paper, draw at least one quadrilateral to fit the description. Use the given segment as one segment of the quadrilateral. Name the figure you drew using one of the terms below.

Parallelogram	Trapezoid	Rectangle
Square		Rhombus

a. A quadrilateral that has two sets of parallel sides. 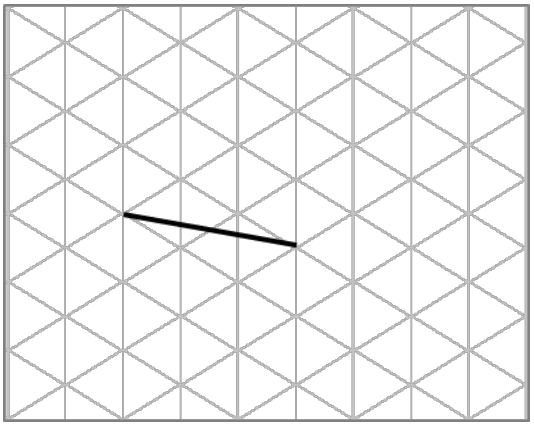	b. A quadrilateral that has four right angles. 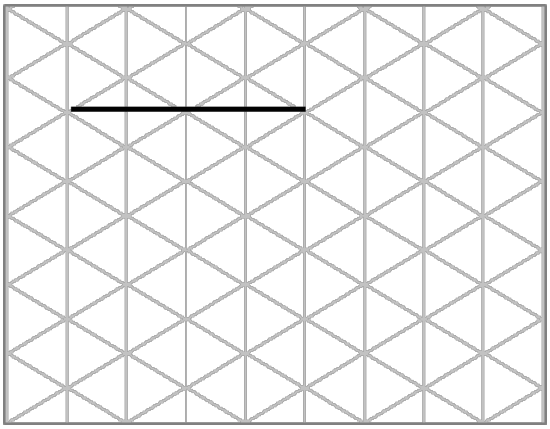

3. Explain the attributes that make a rhombus different from a rectangle.

4. Explain the attribute that makes a square different from a rhombus.

This work is derived from Eureka Math ™ and licensed by Great Minds. ©2015 Great Minds. eureka-math.org
G4-M4-SE-1.3.0-05.2015

Name _____ Date _____

Use the grid to construct the following. Name the figure you drew using one of the terms in the word box.

WORD BOX
Parallelogram
Trapezoid
Rectangle
Square
Rhombus

1.

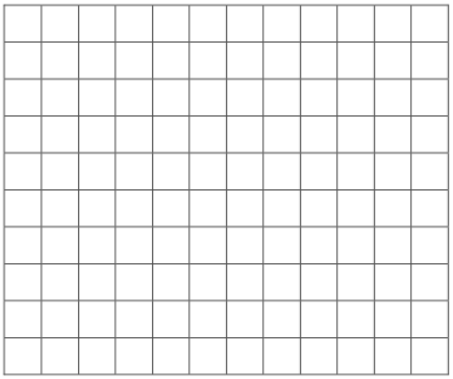

Construct a quadrilateral with only one set of parallel sides.
   Which shape did you create?

2.

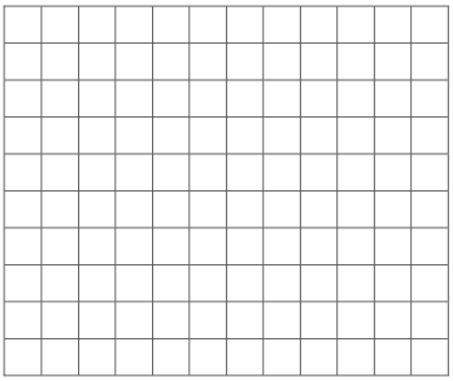

Construct a quadrilateral with one set of parallel sides and two right angles.
   Which shape did you create?

3.

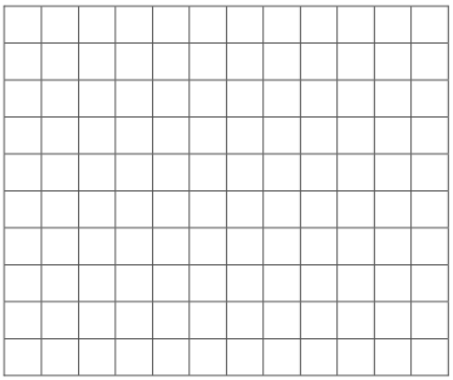

Construct a quadrilateral with two sets of parallel sides.
   Which shape did you create?

This work is derived from Eureka Math ™ and licensed by Great Minds. ©2015 Great Minds. eureka-math.org
G4-M4-SE-1.3.0-05.2015

4.

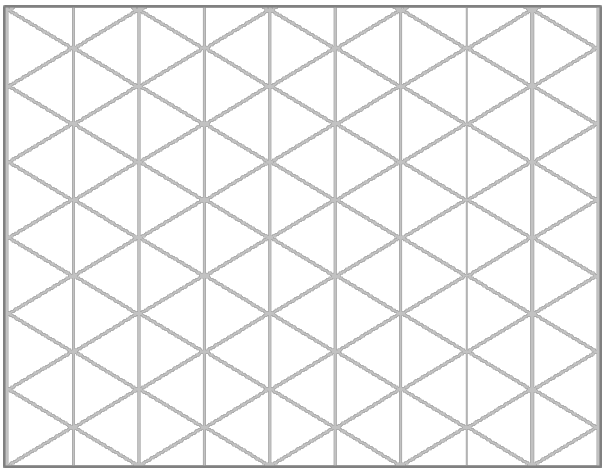

Construct a quadrilateral with all sides of equal length. Which shape did you create?

5.

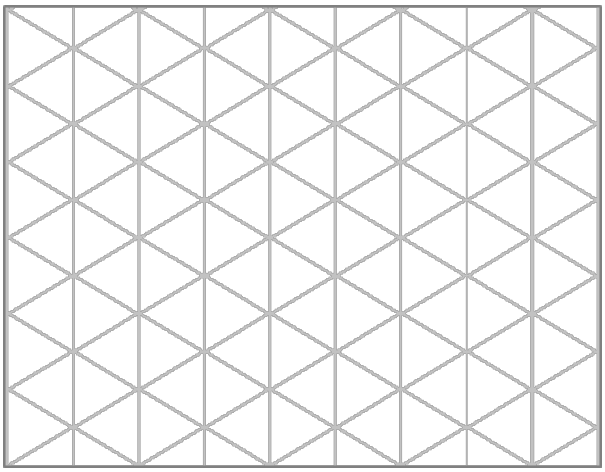

Construct a rectangle with all sides of equal length. Which shape did you create?

This work is derived from Eureka Math ™ and licensed by Great Minds. ©2015 Great Minds. eureka-math.org
G4-M4-SE-1.3.0-05.2015

Cut Out Packet

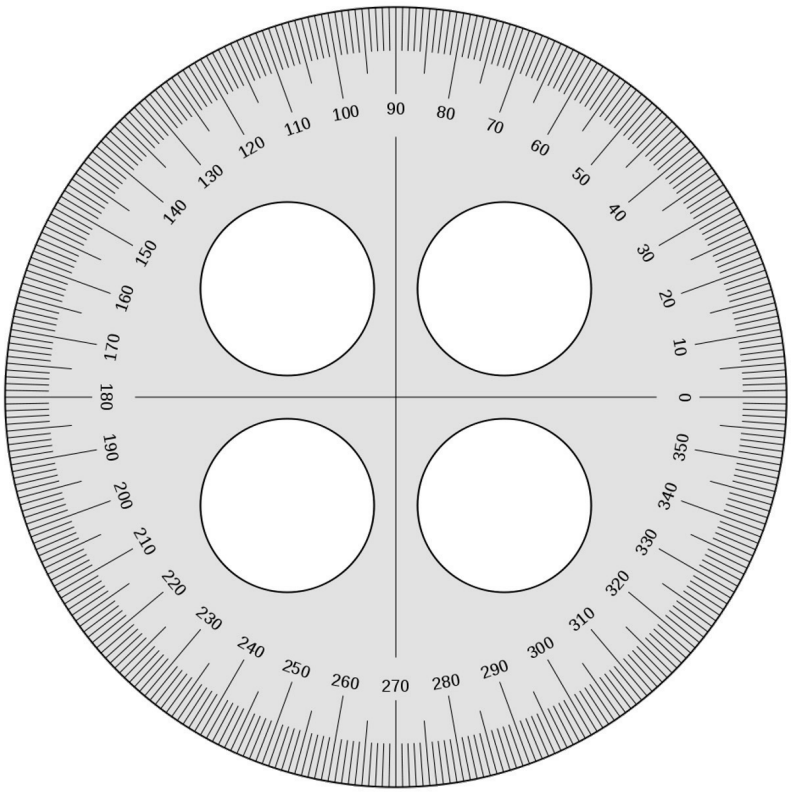

circular protractor

This work is derived from Eureka Math ™ and licensed by Great Minds. ©2015 Great Minds. eureka-math.org
G4-M4-Cuts-1.3.0-05.2015

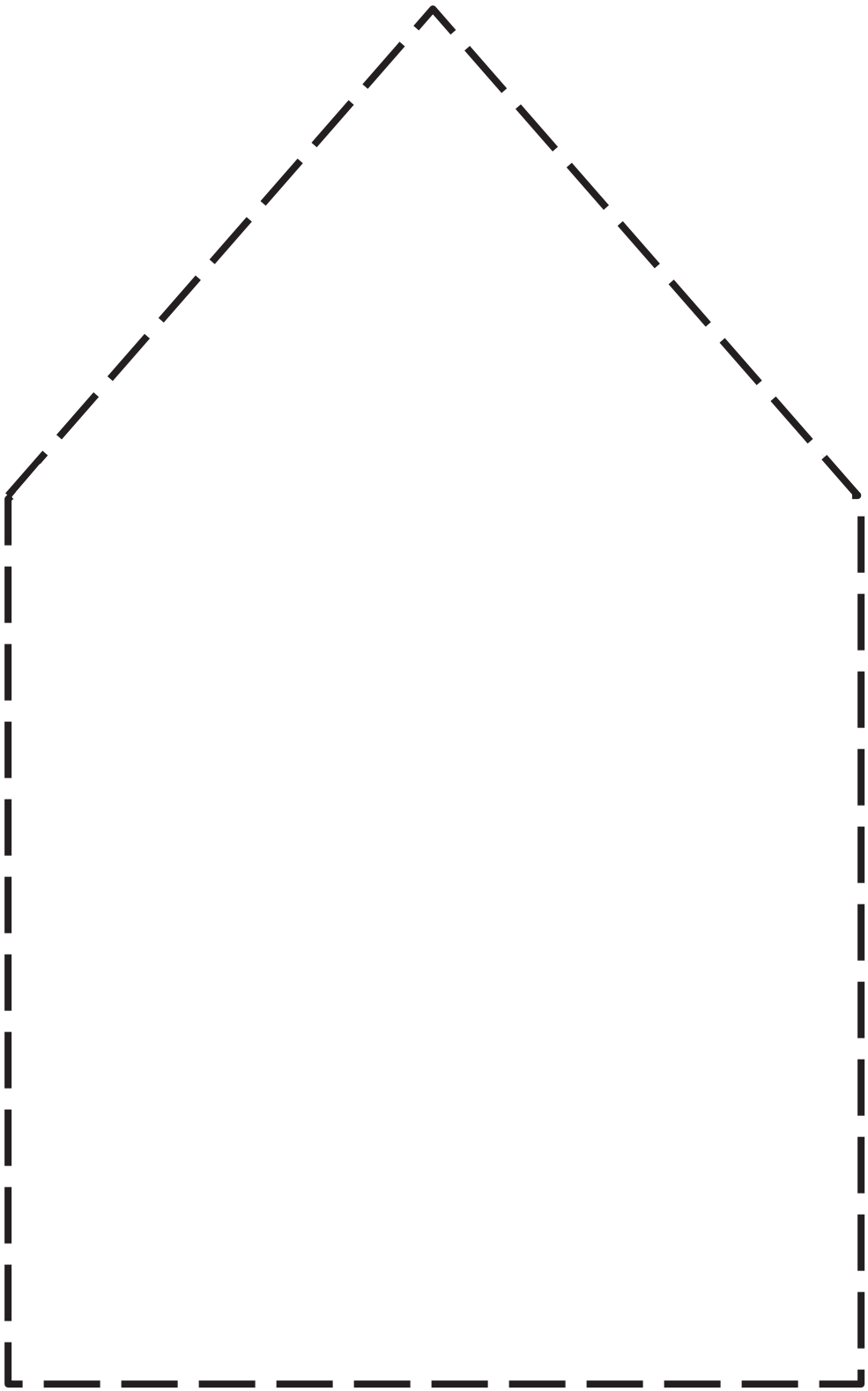

pentagon

This work is derived from Eureka Math ™ and licensed by Great Minds. ©2015 Great Minds. eureka-math.org
G4-M4-Cuts-1.3.0-05.2015

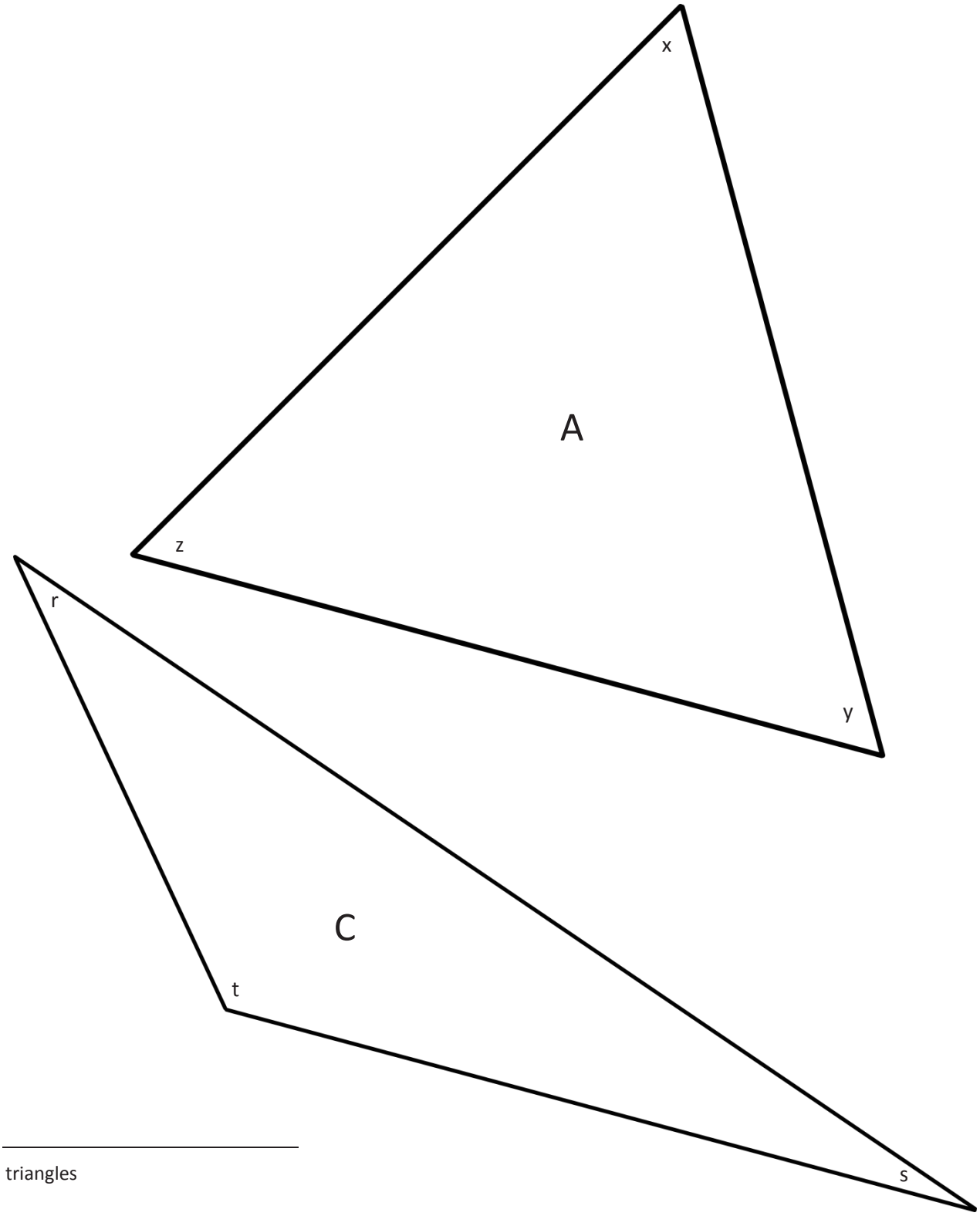

_____

triangles

This work is derived from Eureka Math ™ and licensed by Great Minds. ©2015 Great Minds. eureka-math.org
G4-M4-Cuts-1.3.0-05.2015

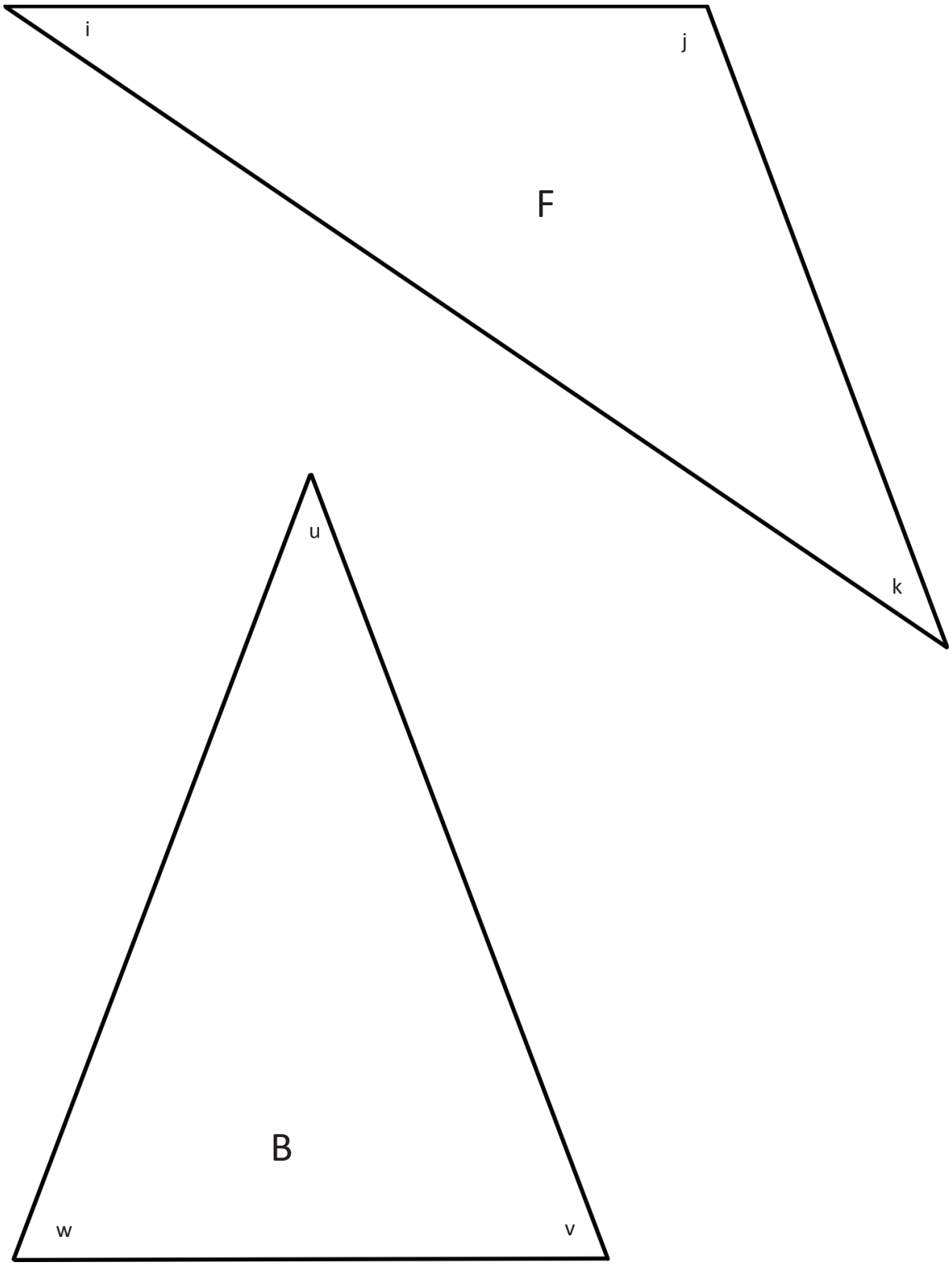

triangles

This work is derived from Eureka Math ™ and licensed by Great Minds. ©2015 Great Minds. eureka-math.org
G4-M4-Cuts-1.3.0-05.2015

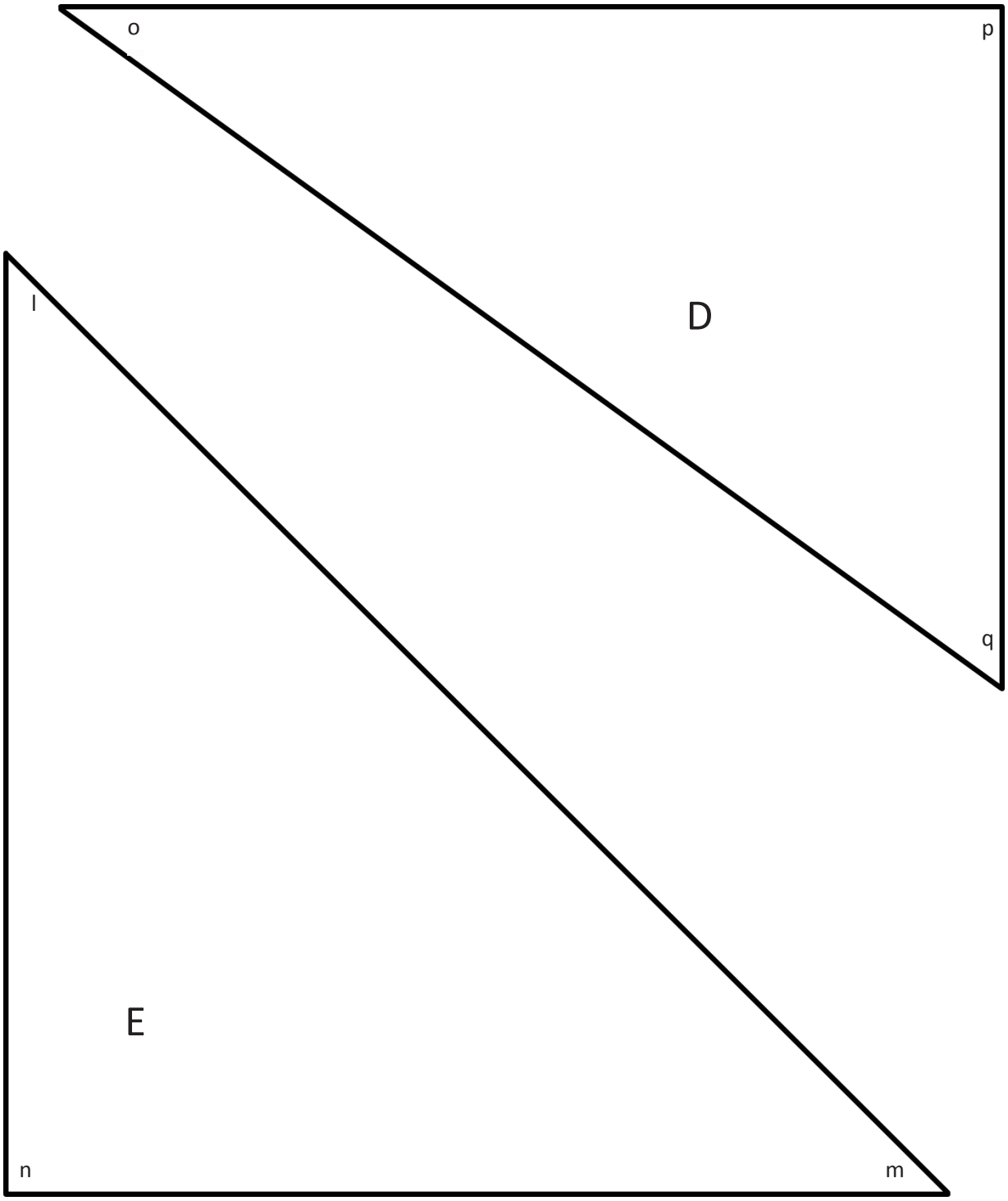

triangles

This work is derived from Eureka Math ™ and licensed by Great Minds. ©2015 Great Minds. eureka-math.org
G4-M4-Cuts-1.3.0-05.2015