Name _____ Date _____

1. Use the following three fractions to write two subtraction and two addition number sentences.

a. $\frac{5}{6}, \frac{4}{6}, \frac{9}{6}$ $\frac{5}{6}+\frac{4}{6}=\frac{9}{6}$ $\frac{4}{6}+\frac{5}{6}=\frac{9}{6}$ $\frac{9}{6}-\frac{5}{6}=\frac{4}{6}$ $\frac{9}{6}-\frac{4}{6}=\frac{5}{6}$	b. $\frac{5}{9}, \frac{13}{9}, \frac{8}{9}$ $\frac{5}{9}+\frac{8}{9}=\frac{13}{9}$ $\frac{8}{9}+\frac{5}{9}=\frac{13}{9}$ $\frac{13}{9}-\frac{8}{9}=\frac{5}{9}$ $\frac{13}{9}-\frac{5}{9}=\frac{8}{9}$

2. Solve. Model each subtraction problem with a number line, and solve by both counting up and subtracting.

a.

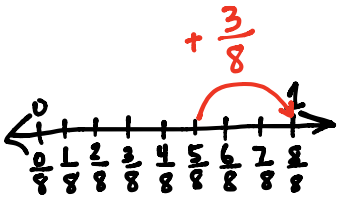

$1-\frac{5}{8}$

$\frac{8}{8}-\frac{5}{8}=\frac{3}{8}$

b.

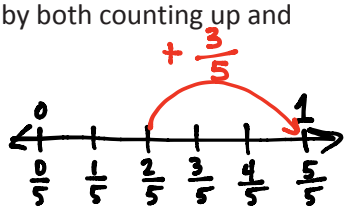

$1-\frac{2}{5}$

$\frac{5}{5}-\frac{2}{5}=\frac{3}{5}$

c.

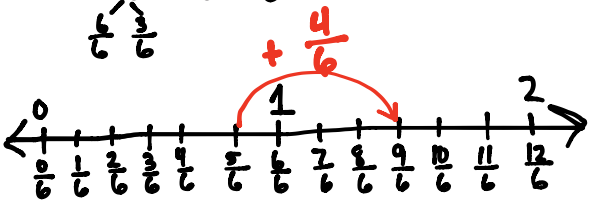

$1\frac{3}{6}-\frac{5}{6}=\frac{9}{6}-\frac{5}{6}=\frac{4}{6}$

$\frac{6}{6}$ $\frac{3}{6}$

d.

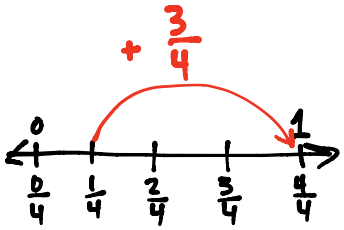

$1-\frac{1}{4}$

$\frac{4}{4}-\frac{1}{4}=\frac{3}{4}$

e.

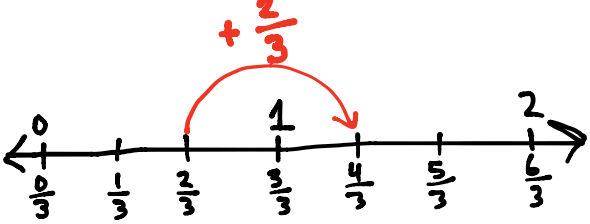

$1\frac{1}{3}-\frac{2}{3}=\frac{4}{3}-\frac{2}{3}=\frac{2}{3}$

$\frac{3}{3}$ $\frac{1}{3}$

f.

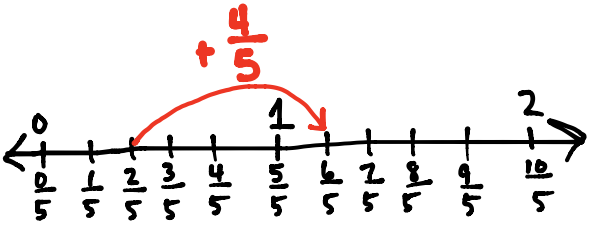

$1\frac{1}{5}-\frac{2}{5}=\frac{6}{5}-\frac{2}{5}=\frac{4}{5}$

$\frac{5}{5}$ $\frac{1}{5}$

© 2014 Common Core, Inc. All rights reserved. commoncore.org

3. Find the difference in two ways. Use number bonds to decompose the total. Part (a) has been completed for you.

a. $1\frac{2}{5} - \frac{4}{5}$

$\frac{5}{5}$ $\frac{2}{5}$

$\frac{5}{5} + \frac{2}{5} = \frac{7}{5}$

$\frac{7}{5} - \frac{4}{5} = \frac{3}{5}$

$\frac{5}{5} - \frac{4}{5} = \frac{1}{5}$

$\frac{1}{5} + \frac{2}{5} = \frac{3}{5}$

b. $1\frac{3}{8} - \frac{7}{8}$

$\frac{8}{8}$ $\frac{3}{8}$

$\frac{8}{8} + \frac{3}{8} = \frac{11}{8}$

$\frac{11}{8} - \frac{7}{8} = \frac{4}{8}$

$\frac{8}{8} - \frac{7}{8} = \frac{1}{8}$

$\frac{1}{8} + \frac{3}{8} = \frac{4}{8}$

c. $1\frac{1}{4} - \frac{3}{4}$

$\frac{4}{4}$ $\frac{1}{4}$

$\frac{4}{4} + \frac{1}{4} = \frac{5}{4}$

$\frac{5}{4} - \frac{3}{4} = \frac{2}{4}$

$\frac{4}{4} - \frac{3}{4} = \frac{1}{4}$

$\frac{1}{4} + \frac{1}{4} = \frac{2}{4}$

d. $1\frac{2}{7} - \frac{5}{7}$

$\frac{7}{7}$ $\frac{2}{7}$

$\frac{7}{7} + \frac{2}{7} = \frac{9}{7}$

$\frac{9}{7} - \frac{5}{7} = \frac{4}{7}$

$\frac{7}{7} - \frac{5}{7} = \frac{2}{7}$

$\frac{2}{7} + \frac{2}{7} = \frac{4}{7}$

e. $1\frac{3}{10} - \frac{7}{10}$

$\frac{10}{10}$ $\frac{3}{10}$

$\frac{10}{10} + \frac{3}{10} = \frac{13}{10}$

$\frac{13}{10} - \frac{7}{10} = \frac{6}{10}$

$\frac{10}{10} - \frac{7}{10} = \frac{3}{10}$

$\frac{3}{10} + \frac{3}{10} = \frac{6}{10}$

© 2014 Common Core, Inc. All rights reserved. commoncore.org