Name _____ Date _____

1 . Directions: Use the standard subtraction algorithm to solve the problems below.

a .

$$\begin{array}{r} 8{,}656 \\ -\ 838 \\ \hline 8{,}818 \end{array}$$

b .

$$\begin{array}{r} 59{,}656 \\ -\ 5{,}880 \\ \hline 53{,}776 \end{array}$$

c .

$$\begin{array}{r} 659{,}656 \\ -\ 579{,}989 \\ \hline 179{,}667 \end{array}$$

d .

$$\begin{array}{r} 294{,}150 \\ -\ 166{,}370 \\ \hline 127{,}780 \end{array}$$

e .

$$\begin{array}{r} 294{,}150 \\ -\ 239{,}089 \\ \hline 55{,}061 \end{array}$$

f .

$$\begin{array}{r} 1{,}294{,}150 \\ -\ 96{,}400 \\ \hline 197{,}750 \end{array}$$

g .

$$\begin{array}{r} 800{,}500 \\ -\ 79{,}989 \\ \hline 720{,}511 \end{array}$$

h .

$$\begin{array}{r} 800{,}500 \\ -\ 45{,}500 \\ \hline 755{,}000 \end{array}$$

i .

$$\begin{array}{r} 800{,}500 \\ -\ 276{,}664 \\ \hline 523{,}836 \end{array}$$

© 2013 Common Core, Inc. Some rights reserved. commoncore.org

This work is licensed under a Creative Commons Attribution-NonCommercial-ShareAlike 3.0 Unported License.

Directions: Use a tape diagram to solve the problems below. Check your answers.

2.

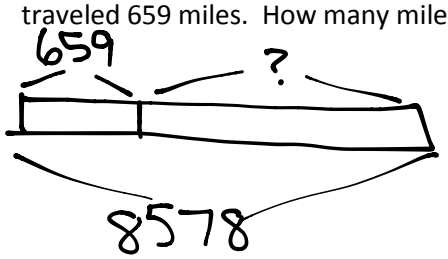

A fishing boat was out to sea for 6 months and traveled a total of 8,578 miles. In the first month, the boat traveled 659 miles. How many miles did the fishing boat travel during the remaining 5 months?

7 8 5 7 8
− 659
7,919 miles

3.

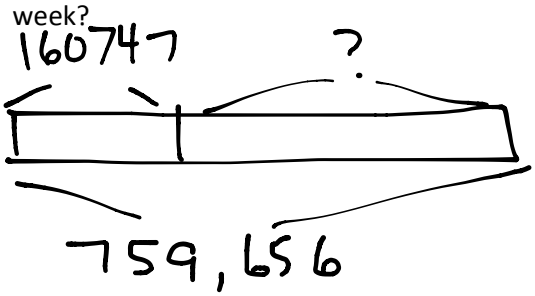

A national monument had 160,747 visitors during the first week of September. A total of 759,656 people visited the monument in September. How many people visited the monument in September after the first week?

7 5 9 6 5 6
− 160747
598,909

4.

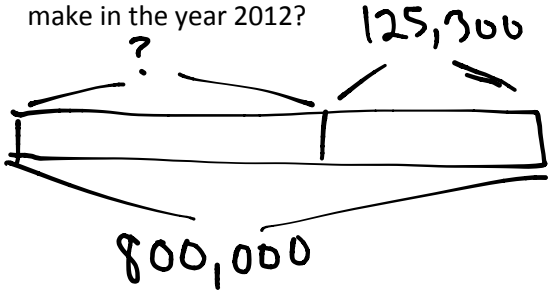

Shadow Software Company earned a total of $800,000 selling programs during the year 2012. $125,300 of that amount was used to pay expenses of the company. How much profit did Shadow Software Company make in the year 2012?

8 0 0 0 0 0
− 125300
674,700

$674,700 profit

5.

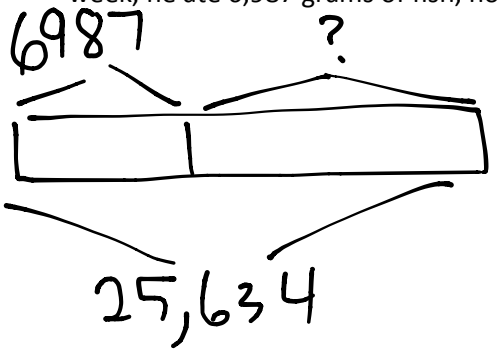

At the local aquarium, Bubba the Seal ate a 25,634 grams of fish during the week. If, on the first day of the week, he ate 6,987 grams of fish, how many grams of fish did he eat during the remainder of the week?

2 5 6 3 4
− 6987
18,647

18,647 grams

© 2013 Common Core, Inc. Some rights reserved. commoncore.org
This work is licensed under a Creative Commons Attribution-NonCommercial-ShareAlike 3.0 Unported License.