Name _____ Date _____

1 . Use the standard algorithm to solve the following subtraction problems.

a.
$$\begin{array}{r} 71,\cancel{2}^{8}\,8^{1}9 \\ -\,21,492 \\ \hline 50,497 \end{array}$$

b.
$$\begin{array}{r} 2\,\cancel{3}^{16}\,\cancel{7}^{6}1,\cancel{2}^{8}\,8^{1}9 \\ -\,96,492 \\ \hline 275,497 \end{array}$$

c.
$$\begin{array}{r} 3\,\cancel{4}^{6}\,\cancel{1}^{0}\,\cancel{0}^{9}\,8^{1}9 \\ -\,25,192 \\ \hline 345,897 \end{array}$$

d.
$$\begin{array}{r} 879,\cancel{2}^{8}\,8^{1}9 \\ -\,721,492 \\ \hline 158,497 \end{array}$$

e.
$$\begin{array}{r} 7\,\cancel{8}^{1}\,7\,\cancel{9}^{8}\,\cancel{2}^{9}\,0^{1}9 \\ -\,788,492 \\ \hline 90,517 \end{array}$$

f.
$$\begin{array}{r} 879,989 \\ -\,21,070 \\ \hline 858,919 \end{array}$$

g.
$$\begin{array}{r} 87\,\cancel{2}^{8},\,\cancel{0}^{9}\,\cancel{0}^{9}\,0^{1} \\ -\,21,989 \\ \hline 857011 \end{array}$$

h.
$$\begin{array}{r} 1\,\cancel{2}^{1}\,7\,\cancel{9}^{8}\,\cancel{2}^{12}\,8^{1}9 \\ -\,191,492 \\ \hline 87,897 \end{array}$$

i.
$$\begin{array}{r} 4\,\cancel{5}^{9}\,\cancel{0}^{1}0,989 \\ -\,242,000 \\ \hline 258,989 \end{array}$$

© 2013 Common Core, Inc. Some rights reserved. commoncore.org
This work is licensed under a Creative Commons Attribution-NonCommercial-ShareAlike 3.0 Unported License.

Directions: Draw a tape diagram to represent each problem. Use numbers to solve and write your answer as a statement.

2.

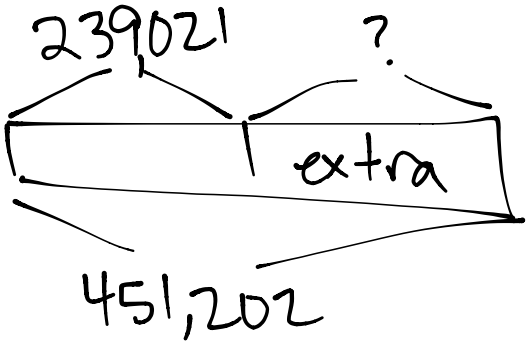

Jason ordered 239,021 pounds of flour to be used in his 25 bakeries. The company delivering the flour showed up with 451,202 pounds. How many extra pounds of flour were delivered?

$$\begin{array}{r} 451{,}202 \\ -\ 239{,}021 \\ \hline 212{,}181 \end{array}$$

extra

3.

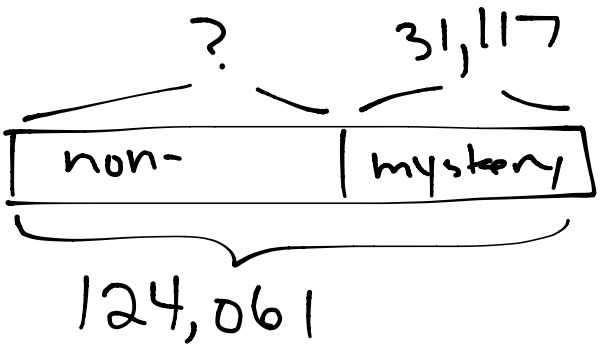

In May, the New York Public Library had 124,061 books checked out. Of those books, 31,117 were mystery books. How many of checked out books were not mystery books?

$$\begin{array}{r} 124{,}061 \\ -\ 31{,}117 \\ \hline 92{,}944 \end{array}$$

4.

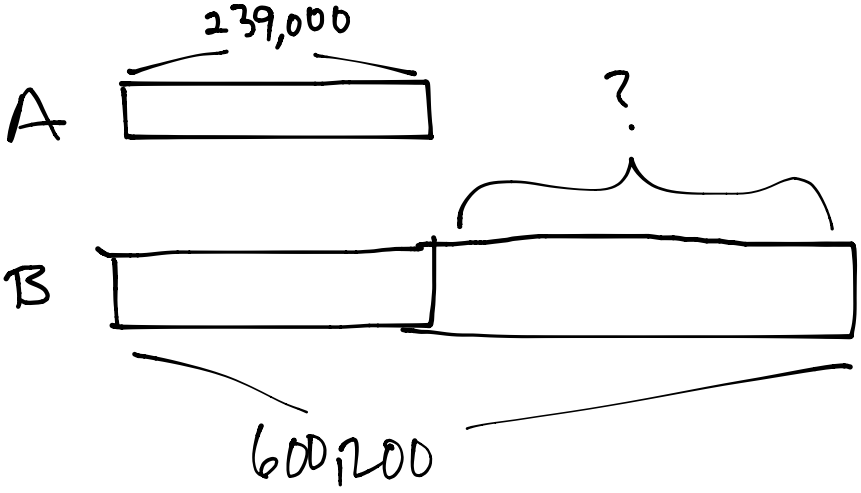

A Class A dump truck can haul 239,000 pounds of dirt. A Class C dump truck can haul 600,200 pounds of dirt. How many more pounds can a Class C truck haul than a Class A truck?

$$\begin{array}{r} 600{,}200 \\ -\ 239{,}000 \\ \hline 361{,}200 \end{array}$$

© 2013 Common Core, Inc. Some rights reserved. commoncore.org
This work is licensed under a Creative Commons Attribution-NonCommercial-ShareAlike 3.0 Unported License.