Name _____ Date _____

Use the grid to construct the following. Name the figure you drew using one of the terms in the word box.

WORD BOX
Parallelogram
Trapezoid
Rectangle
Square
Rhombus

1.

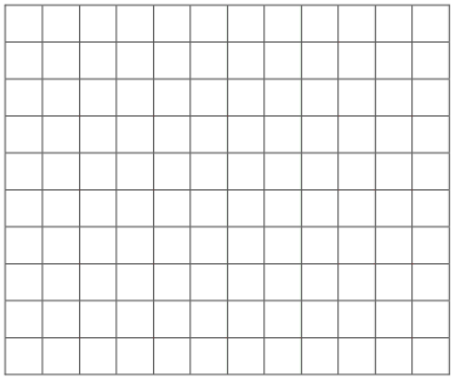

Construct a quadrilateral with only one set of parallel sides.
   Which shape did you create?

2.

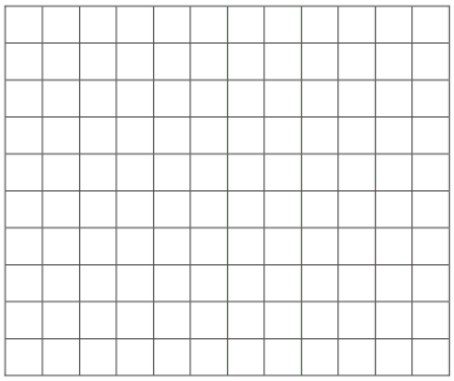

Construct a quadrilateral with one set of parallel sides and two right angles.
   Which shape did you create?

3.

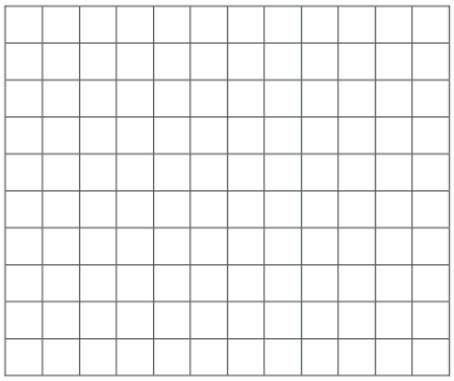

Construct a quadrilateral with two sets of parallel sides.
   Which shape did you create?

This work is derived from Eureka Math ™ and licensed by Great Minds. ©2015-Great Minds. eureka math.org
This file derived from G4-M4-TE-1.3.0-06.2015
This work is licensed under a Creative Commons Attribution-NonCommercial-ShareAlike 3.0 Unported License.

4.

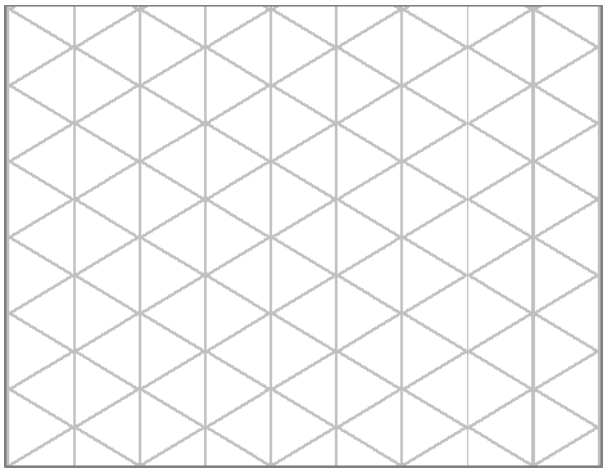

Construct a quadrilateral with all sides of equal length. Which shape did you create?

5.

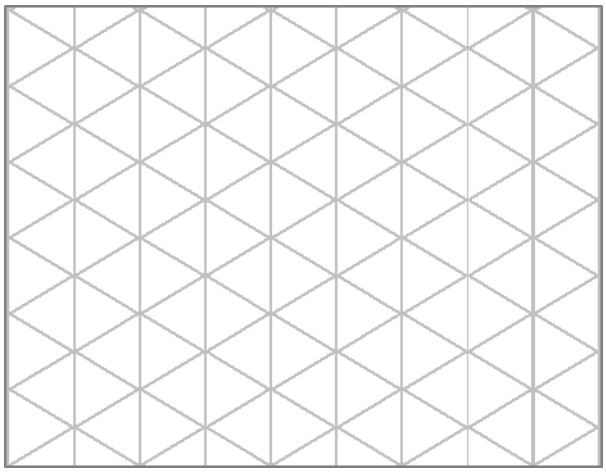

Construct a rectangle with all sides of equal length. Which shape did you create?

This work is derived from Eureka Math ™ and licensed by Great Minds. ©2015-Great Minds. eureka math.org
This file derived from G4-M4-TE-1.3.0-06.2015

This work is licensed under a Creative Commons Attribution-NonCommercial-ShareAlike 3.0 Unported License.