7. A triangle with side lengths of 1 and 4.

8. A triangle with side lengths of 2 and 5

9. A triangle with side lengths of 6 and 2

10. A triangle with side lengths 5 and 4

11. A triangle with side lengths of 5

12. A triangle with side lengths 5 and 6

13. A triangle with side lengths of 7 and 3

14. A triangle with side lengths of 7 and 5