How might having a lot of oil affect Southwest Asia? List at least three ways you think this resource might affect the people and places in this region. An example is done for you.

- This resource might provide jobs for many people.

© Teachers' Curriculum Institute

Read Sections 1 and 2. Then create an illustrated dictionary of the Geoterms by completing these tasks:

- Create a symbol or an illustration to represent each term.
- Write a definition of each term in your own words.
- Write a sentence that includes the term and the words *Southwest Asia*.

Geoterm and Symbol	**Definition**	**Sentence**
crude oil		
nonrenewable resource		
oil reserves		
renewable resource		

© Teachers' Curriculum Institute

3 The Geology and Geography of Oil

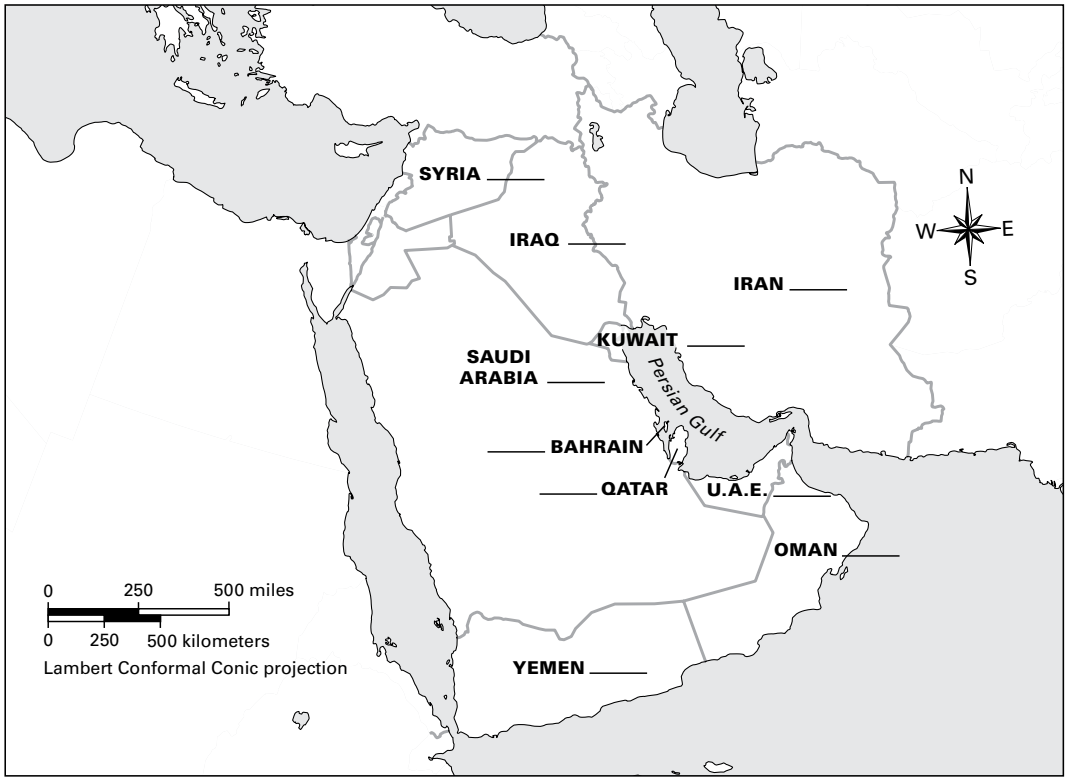

Read Section 3. Then, on the map, rank each of Southwest Asia's oil countries according to the size of its proven oil reserves. Label them from 1 (largest reserve) to 10 (smallest reserve). Shade the three countries with the largest oil reserves.

Southwest Asia: Who Has the Oil?

Answer these questions:

- How does oil form? Explain the process in at least three steps.

- Why is so much oil buried under Southwest Asia?

- Are oil reserves distributed equally among the countries of Southwest Asia? Explain.

© Teachers' Curriculum Institute

4 Oil Wealth and People's Well-Being

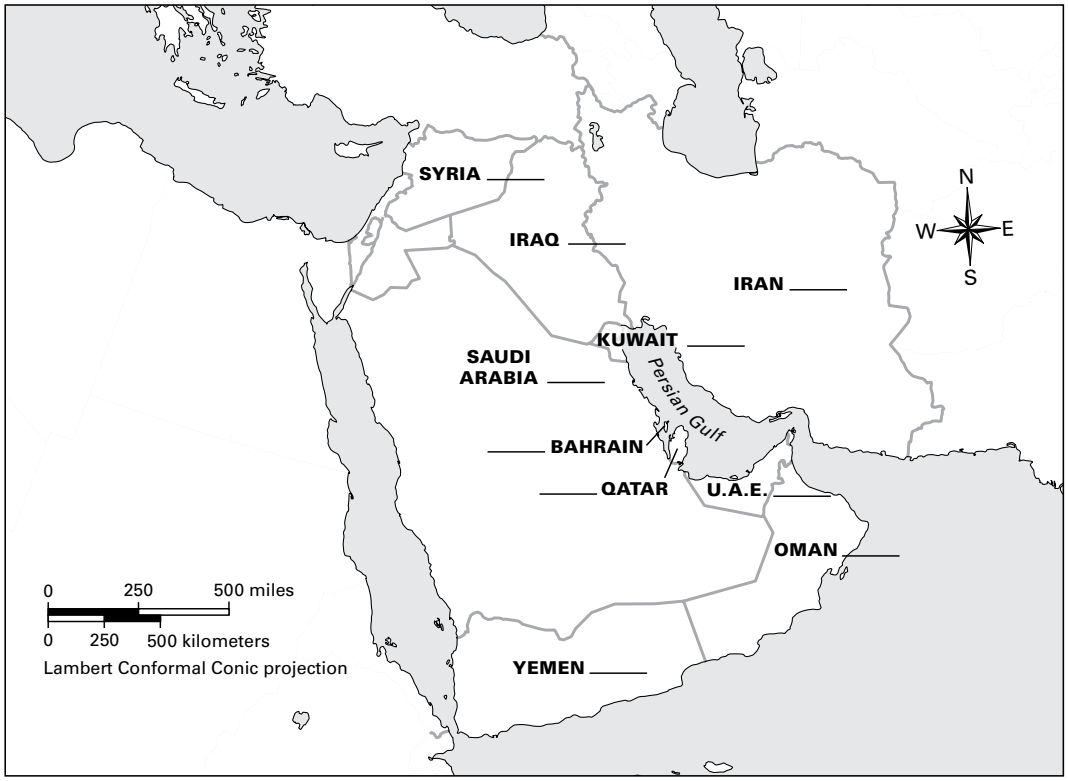

Read Section 4. Then, on the map, rank each of Southwest Asia's oil countries according to its Human Development Index (HDI) rank. Label them from 1 (highest rank) to 10 (lowest rank). Shade the three countries with the highest HDI ranks.

Southwest Asia: Measuring Well-Being with HDI

Answer these questions:

- How has oil made the people of Southwest Asia better off?

- Why isn't per capita GDP always an accurate reflection of people's wealth?

- What are some examples of why some oil countries haven't been able to end poverty?

© Teachers' Curriculum Institute

5 The Price and Flow of Oil

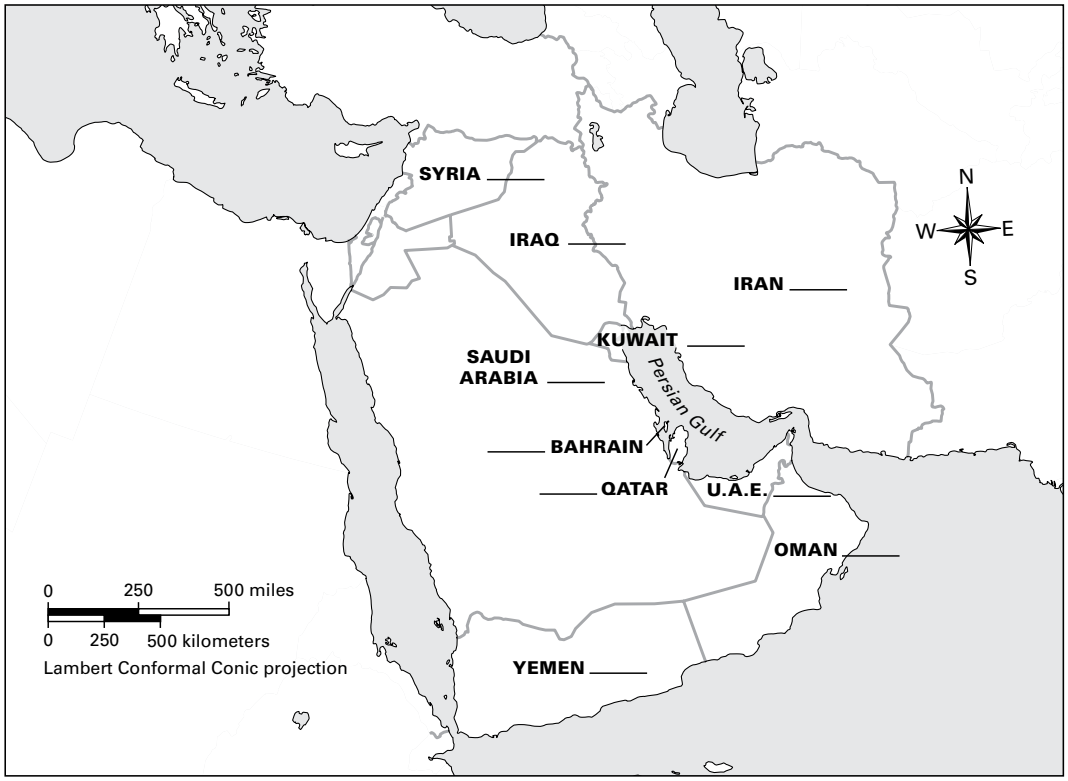

Read Section 5. Then, on the map, place an X on the lines for the countries that are OPEC members. Circle the names of the Southwest Asian countries who were top contributors to the costs of the Persian Gulf War.

Southwest Asia: OPEC Members and Persian Gulf War Contributors

Answer these questions:

- What have been the goals of Southwest Asian OPEC members?

- What two realities have limited OPEC's power?

- What were the two types of coalition members in the Persian Gulf War? Why were they coalition members?

© Teachers' Curriculum Institute

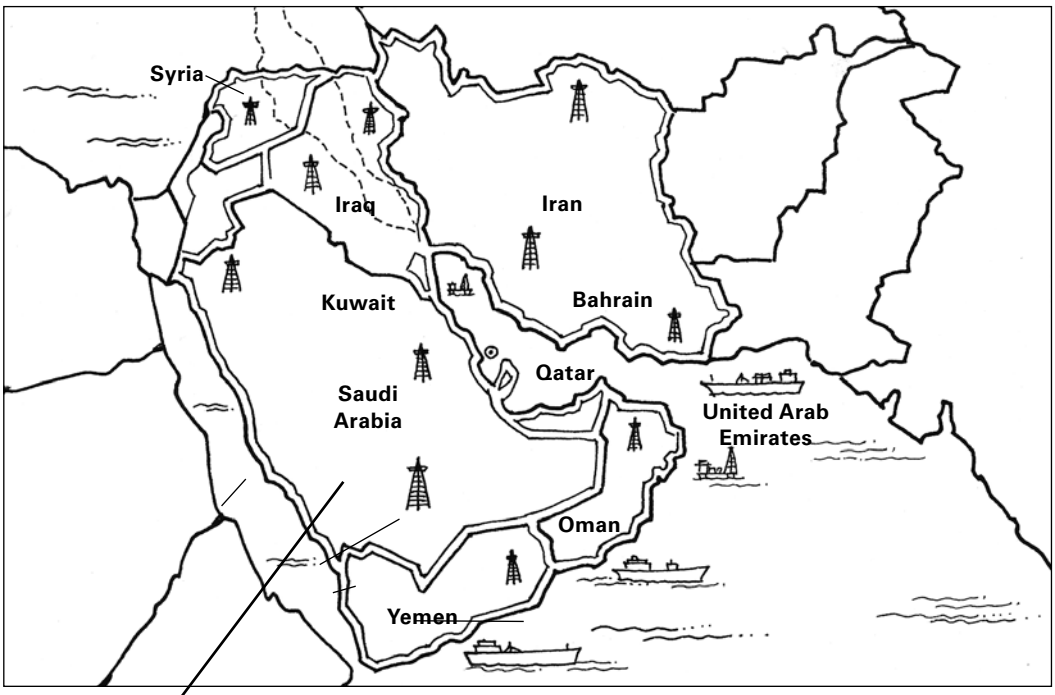

Explain the title of Lesson 24 by adding to the map below.

- Around the map, write at least three sentences explaining how oil has affected Southwest Asia.
- Your sentences should mention at least three countries in Southwest Asia.
- Your sentences should use at least three of this chapter's Geoterms: *crude oil, nonrenewable resource, oil reserves,* and *renewable resource*.
- Connect each sentence to a specific part of the map with a line.

An example is done for you.

Oil in Southwest Asia: How "Black Gold" Has Shaped a Region

Saudi Arabia has the largest known oil reserves in Southwest Asia.

© Teachers' Curriculum Institute