Name _____ Date _____

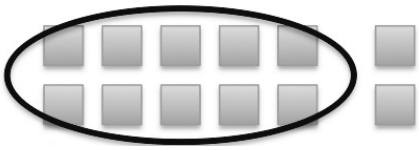

I have 10 ones and 2 ones.

Count and circle 10 things. Tell how many there are in two parts, 10 ones and some more ones.

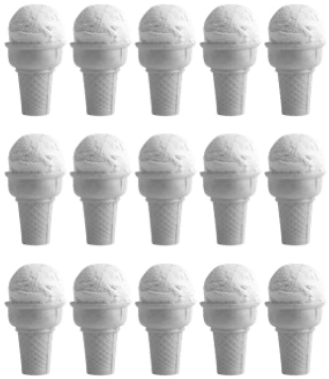

I have 10 ones and ___ ones.

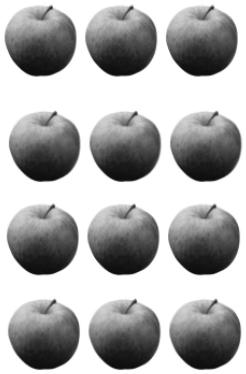

I have ___ ones and ___ ones.

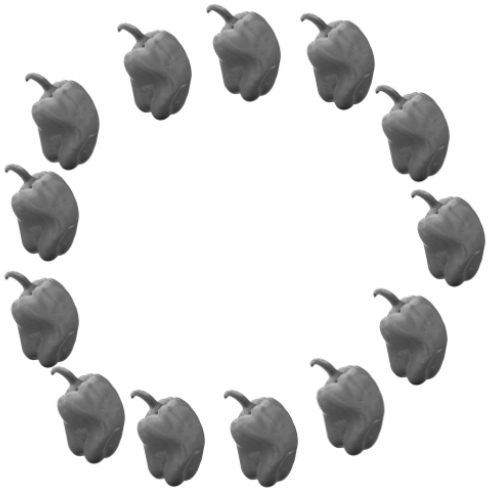

I have ___ ones and ___ ones.

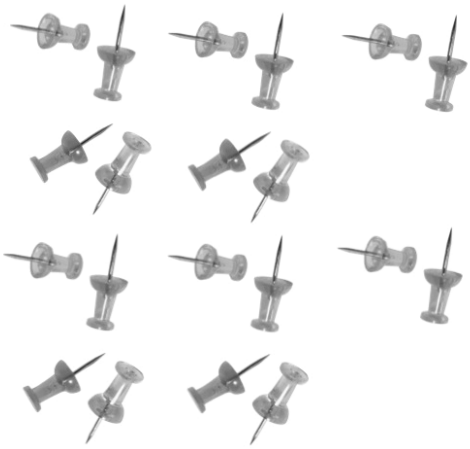

I have ___ ones and ___ ones.

©2015 Great Minds. eureka-math.org

Draw your picture to match the words. Circle 10 ones.

I have 10 ones and 3 ones:

I have 10 ones and 8 ones:

©2015 Great Minds. eureka-math.org