Name_____

Inscribed Angles

Date_____ Period____

State if each angle is an inscribed angle. If it is, name the angle and the intercepted arc.

1)

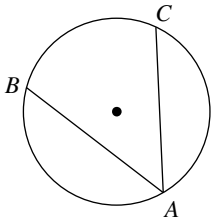

2)

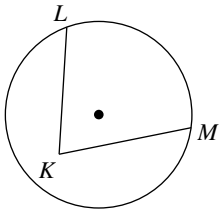

3)

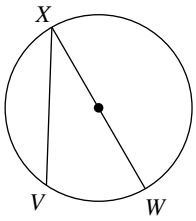

4)

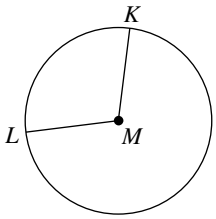

Find the measure of the arc or angle indicated.

5)

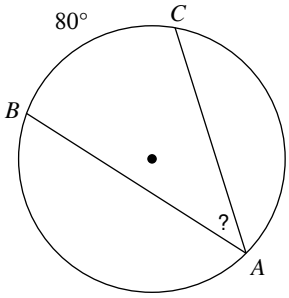

6)

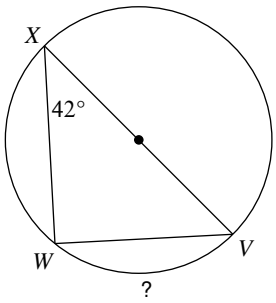

7)

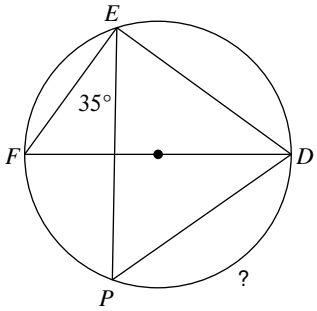

8)

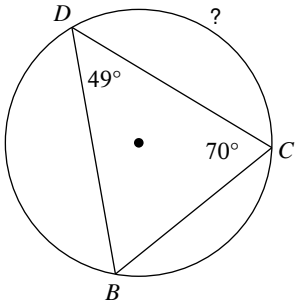

9)

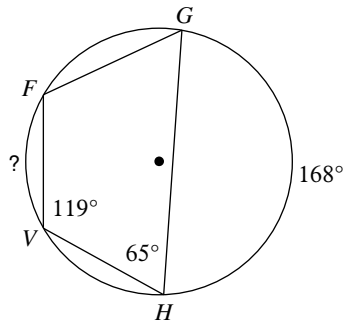

10)

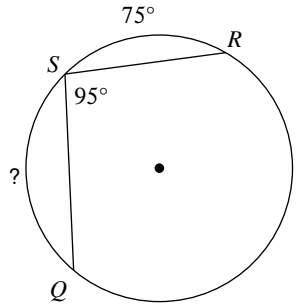

Solve for *x*.

11)

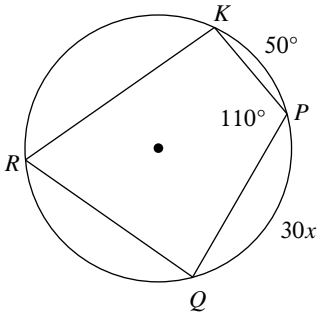

12)

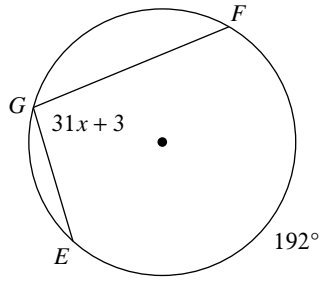

Find the measure of the arc or angle indicated.

13)

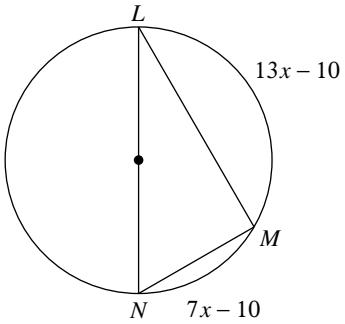

Find $m\angle NLM$

14)

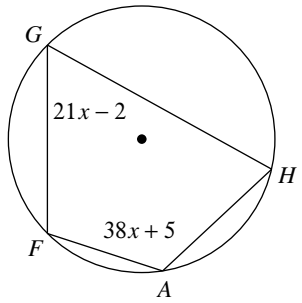

Find $m\widehat{FGH}$

Solve for *x* and *y*.

15)

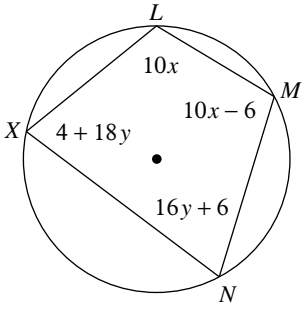

16)

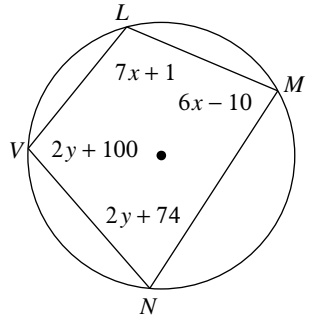

Name_____

Inscribed Angles

Date_____ Period____

State if each angle is an inscribed angle. If it is, name the angle and the intercepted arc.

1)

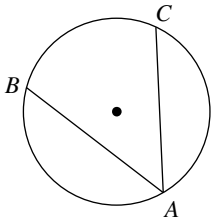

Yes; $m\angle BAC$, $\widehat{BC}$

2)

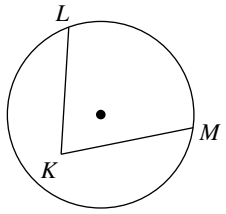

No

3)

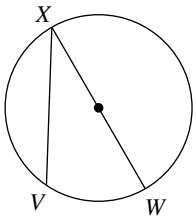

Yes; $m\angle WXV$, $\widehat{WV}$

4)

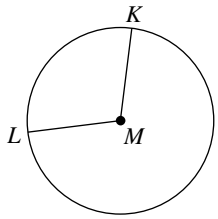

No

Find the measure of the arc or angle indicated.

5)

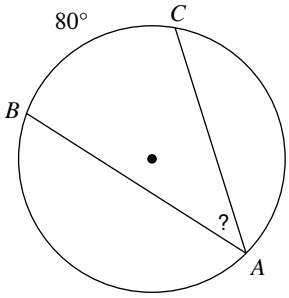

40°

6)

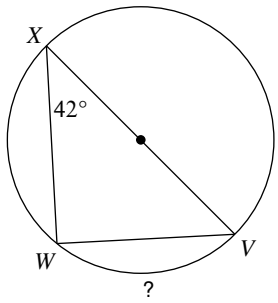

84°

7)

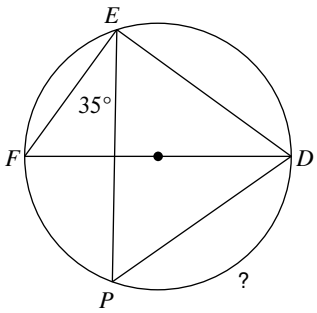

110°

8)

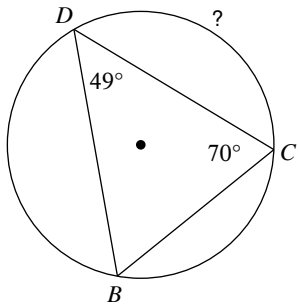

122°

9) 60°

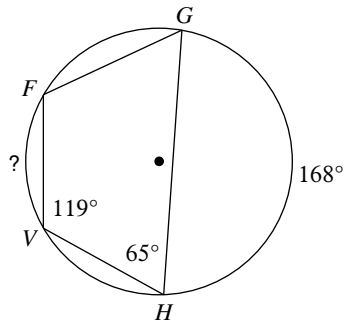

10)

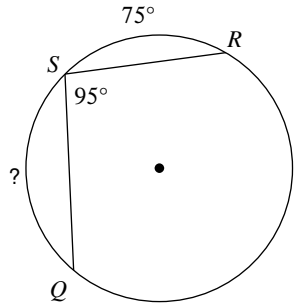

95°

Solve for *x*.

11)

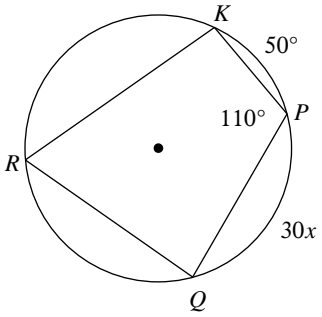

3

12)

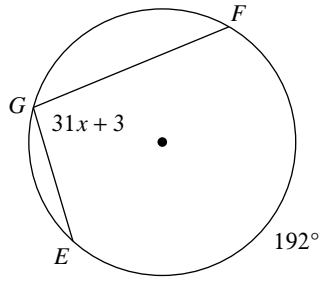

3

Find the measure of the arc or angle indicated.

13)

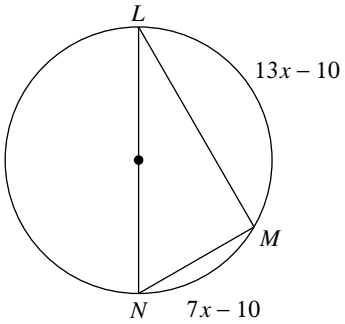

Find $m\angle NLM$ 30°

14)

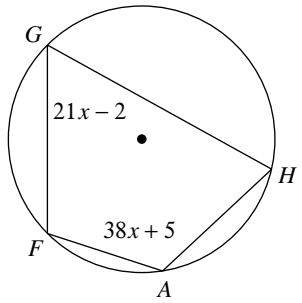

Find $m\widehat{FGH}$

238°

Solve for *x* and *y*.

15)

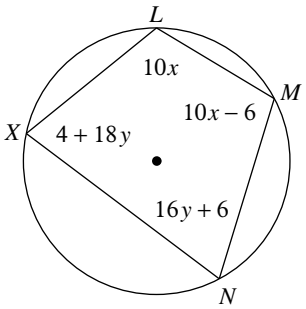

$x = 11,\ y = 4$

16)

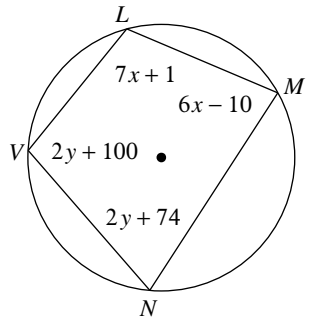

$x = 15,\ y = 0$

Create your own worksheets like this one with **Infinite Geometry**. Free trial available at KutaSoftware.com