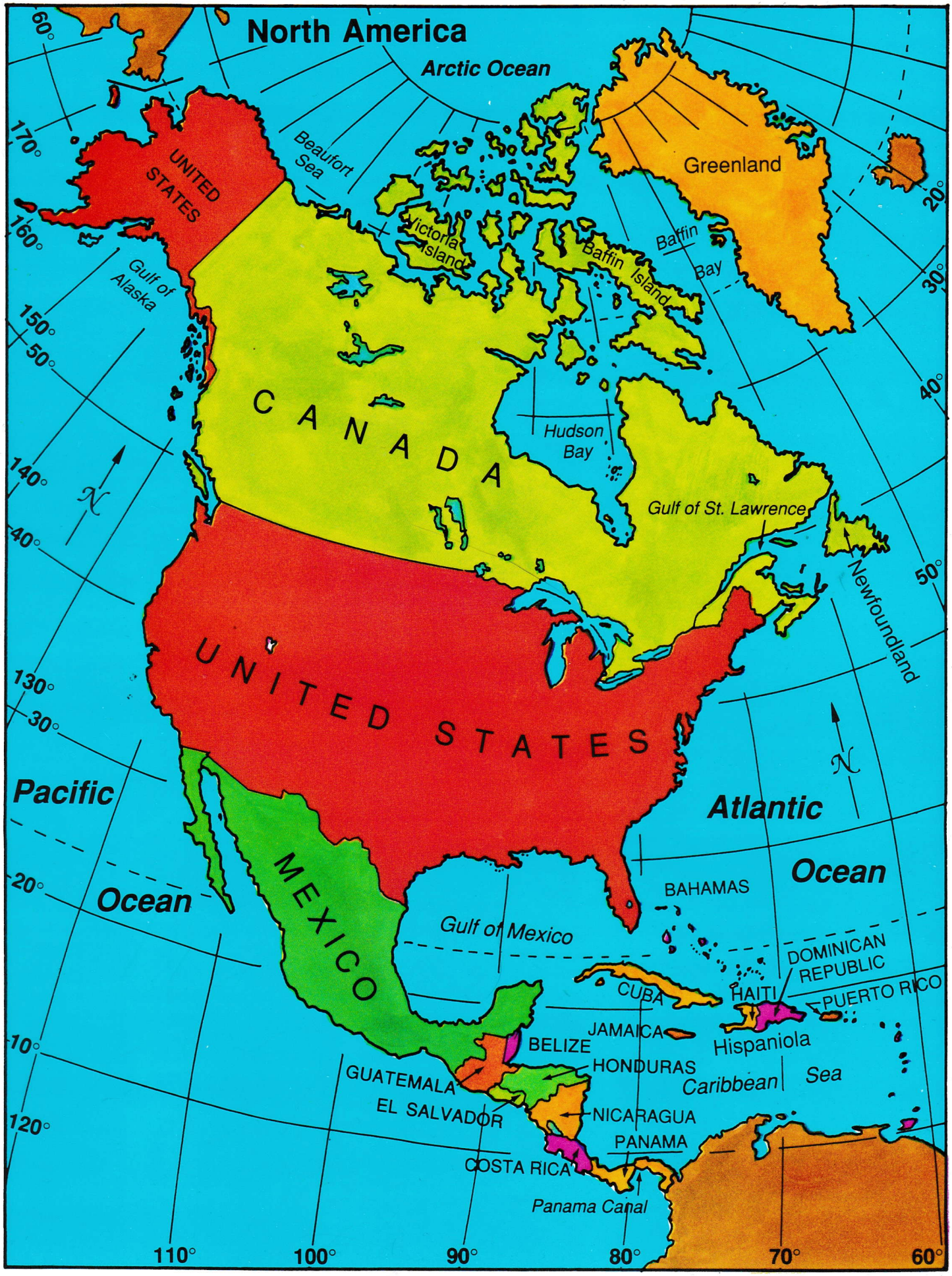

© Milliken Publishing Company

North America

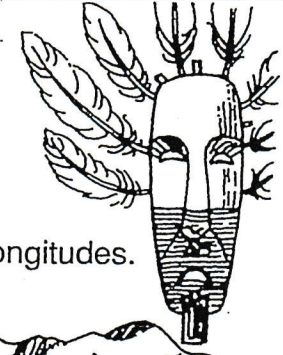

Use the maps or additional references to complete the following.

1. Label the Arctic Ocean, Atlantic Ocean, and Pacific Ocean.

2.

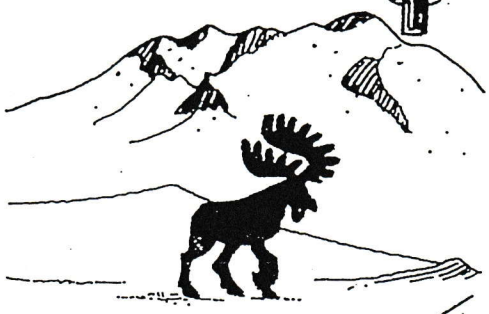

Label these bodies of water and match them with their latitudes and longitudes.

C	Hudson Bay	a.	70°N	60°W
G	Gulf of Mexico	b.	15°N	75°W
B	Caribbean Sea	c.	60°N	90°W
F	Gulf of St. Lawrence	d.	09°N	80°W
A	Baffin Bay	e.	58°N	145°W
H	Beaufort Sea	f.	48°N	62°W
E	Gulf of Alaska	g.	25°N	90°W
D	Panama Canal	h.	72°N	140°W

3.

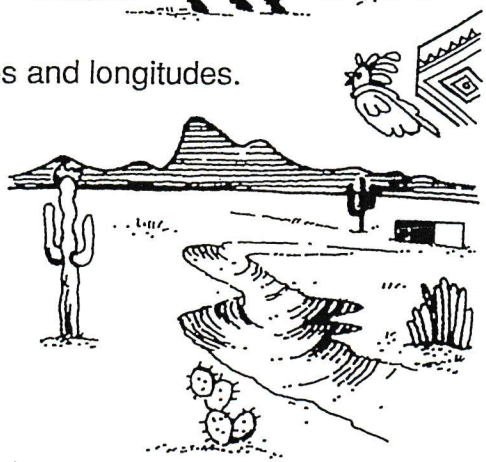

Label these islands and match them with their latitudes and longitudes.

E	Cuba	a.	70°N	110°W
C	Jamaica	b.	18°N	67°W
D	Hispaniola *	c.	18°N	78°W
F	Greenland	d.	18°N	73°W
G	Baffin Island	e.	22°N	80°W
B	Puerto Rico	f.	70°N	40°W
H	Newfoundland	g.	70°N	72°W
A	Victoria Island	h.	49°N	56°W

4. Label these countries: Mexico, United States, Canada, Panama, Cuba, Nicaragua, Costa Rica, Dominican Republic, and Bahamas.

5.

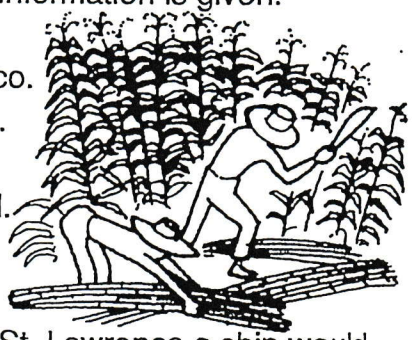

Using map 2a, answer the following statements as true or false. If you cannot answer from the map, put a question mark to indicate that not enough information is given.

T Baffin Bay is west of Greenland.
F The Caribbean Sea lies southwest of the Gulf of Mexico.
T Haiti is on the same island as the Dominican Republic.
X Lake Superior is larger than Great Bear Lake.
T The Gulf of St. Lawrence is just west of Newfoundland.
X Victoria Island is larger than Ellesmere Island.

6. To sail from a city on the Gulf of Alaska to a city on the Gulf of St. Lawrence a ship would probably have to go south and southeast across the PACIFIC Ocean, through the PANAMA Canal, north across the CARIBBEAN Sea, between the islands of Cuba and HAITI, into the ATLANTIC Ocean, and then between the North American mainland and the island of NEWFOUNDLAND to reach its destination.