Word Problems

Made by ... Doodle Bugs

www.ilovedoodlebugs.com

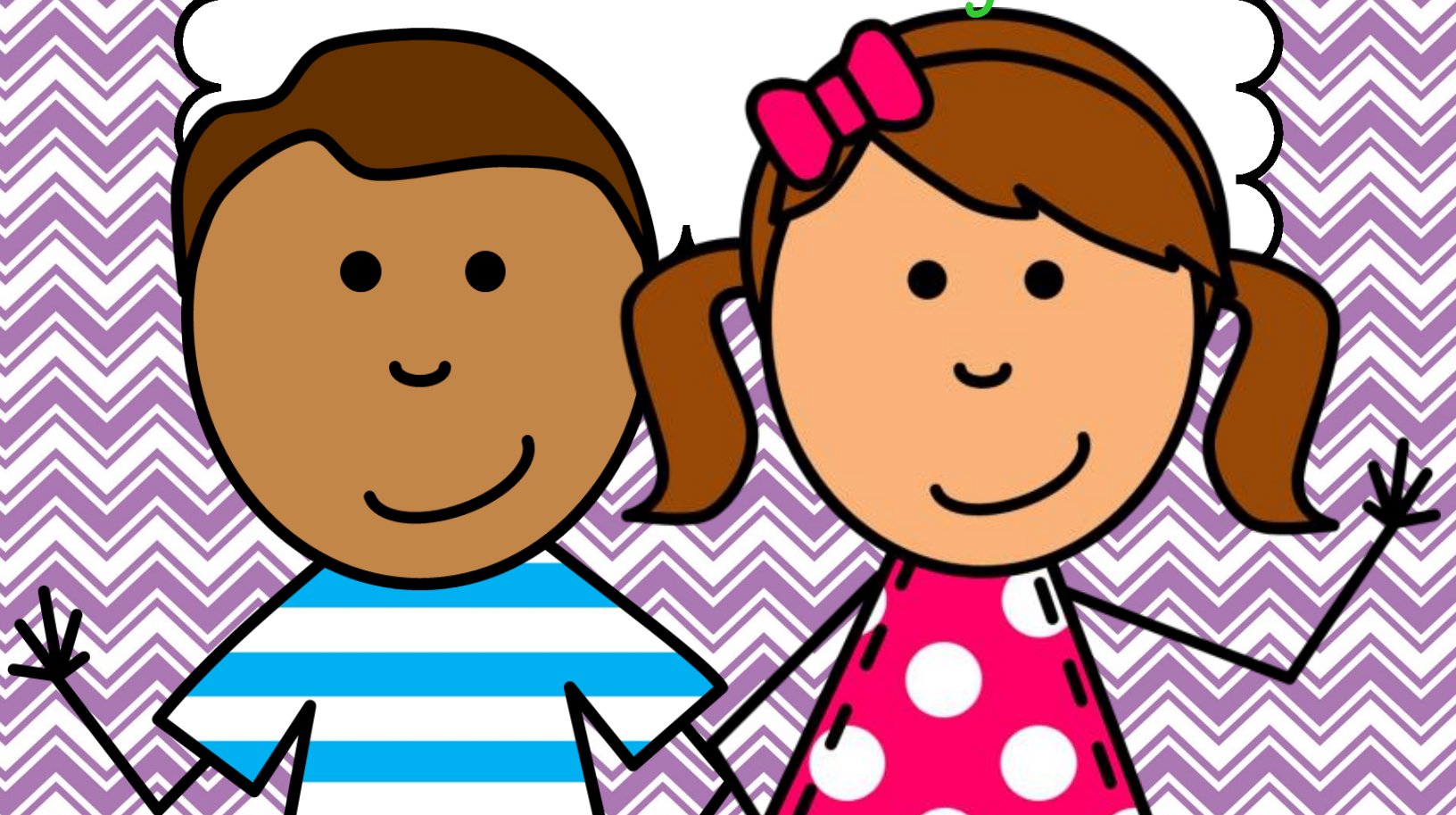

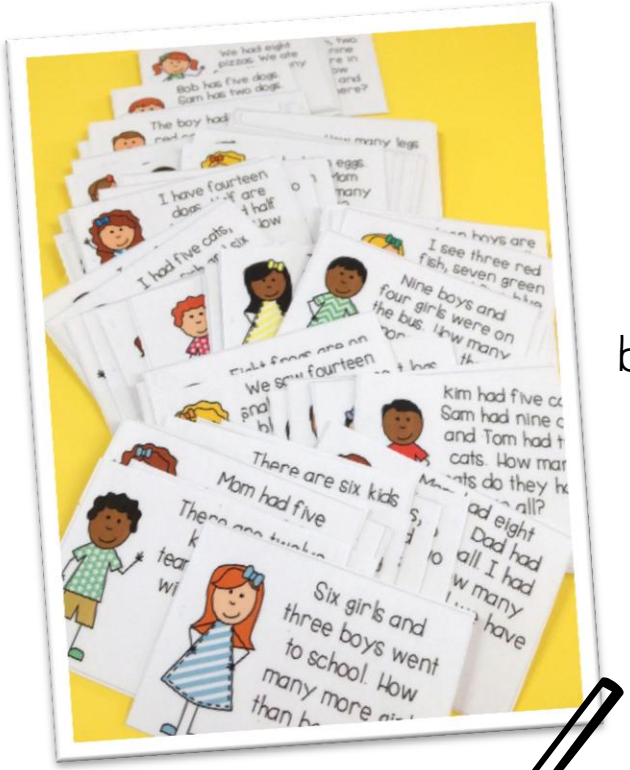

Daily Word Problems

This unit features 72 different daily word problems that includes basic addition and subtraction with 2 and 3 numbers. It also features a black and white version.

- I use these cards under my document camera each morning.
- The cards are not numbered because they would also make easy {and super quick} math centers.
- The black and white cards can also be used in math journals!
- The document is set up to be printed 4 per page but I printed mine 8 per page. When you print: {1} Select the box that says MULTPLE {2} ENTER 2 ON THE PAGES PER SHEET BOX {3}UNDER ORIENTATION- CLICK THE CIRCLE THAT SAYS LANDSCAPE {4} CLICK PRINT!

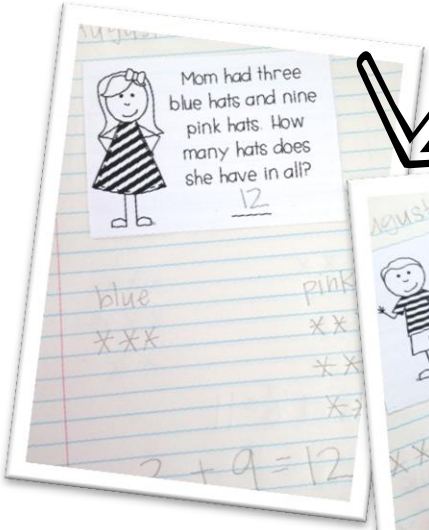

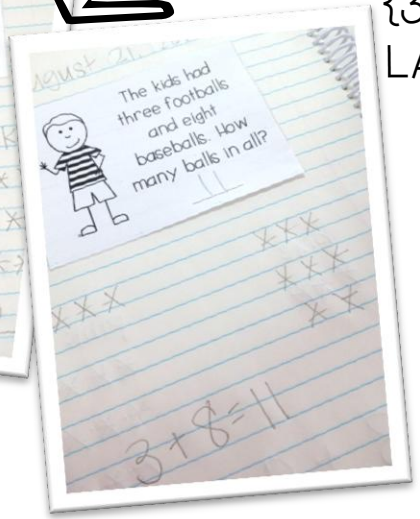

Great for Common Core!

Kindergarten:.K.OA.A.2
1st Grade:.1.OA.A.1
2nd Grade:..2.OA.A.1

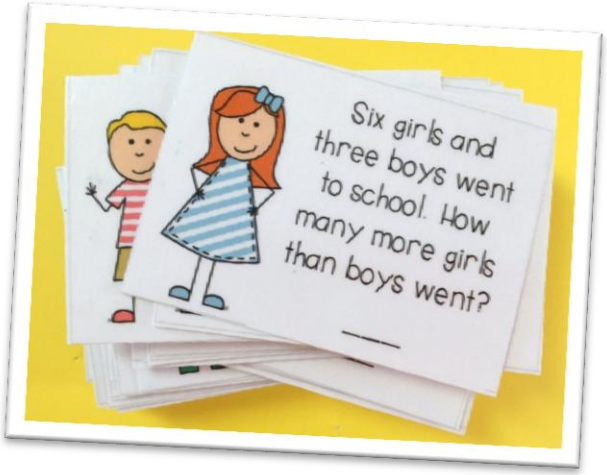

© Doodle Bugs Teaching - www.ilovedoodlebugs.com

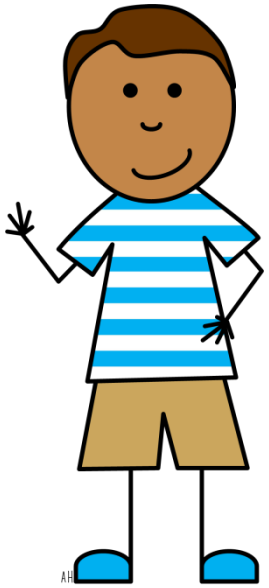

I have eight dogs and three cats. How many pets do I have in all?

_____

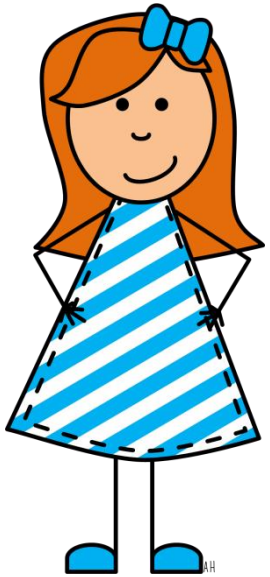

I see four black dogs and five brown dogs. How many dogs do I see in all?

_____

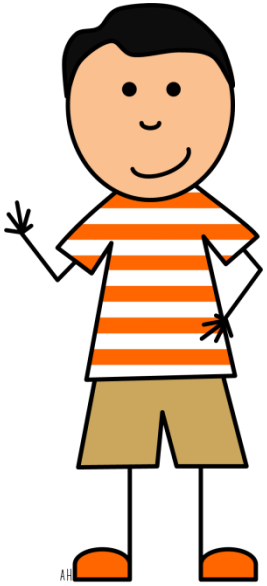

Mom had four cookies. Dad had six cookies. How many cookies do they have in all?

_____

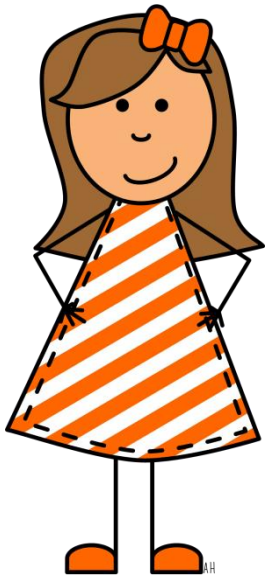

Five green frogs and three brown frogs are on a log. How many frogs in all?

_____

© Doodle Bugs Teaching - www.ilovedoodlebugs.com

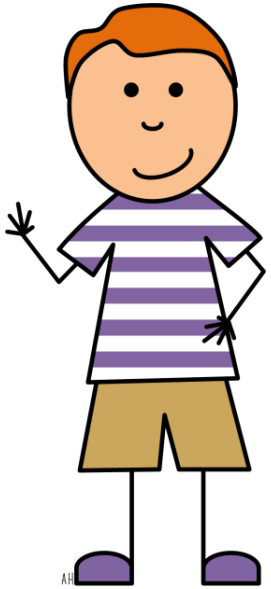

The kids had three footballs and eight baseballs. How many balls in all?

_____

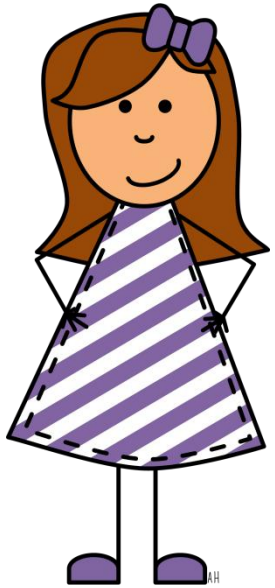

Five girls and two boys are at school. How many kids are at school?

_____

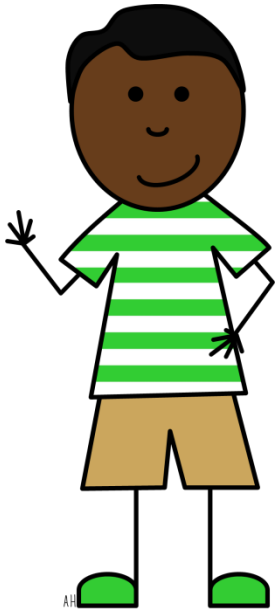

I see eight blue fish and five green fish. How many fish do I see in all?

_____

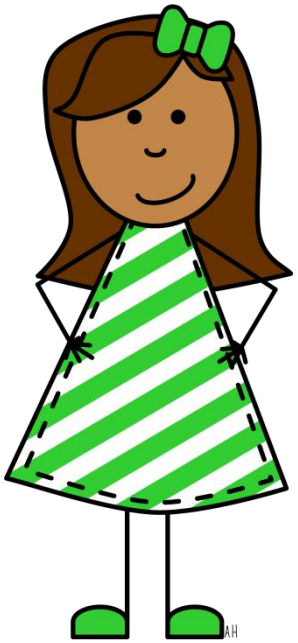

Mom had three blue hats and nine pink hats. How many hats does she have in all?

_____

© Doodle Bugs Teaching - www.ilovedoodlebugs.com

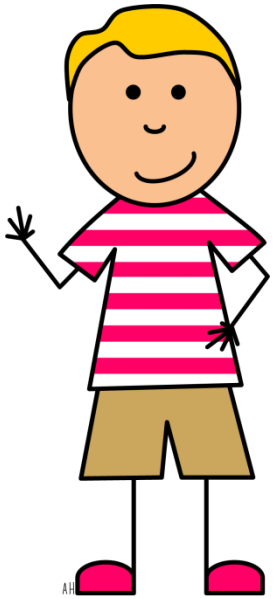

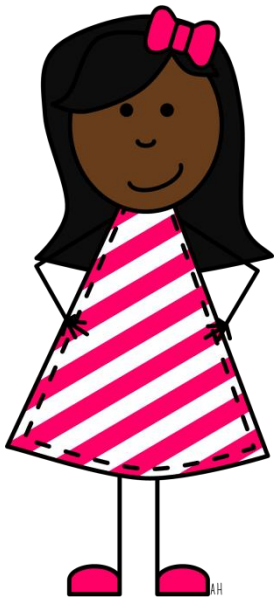

Dad saw four red trucks and nine black trucks. How many trucks did he see in all?

___

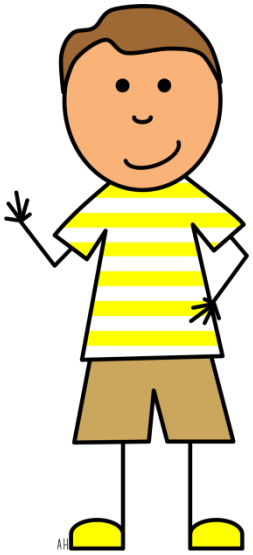

I had three apples. Mom had ten apples. How many apples did we have in all?

___

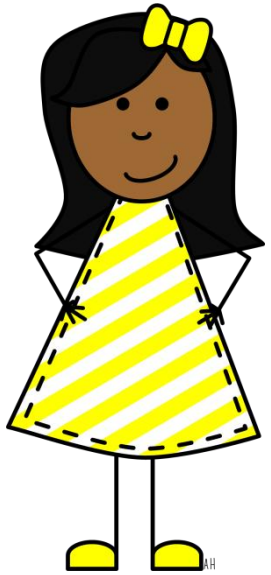

The boy had three red caps and two blue caps. How many caps did he have in all?

_____

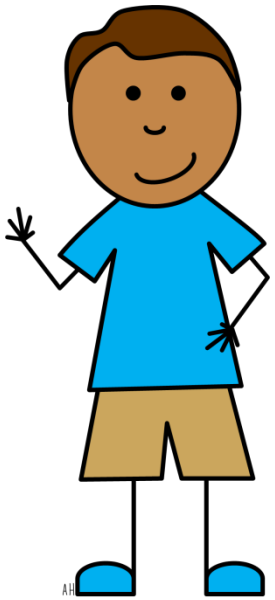

I ate three cupcakes and seven cakes. How many did I eat in all?

_____

© Doodle Bugs Teaching - www.ilovedoodlebugs.com

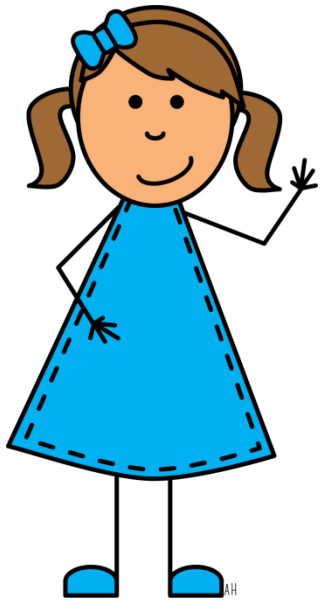

I see four black dogs, three white dogs and two brown dogs. How many dogs do I see in all?

___

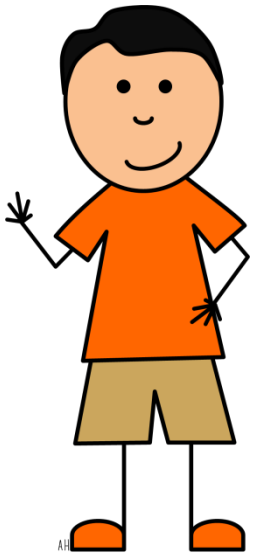

I had five cats, eight fish and six dogs. How many pets did I have in all?

___

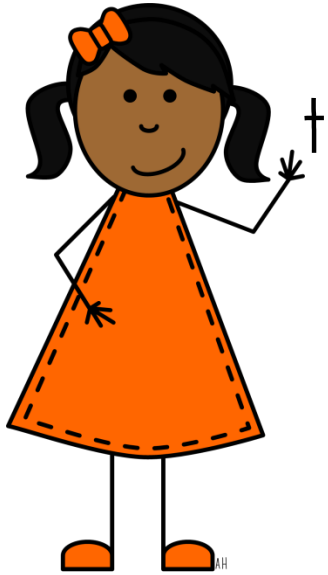

Sam ate eight cupcakes, two cakes and three cookies. How many did he eat in all?

_____

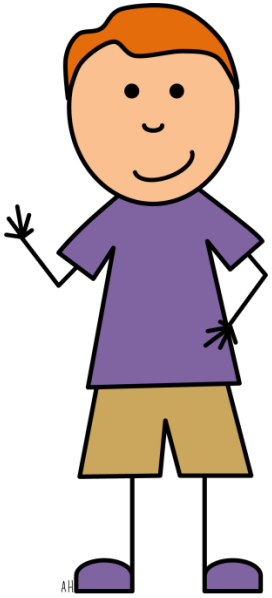

Five green frogs, three yellow frogs and two brown frogs are on the tree. How many frogs in all?

____

© Doodle Bugs Teaching - www.ilovedoodlebugs.com

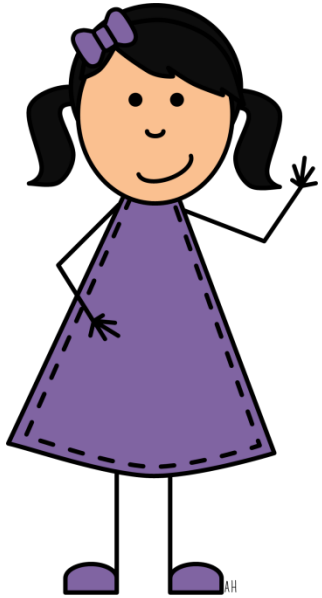

Four green trucks, six red trucks and four white trucks are on the road. How many trucks in all?

_____

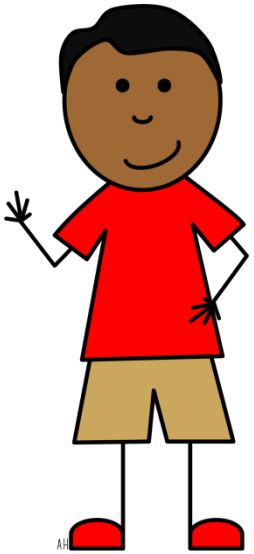

Five girls, two boys and one dog are on the bus. How many are on the bus in all?

____

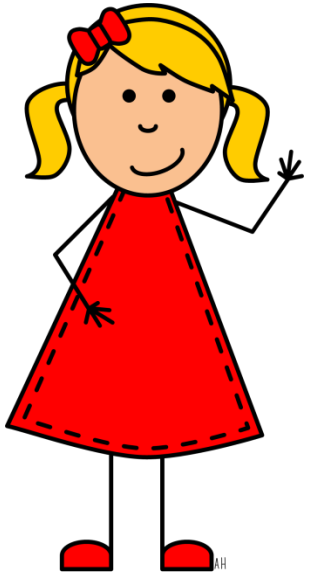

Kim had five cats, Sam had nine cats and Tom had two cats. How many cats do they have in all?

_____

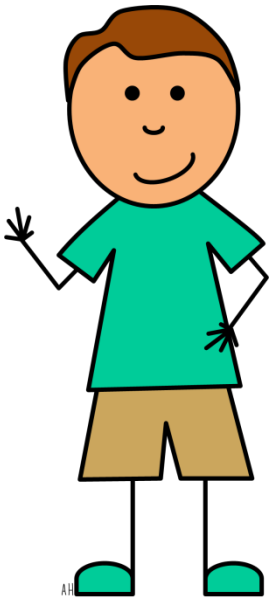

We had three footballs, five baseballs and four basketballs. How many balls in all?

_____

© Doodle Bugs Teaching - www.ilovedoodlebugs.com

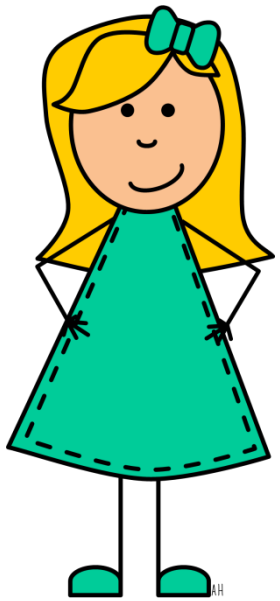

Mom had eight gumballs. Dad had one gumball. I had seven. How many gumballs did we have in all?

_____

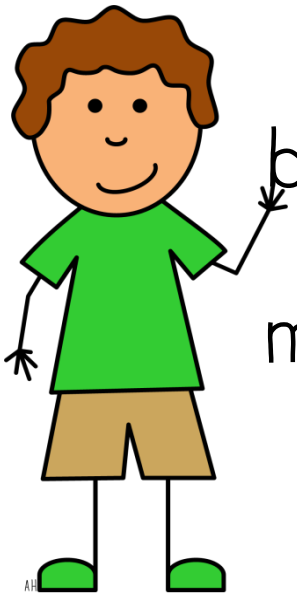

I see three red fish, seven green fish and five blue fish. How many fish are there in all?

____

My dog has five brown spots, two black spots and two white spots. How many spots does he have in all?

_____

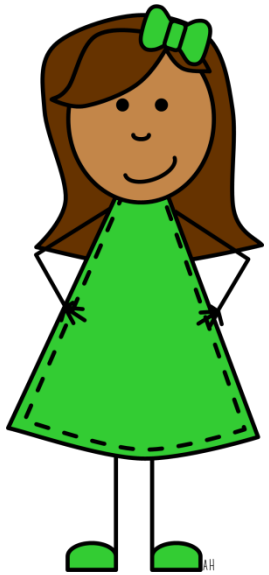

We had three footballs, five baseballs and four basketballs. How many balls in all?

_____

© Doodle Bugs Teaching - www.ilovedoodlebugs.com

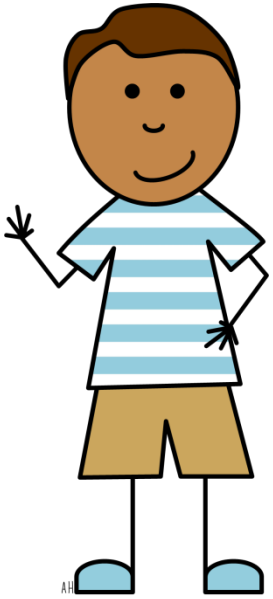

Five dogs are in the truck. Three dogs got out. How many dogs are left in the truck?

_____

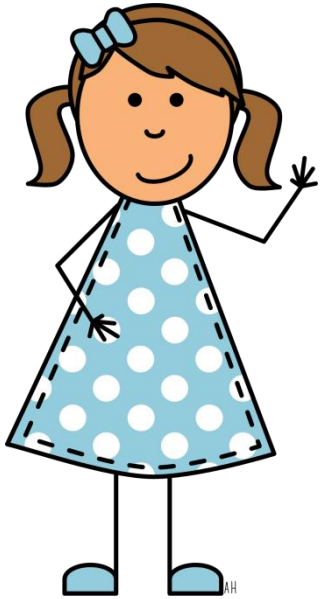

Ten girls are at school. Five girls went home. How many girls are left?

____

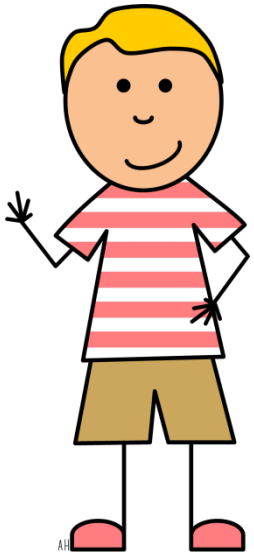

Tom had nine hotdogs. He ate four. How many does he have left?

_____

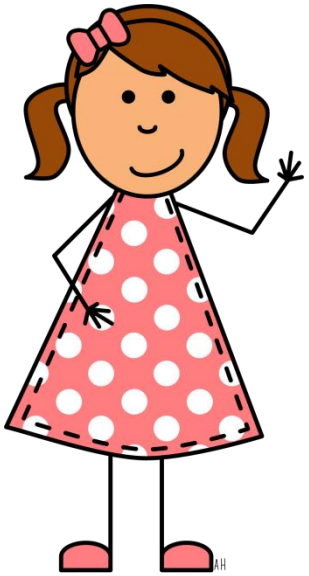

Meg had thirteen cupcakes. She ate three. How many does she have left?

_____

© Doodle Bugs Teaching - www.ilovedoodlebugs.com

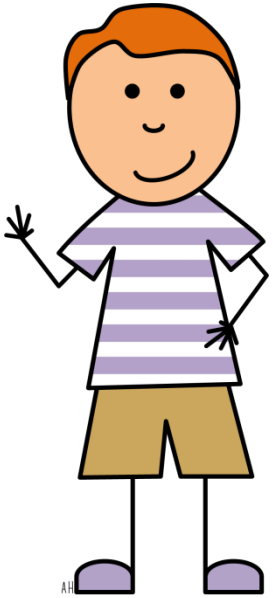

Eight frogs are on a log. Six frogs jumped off. How many frogs are left on the log?

_____

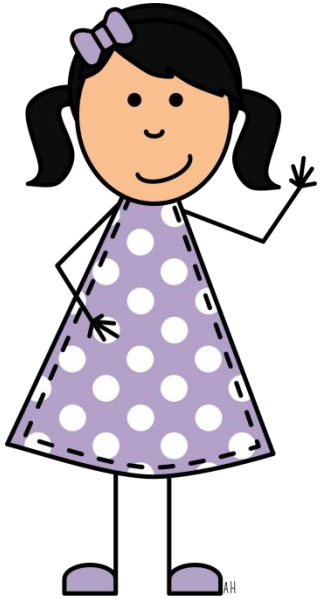

Dad had ten cookies. He gave me nine. How many does he have left?

____

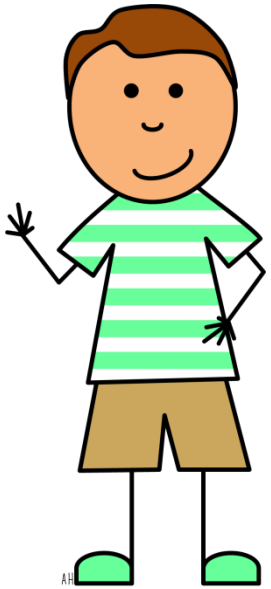

We saw eight monkeys. Three monkeys ran away. How many are left?

_____

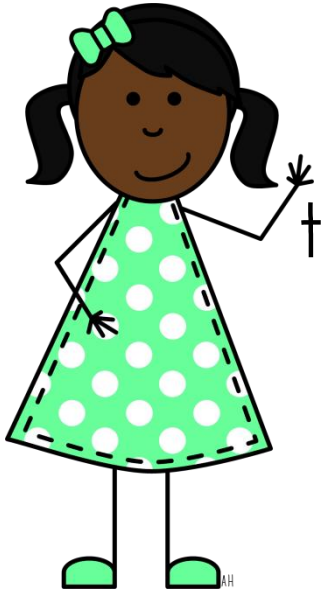

Mom had nine hats. She gave three hats to Pam. How many does she have left?

_____

© Doodle Bugs Teaching - www.ilovedoodlebugs.com

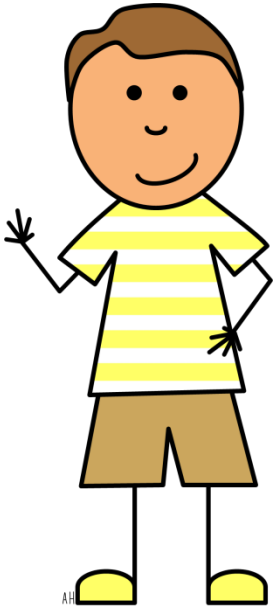

Ten birds were in a tree. Two flew away. How many birds are in the tree now?

___

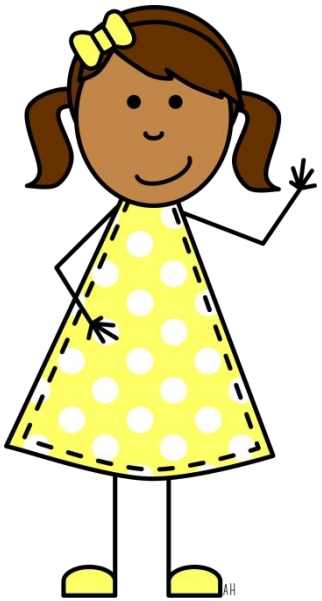

Six girls are at the game. Five girls went home. How many are still at the game?

___

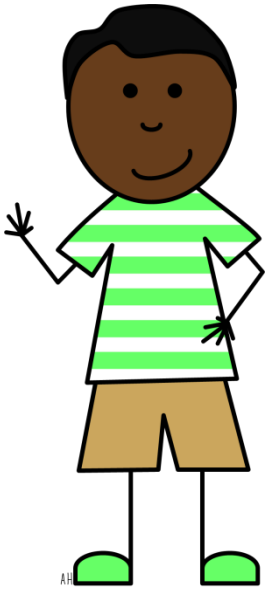

Nine boys went to the lake. Three boys went fishing. How many boys did not go fishing?

____

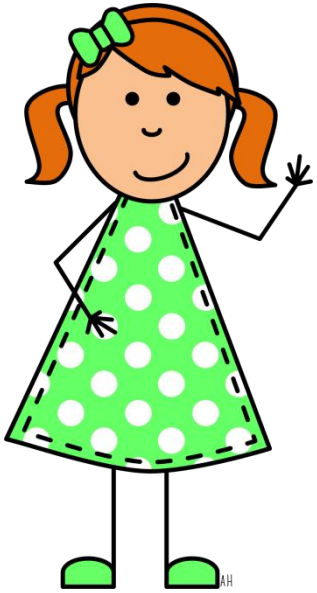

We had eight pizzas. We ate four. How many are left?

____

© Doodle Bugs Teaching - www.ilovedoodlebugs.com

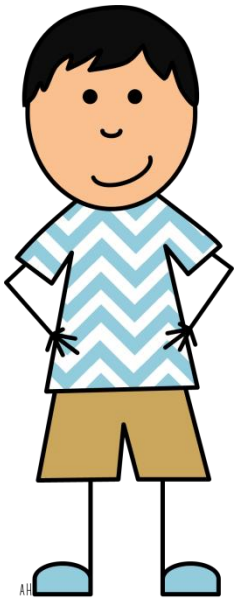

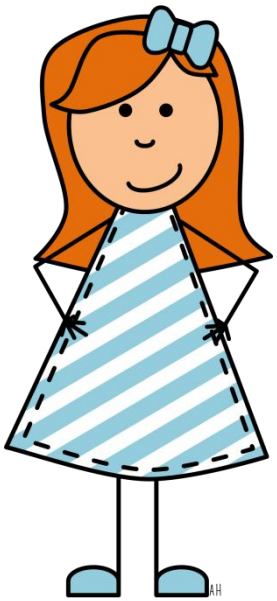

Dad had ten dogs. Mom had seven dogs. How many more dogs did Dad have than Mom?

_____

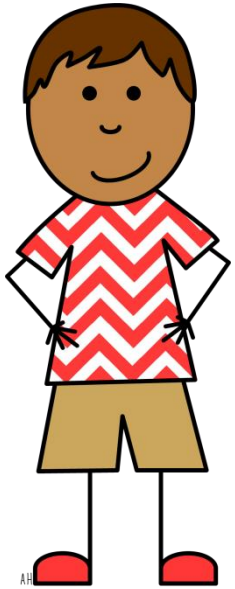

Six girls and three boys went to school. How many more girls than boys went?

____

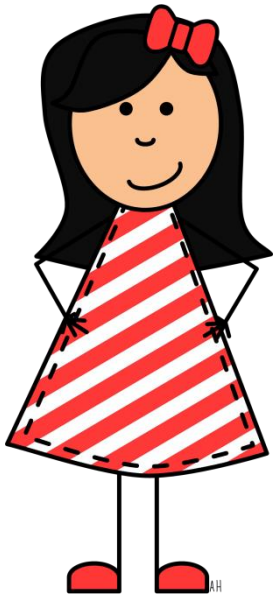

Tim had five frogs and three toads. How many more frogs than toads did he have?

_____

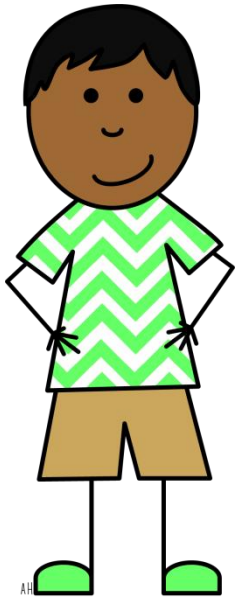

We saw eight cars and five trucks. How many more cars than trucks did we see?

_____

© Doodle Bugs Teaching - www.ilovedoodlebugs.com

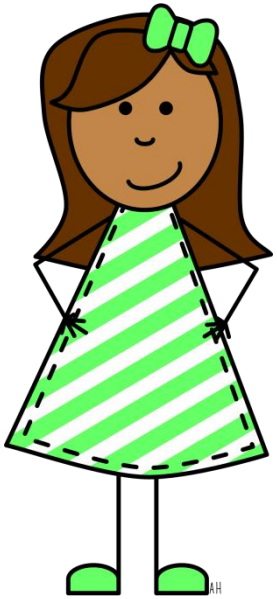

Nine boys and four girls were on the bus. How many more boys than girls were there?

_____

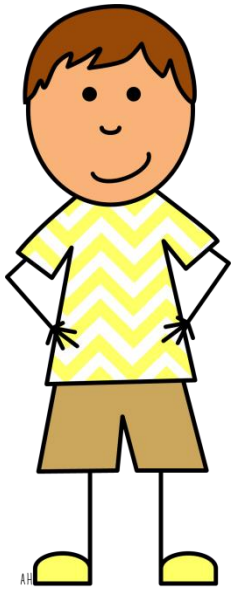

We had five red fish and three blue fish. How many more red than blue fish did we have?

_____

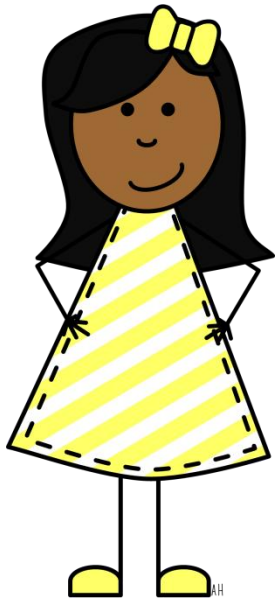

The boys had eight basketballs and five footballs. How many more basketballs than footballs did they have?

_____

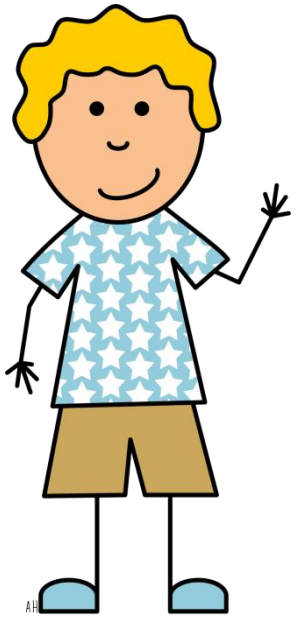

The girls had five black hats and two blue hats. How many more black hats than blue hats did they have?

_____

© Doodle Bugs Teaching - www.ilovedoodlebugs.com

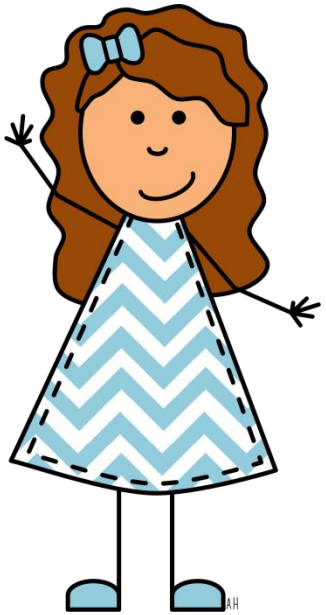

There were eight cars. Two people were in each car. How many people were there in all?

___

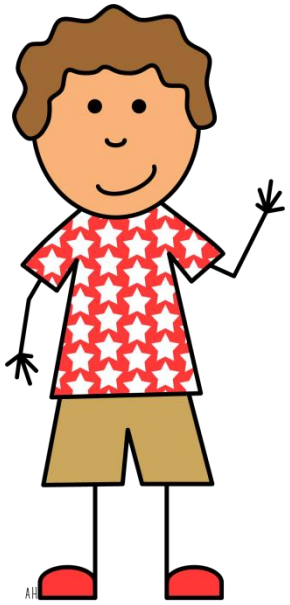

Mom had five bags. Each bag had three apples inside. How many apples did Mom have?

____

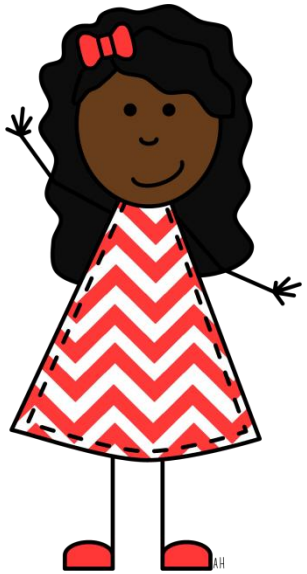

We saw eight logs. There were three frogs on each log. How many frogs did we see?

____

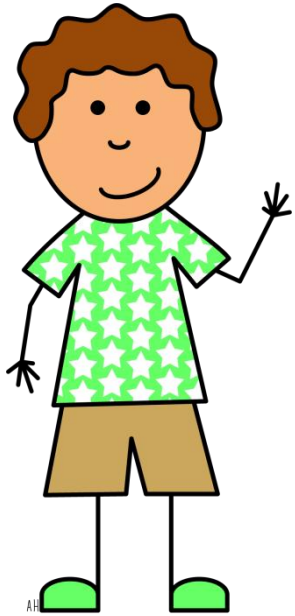

We put six cookies in each bag. We had four bags. How many cookies did we have?

____

© Doodle Bugs Teaching - www.ilovedoodlebugs.com

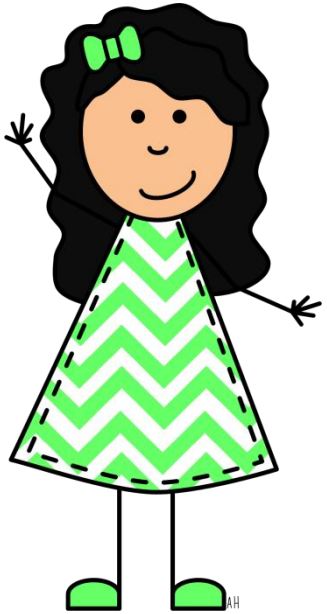

Dad had eight caps. Five caps were blue. The rest were red. How many were red?

___

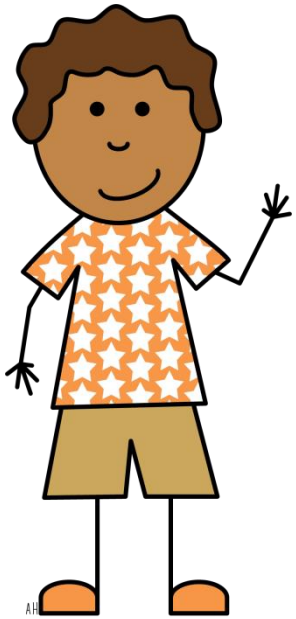

Pam had twelve kites. Seven were pink. The rest were orange. How many were orange?

____

Ten kids were in the pool. There were six boys. How many girls were in the pool?

____

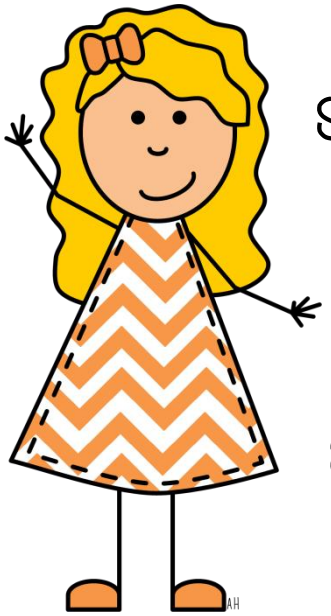

We saw fourteen snakes. We see nine black snakes and the rest were red. How many red snakes did we see?

____

© Doodle Bugs Teaching - www.ilovedoodlebugs.com

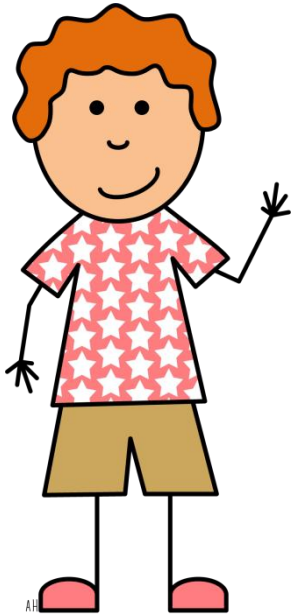

Tim and Sam are going to share eight cookies. How many cookies will they each get?

___

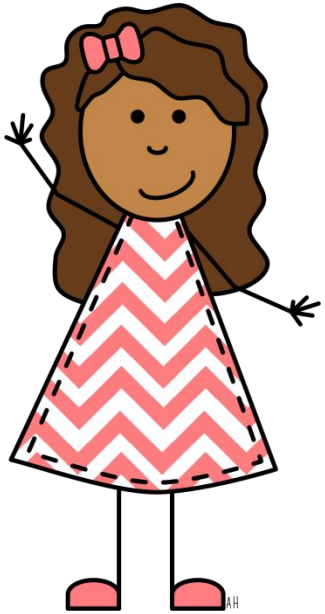

Pam and Kim will share ten cupcakes. How many will they each get?

____

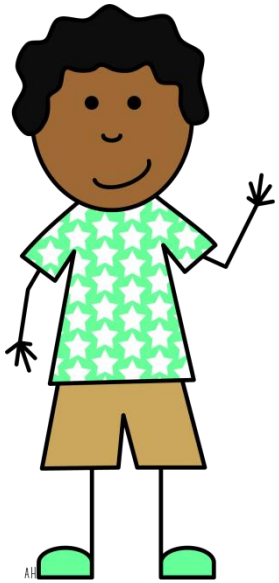

There are twelve kids and two teams. How many will be on each team?

____

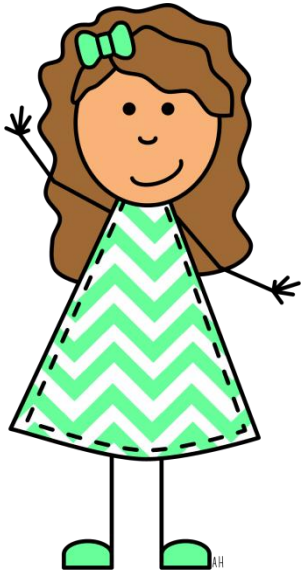

There are six kids and two vans. How many kids will go in each van?

____

© Doodle Bugs Teaching - www.ilovedoodlebugs.com

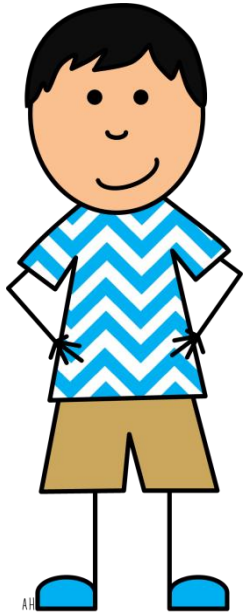

Mom gave me eighteen donuts. I ate half. How many are left?

___

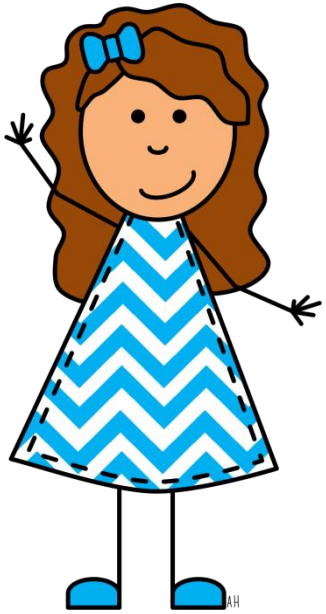

I have fourteen dogs. Half are brown and half are black. How many are brown?

____

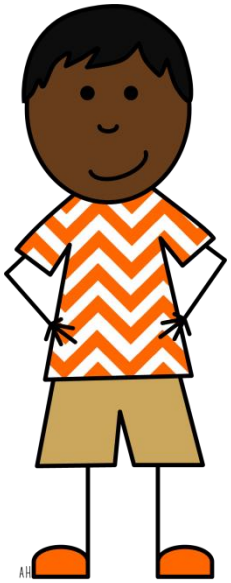

Sixteen boys are playing baseball. Half are on the red team. How many are on the other team?

____

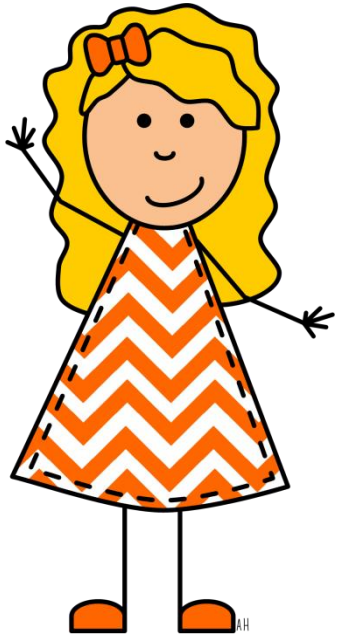

I had ten eggs. I gave Mom half. How many are left?

____

© Doodle Bugs Teaching - www.ilovedoodlebugs.com

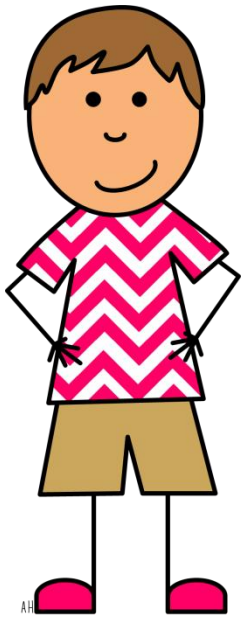

I have four black cats, six brown cats and two white cats. How many black and white cats do I have?

___

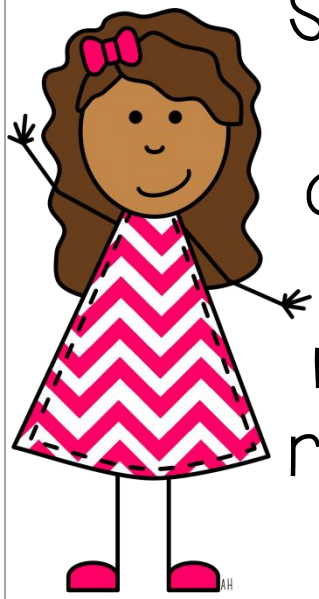

Six yellow fish, two red fish and nine orange fish are in the bowl. How many orange and red fish are there?

_____

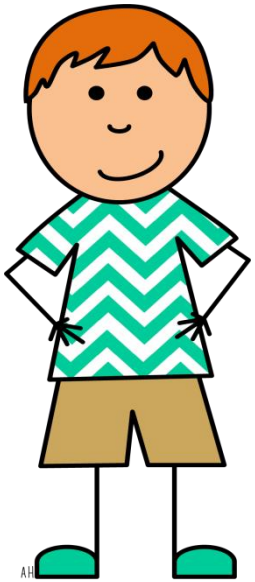

Bob has five dogs. Sam has two dogs. Tom has seven dogs. How many dogs do Bob and Tom have?

_____

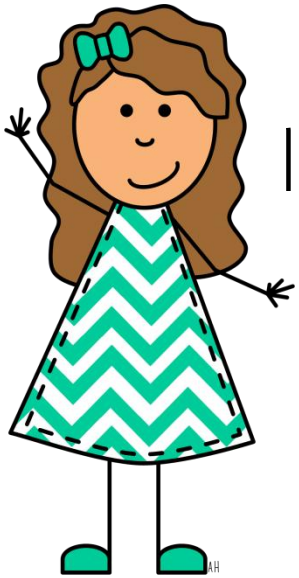

Spot had eight big bones and three little bones. He had seven toys. How many bones did Spot have?

_____

© Doodle Bugs Teaching - www.ilovedoodlebugs.com

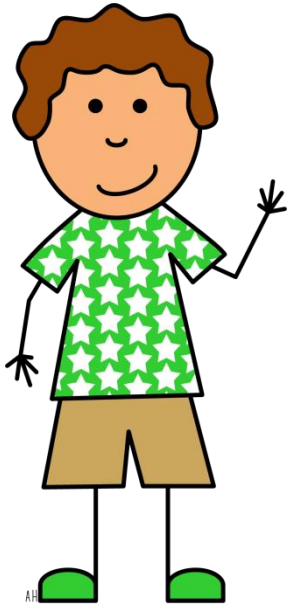

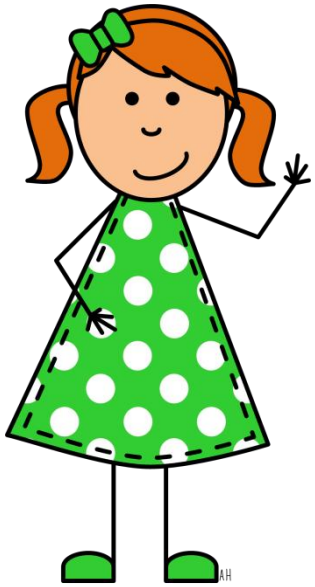

How many legs do eight dogs have?

___

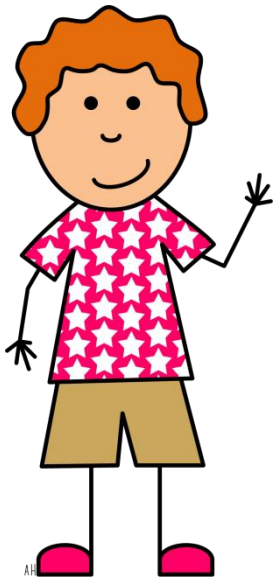

How many ears do nine pigs have?

____

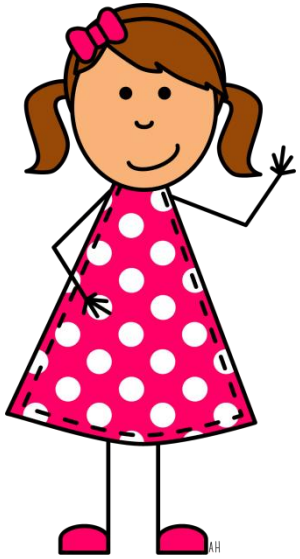

How many eyes do ten boys have?

How many legs do five cats have?

___

© Doodle Bugs Teaching - www.ilovedoodlebugs.com

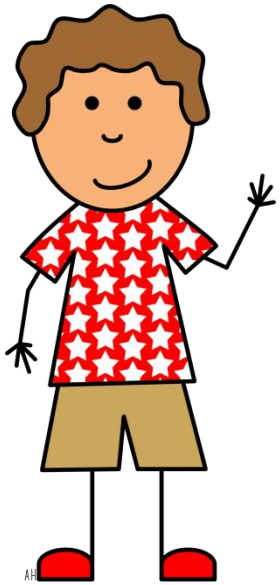

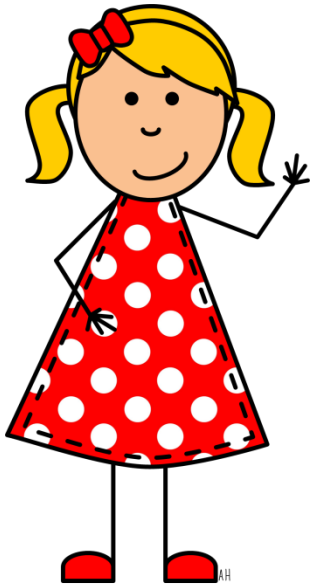

How many legs do five dogs and three cats have?

___

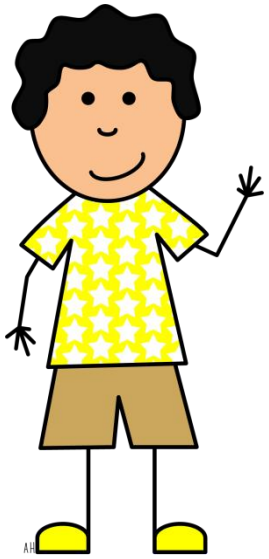

How many legs do three boys, four girls and two cats have?

____

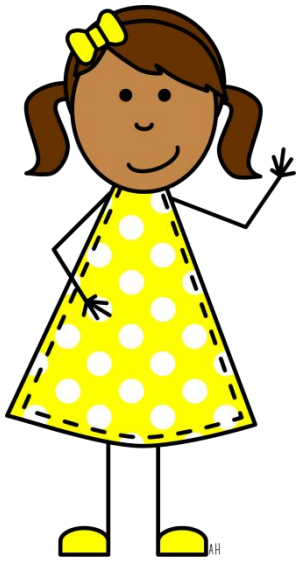

How many socks would ten boys wear?

____

How many legs do five chickens and two pigs have?

____

© Doodle Bugs Teaching - www.ilovedoodlebugs.com

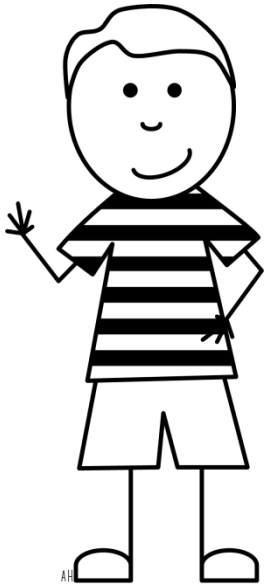

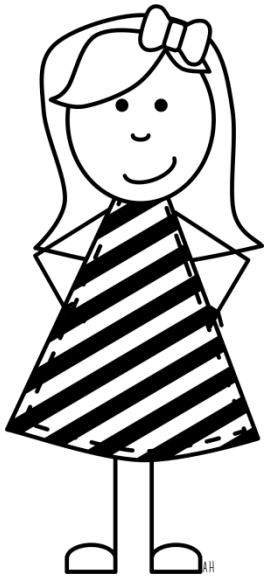

I have eight dogs and three cats. How many pets do I have in all?

_____

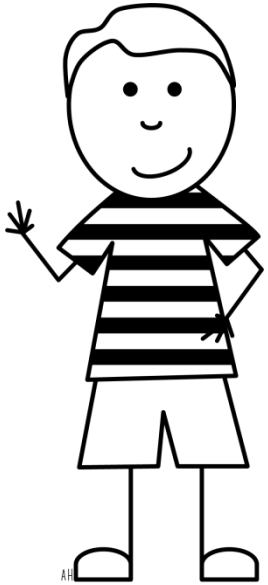

I see four black dogs and five brown dogs. How many dogs do I see in all?

_____

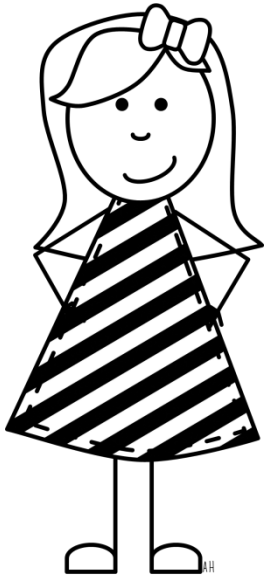

Mom had four cookies. Dad had six cookies. How many cookies do they have in all?

_____

Five green frogs and three brown frogs are on a log. How many frogs in all?

_____

© Doodle Bugs Teaching - www.ilovedoodlebugs.com

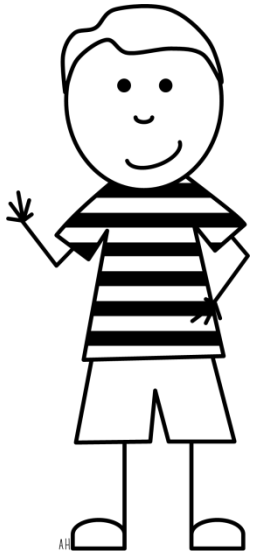

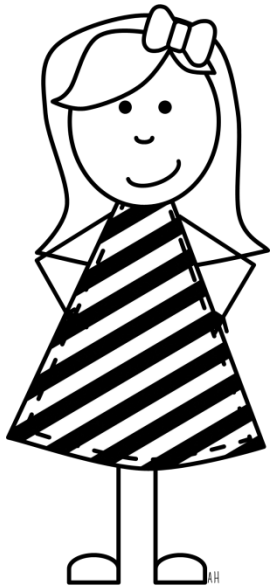

The kids had three footballs and eight baseballs. How many balls in all?

_____

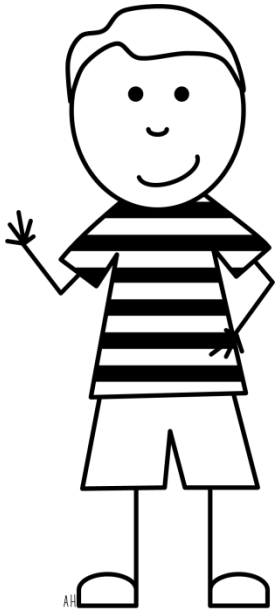

Five girls and two boys are at school. How many kids are at school?

_____

I see eight blue fish and five green fish. How many fish do I see in all?

_____

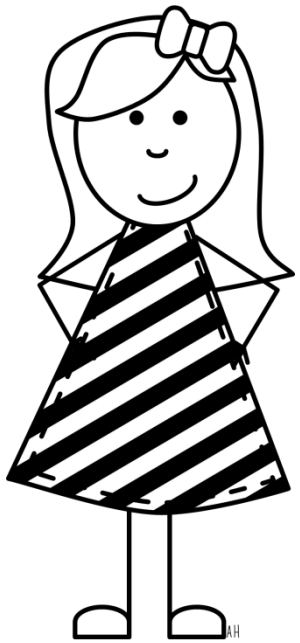

Mom had three blue hats and nine pink hats. How many hats does she have in all?

___

© Doodle Bugs Teaching - www.ilovedoodlebugs.com

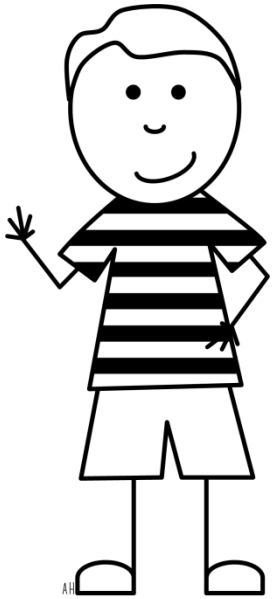

Dad saw four red trucks and nine black trucks. How many trucks did he see in all?

___

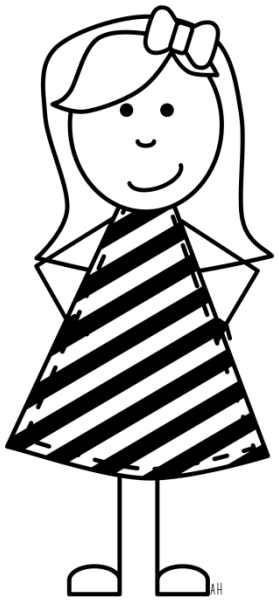

I had three apples. Mom had ten apples. How many apples did we have in all?

___

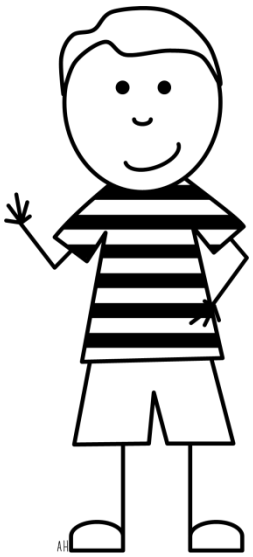

The boy had three red caps and two blue caps. How many caps did he have in all?

_____

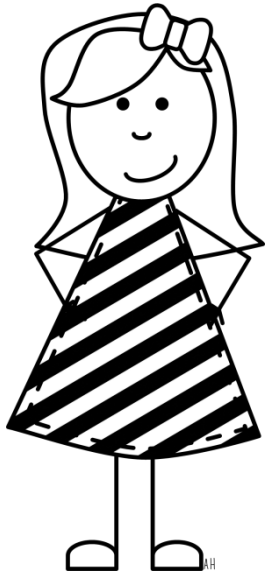

I ate three cupcakes and seven cakes. How many did I eat in all?

_____

© Doodle Bugs Teaching - www.ilovedoodlebugs.com

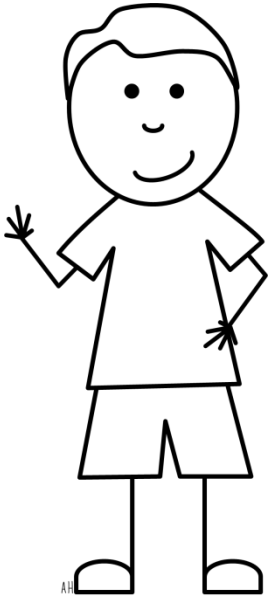

I see four black dogs, three white dogs and two brown dogs. How many dogs do I see in all?

___

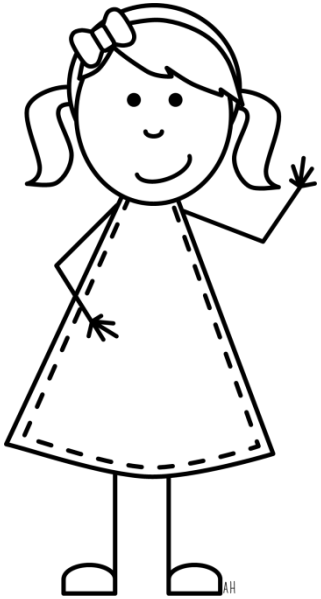

I had five cats, eight fish and six dogs. How many pets did I have in all?

___

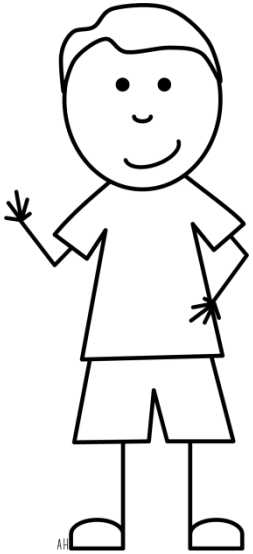

Sam ate eight cupcakes, two cakes and three cookies. How many did he eat in all?

_____

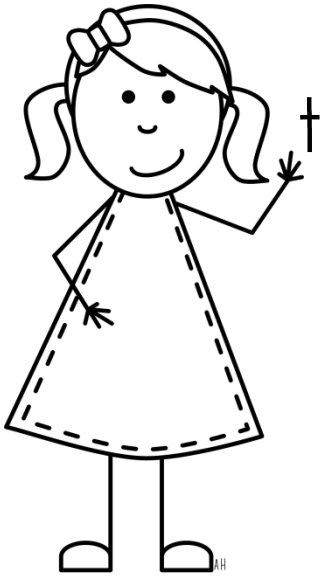

Five green frogs, three yellow frogs and two brown frogs are on the tree. How many frogs in all?

____

© Doodle Bugs Teaching - www.ilovedoodlebugs.com

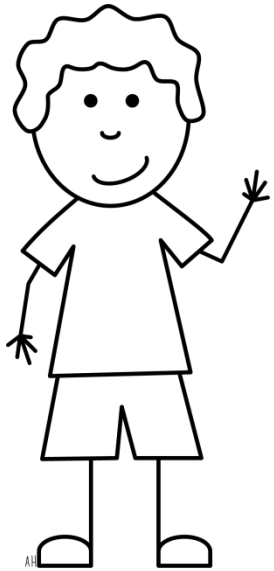

Four green trucks, six red trucks and four white trucks are on the road. How many trucks in all?

_____

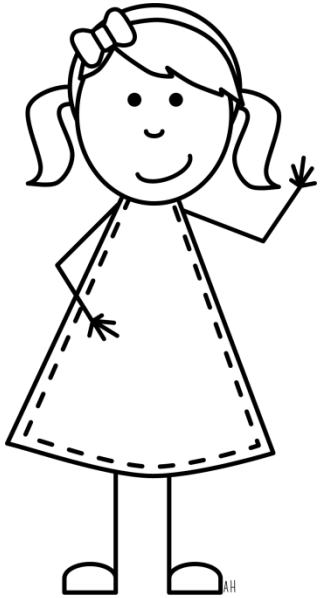

Five girls, two boys and one dog are on the bus. How many are on the bus in all?

_____

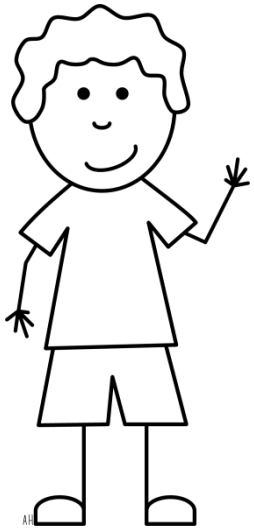

Kim had five cats, Sam had nine cats and Tom had two cats. How many cats do they have in all?

_____

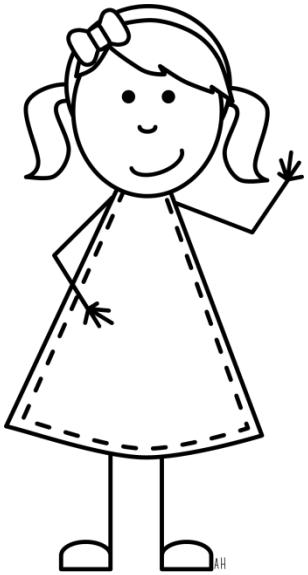

We had three footballs, five baseballs and four basketballs. How many balls in all?

_____

© Doodle Bugs Teaching - www.ilovedoodlebugs.com

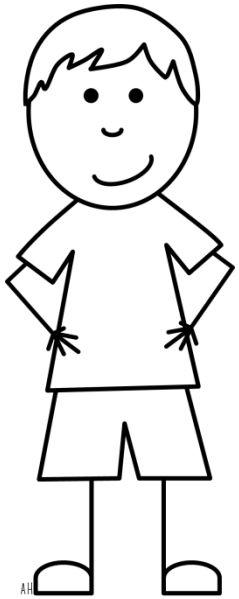

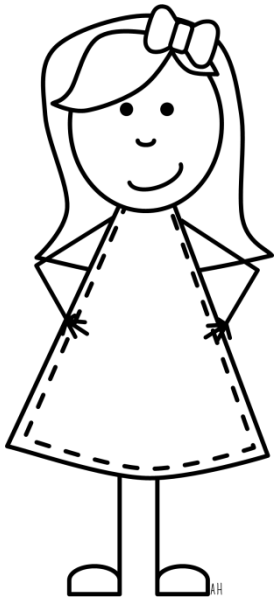

Mom had eight gumballs. Dad had one gumball. I had seven. How many gumballs did we have in all?

_____

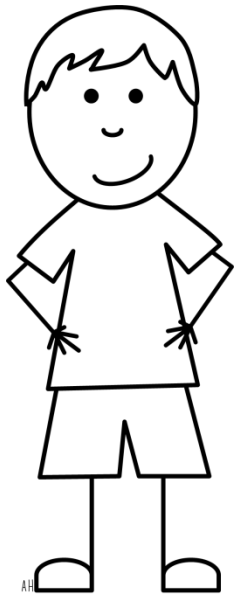

I see three red fish, seven green fish and five blue fish. How many fish are there in all?

_____

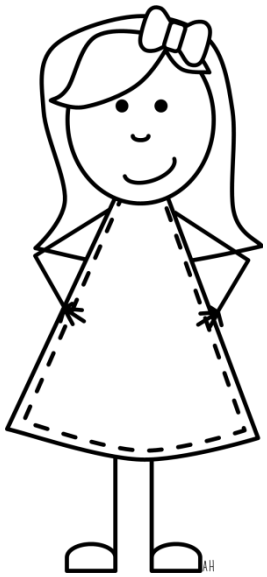

My dog has five brown spots, two black spots and two white spots. How many spots does he have in all?

_____

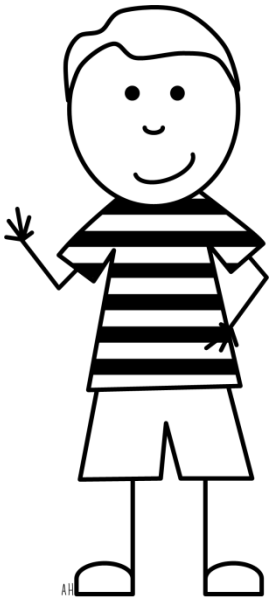

We had three footballs, five baseballs and four basketballs. How many balls in all?

_____

© Doodle Bugs Teaching - www.ilovedoodlebugs.com

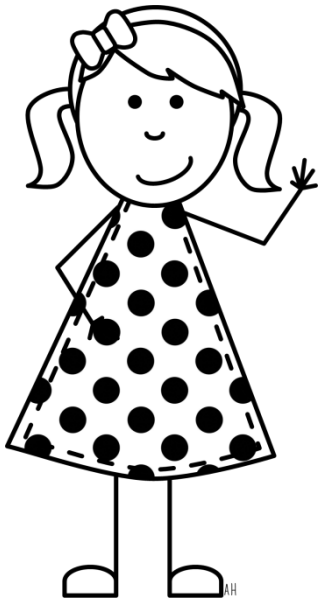

Five dogs are in the truck. Three dogs got out. How many dogs are left in the truck?

_____

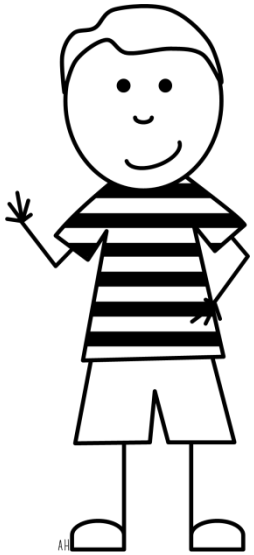

Ten girls are at school. Five girls went home. How many girls are left?

____

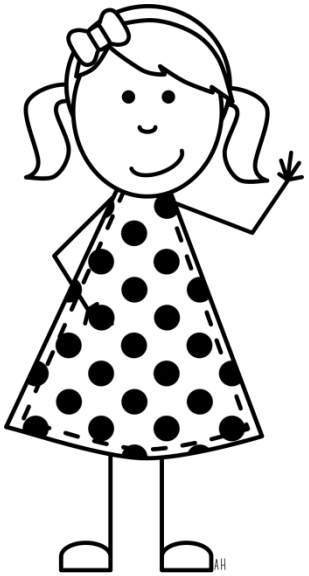

Tom had nine hotdogs. He ate four. How many does he have left?

_____

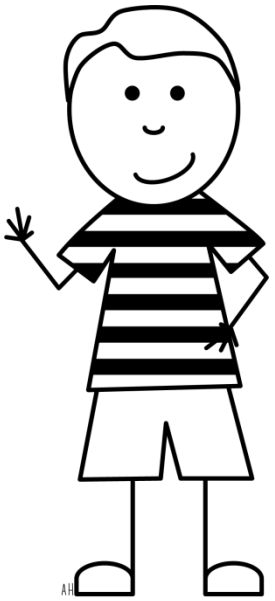

Meg had thirteen cupcakes. She ate three. How many does she have left?

_____

© Doodle Bugs Teaching - www.ilovedoodlebugs.com

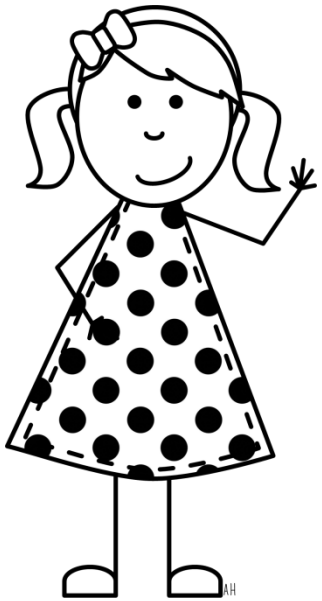

Eight frogs are on a log. Six frogs jumped off. How many frogs are left on the log?

_____

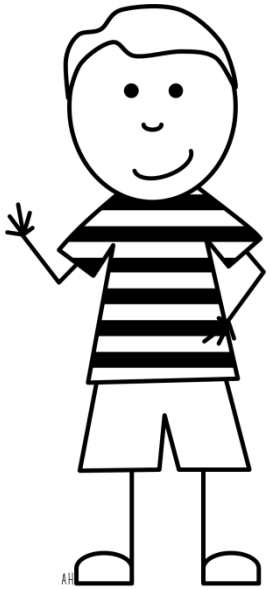

Dad had ten cookies. He gave me nine. How many does he have left?

____

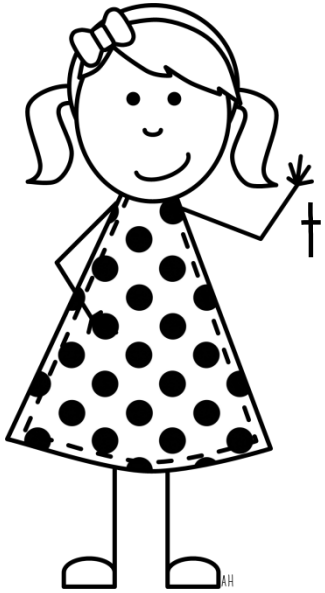

We saw eight monkeys. Three monkeys ran away. How many are left?

_____

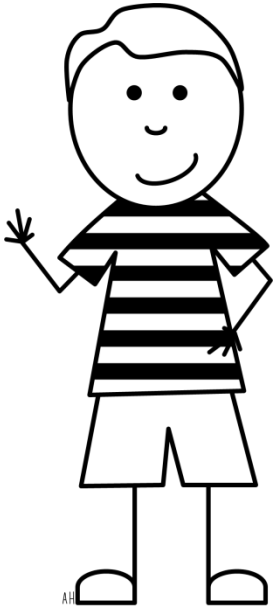

Mom had nine hats. She gave three hats to Pam. How many does she have left?

_____

© Doodle Bugs Teaching - www.ilovedoodlebugs.com

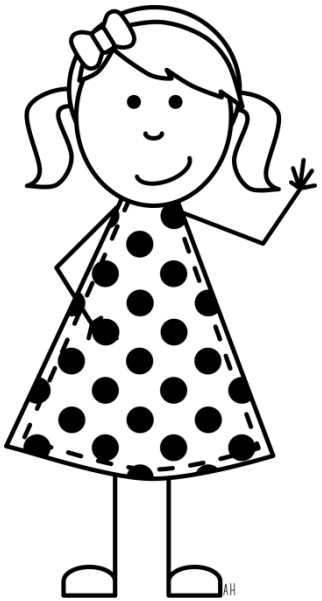

Ten birds were in a tree. Two flew away. How many birds are in the tree now?

___

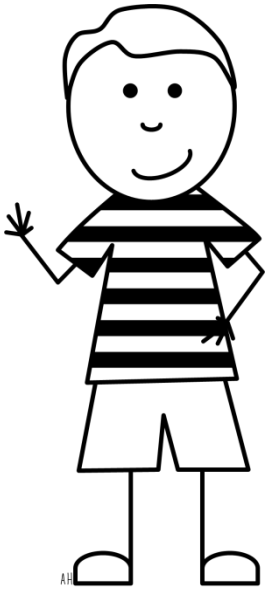

Six girls are at the game. Five girls went home. How many are still at the game?

___

Nine boys went to the lake. Three boys went fishing. How many boys did not go fishing?

____

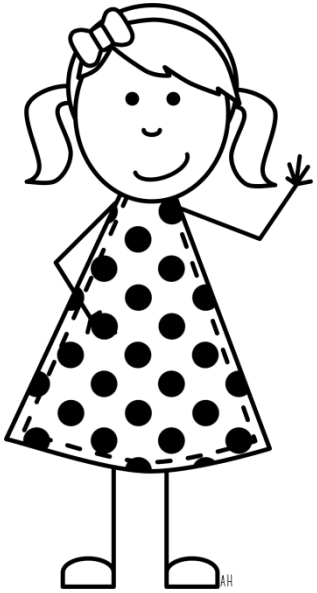

We had eight pizzas. We ate four. How many are left?

____

© Doodle Bugs Teaching - www.ilovedoodlebugs.com

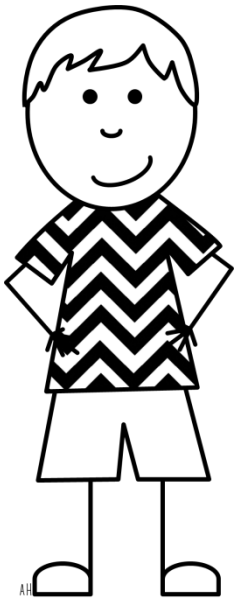

Dad had ten dogs. Mom had seven dogs. How many more dogs did Dad have than Mom?

_____

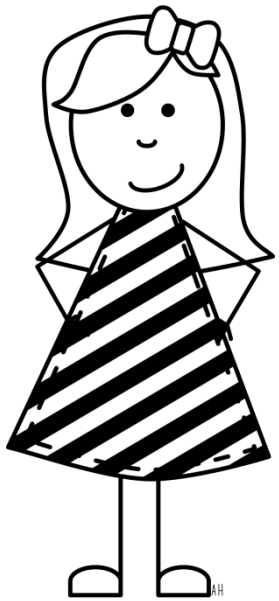

Six girls and three boys went to school. How many more girls than boys went?

_____

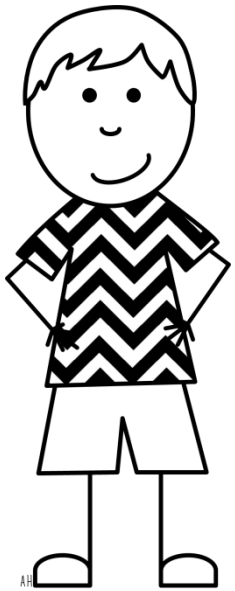

Tim had five frogs and three toads. How many more frogs than toads did he have?

_____

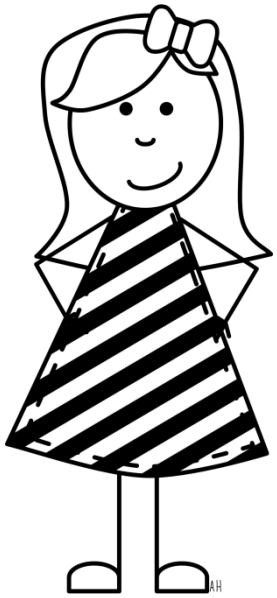

We saw eight cars and five trucks. How many more cars than trucks did we see?

_____

© Doodle Bugs Teaching - www.ilovedoodlebugs.com

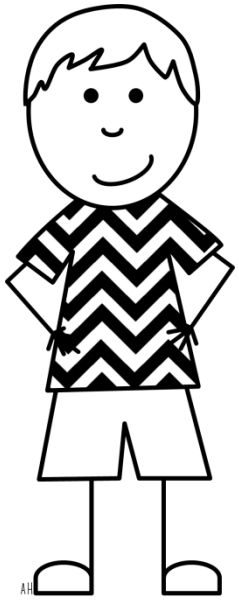

Nine boys and four girls were on the bus. How many more boys than girls were there?

_____

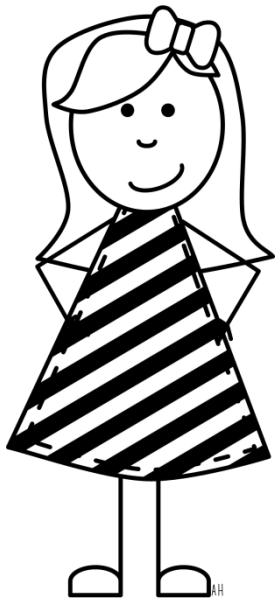

We had five red fish and three blue fish. How many more red than blue fish did we have?

_____

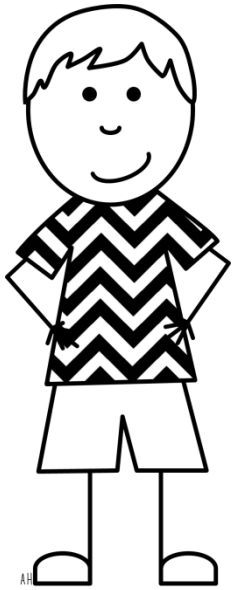

The boys had eight basketballs and five footballs. How many more basketballs than footballs did they have?

_____

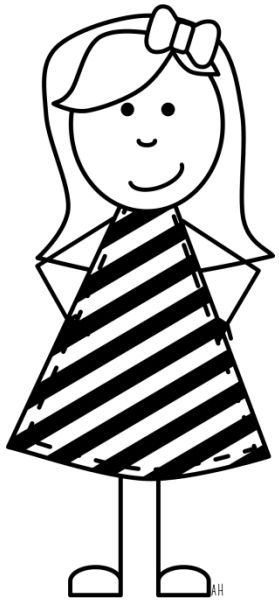

The girls had five black hats and two blue hats. How many more black hats than blue hats did they have?

_____

© Doodle Bugs Teaching - www.ilovedoodlebugs.com

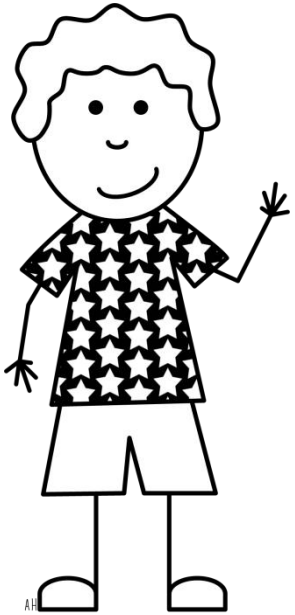

There were eight cars. Two people were in each car. How many people were there in all?

___

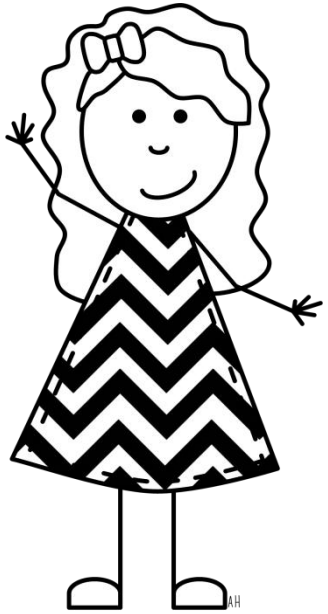

Mom had five bags. Each bag had three apples inside. How many apples did Mom have?

____

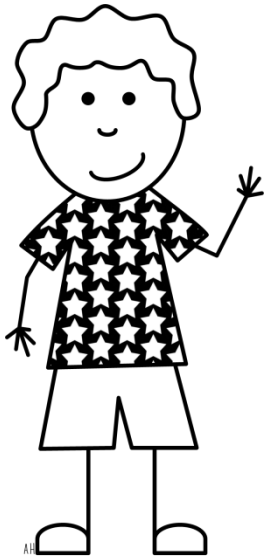

We saw eight logs. There were three frogs on each log. How many frogs did we see?

____

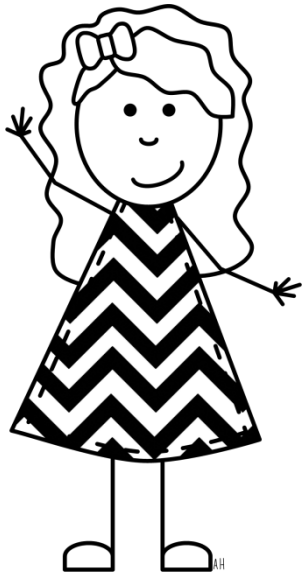

We put six cookies in each bag. We had four bags. How many cookies did we have?

____

© Doodle Bugs Teaching - www.ilovedoodlebugs.com

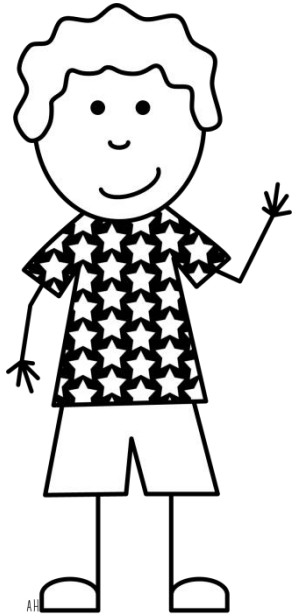

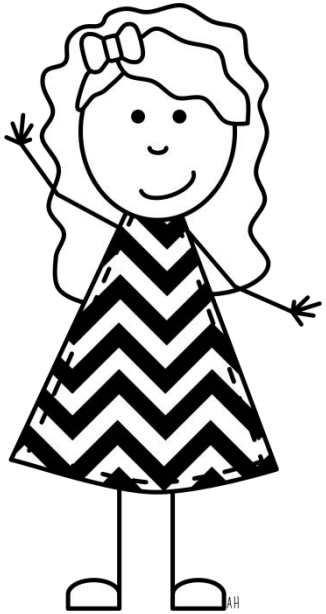

Dad had eight caps. Five caps were blue. The rest were red. How many were red?

___

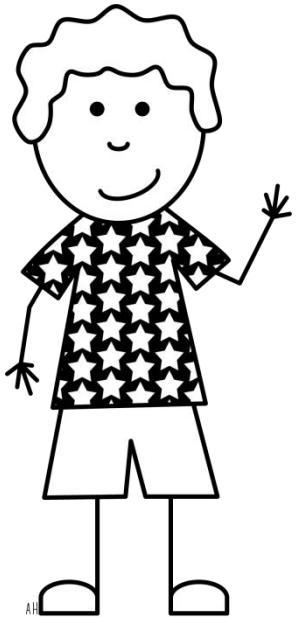

Pam had twelve kites. Seven were pink. The rest were orange. How many were orange?

____

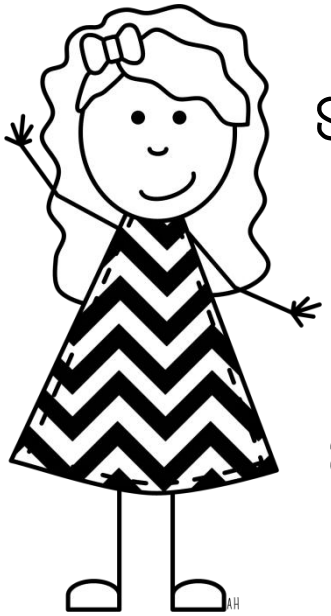

Ten kids were in the pool. There were six boys. How many girls were in the pool?

____

We saw fourteen snakes. We see nine black snakes and the rest were red. How many red snakes did we see?

____

© Doodle Bugs Teaching - www.ilovedoodlebugs.com

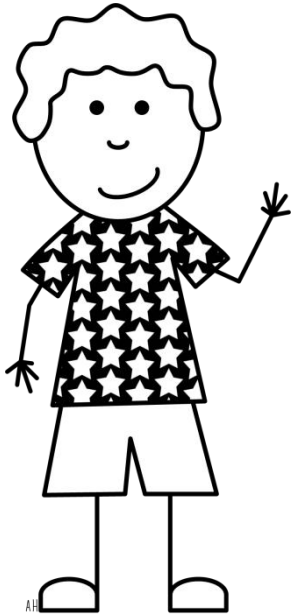

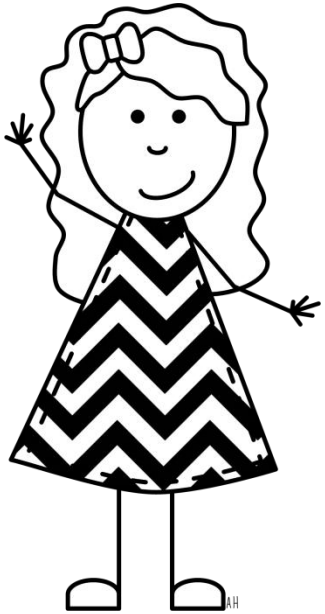

Tim and Sam are going to share eight cookies. How many cookies will they each get?

___

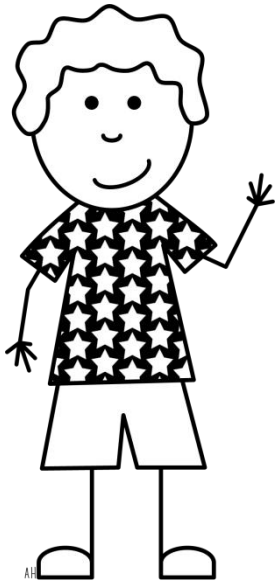

Pam and Kim will share ten cupcakes. How many will they each get?

____

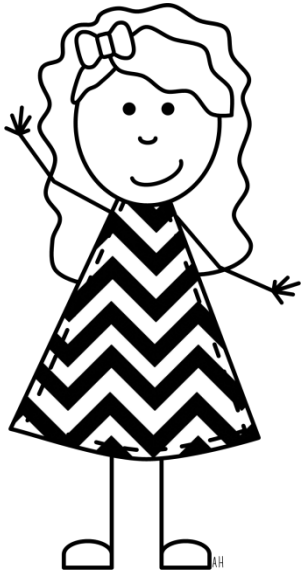

There are twelve kids and two teams. How many will be on each team?

____

There are six kids and two vans. How many kids will go in each van?

____

© Doodle Bugs Teaching - www.ilovedoodlebugs.com

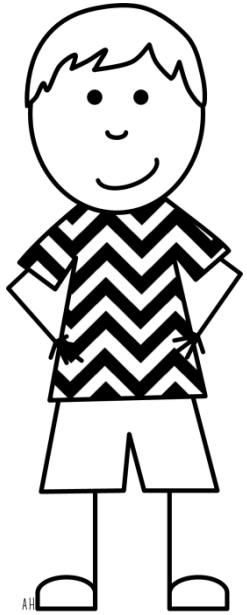

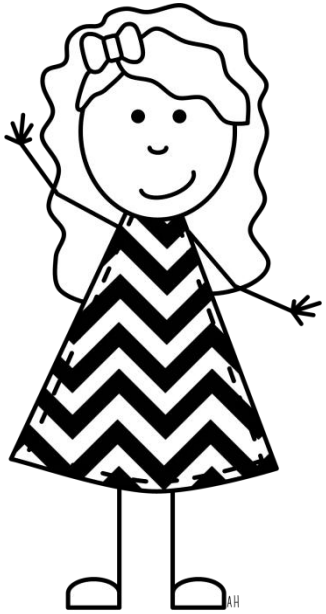

Mom gave me eighteen donuts. I ate half. How many are left?

___

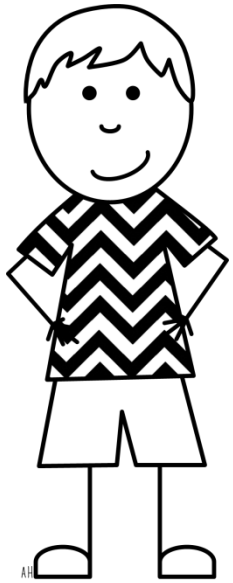

I have fourteen dogs. Half are brown and half are black. How many are brown?

____

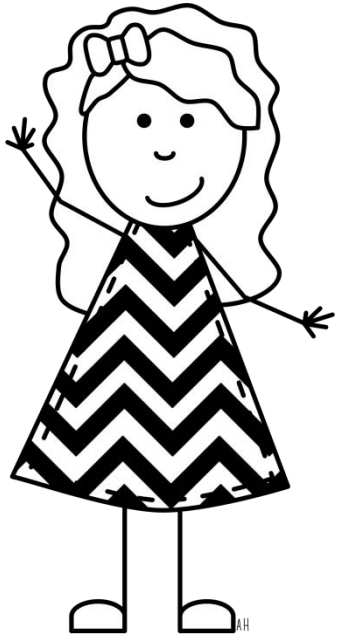

Sixteen boys are playing baseball. Half are on the red team. How many are on the other team?

____

I had ten eggs. I gave Mom half. How many are left?

____

© Doodle Bugs Teaching - www.ilovedoodlebugs.com

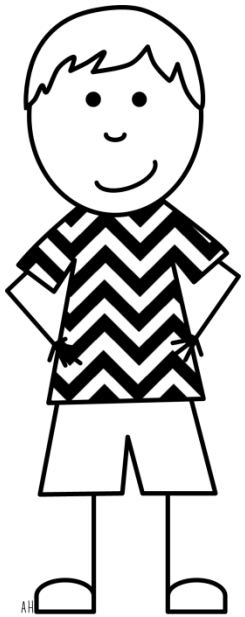

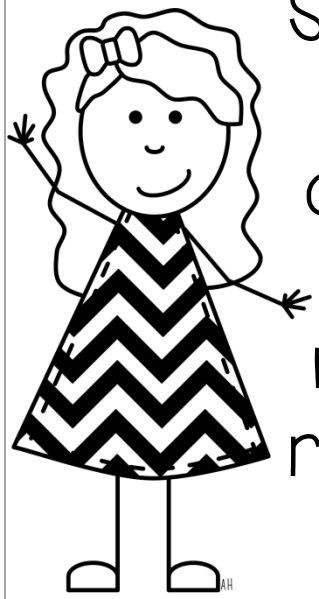

I have four black cats, six brown cats and two white cats. How many black and white cats do I have?

___

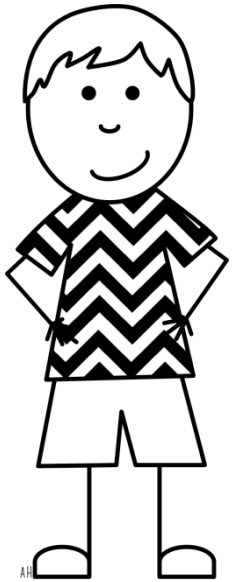

Six yellow fish, two red fish and nine orange fish are in the bowl. How many orange and red fish are there?

_____

Bob has five dogs. Sam has two dogs. Tom has seven dogs. How many dogs do Bob and Tom have?

_____

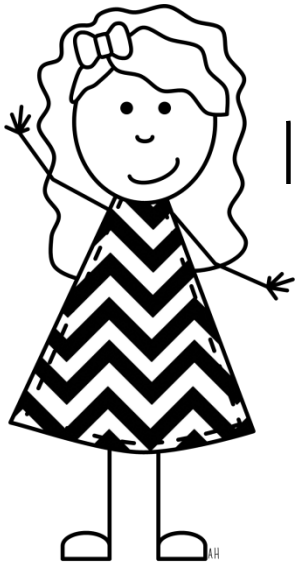

Spot had eight big bones and three little bones. He had seven toys. How many bones did Spot have?

_____

© Doodle Bugs Teaching - www.ilovedoodlebugs.com

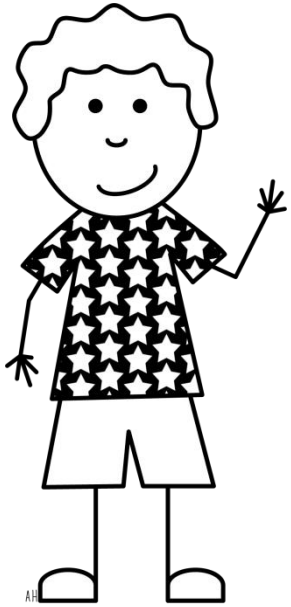

How many legs do eight dogs have?

___

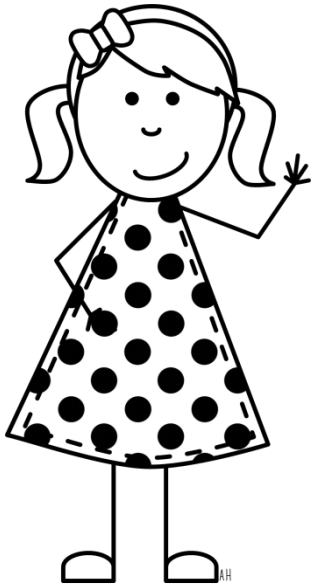

How many ears do nine pigs have?

____

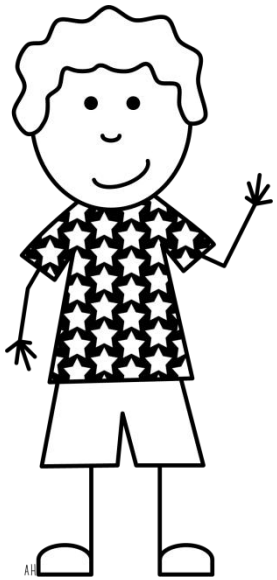

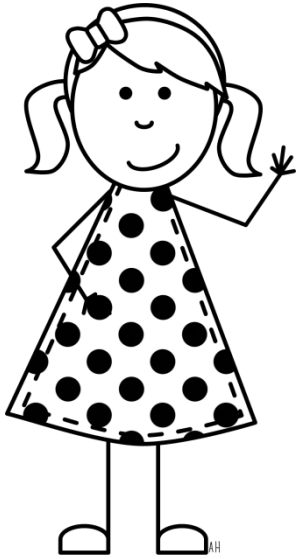

How many eyes do ten boys have?

How many legs do five cats have?

___

© Doodle Bugs Teaching - www.ilovedoodlebugs.com

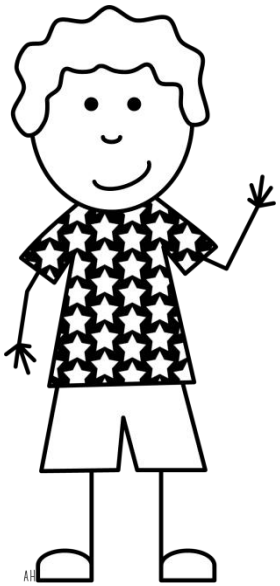

How many legs do five dogs and three cats have?

___

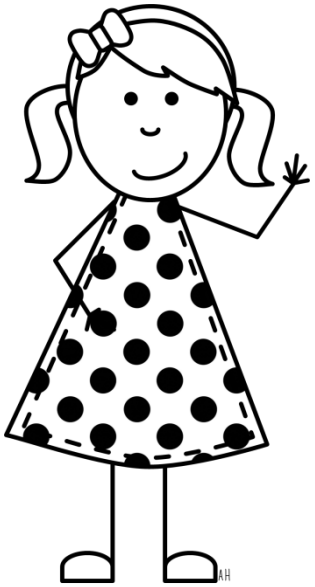

How many legs do three boys, four girls and two cats have?

____

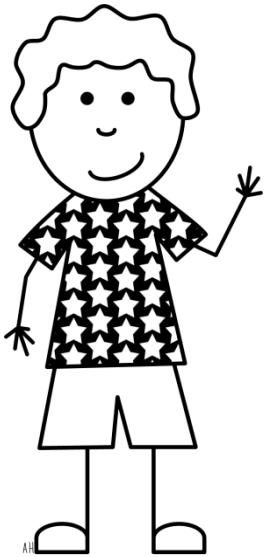

How many socks would ten boys wear?

____

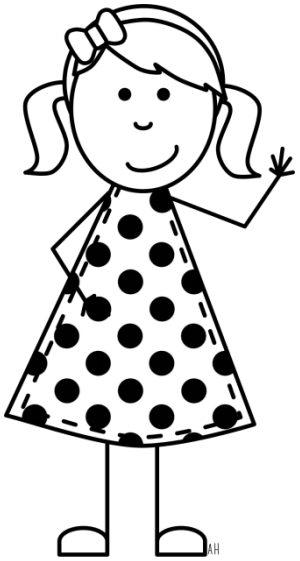

How many legs do five chickens and two pigs have?

____

© Doodle Bugs Teaching - www.ilovedoodlebugs.com

Thank you!

I truly appreciate your purchase and interest in my teaching activities.
I love to share my creations with you!

The graphics are from Ashley Hughes.

xoxo, kacey

www.doodlebugsteaching.blogspot.com

www.facebook.com/doodlebugsteaching

© Doodle Bugs Teaching