EXTERIOR ANGLE THEOREM
examples

1.

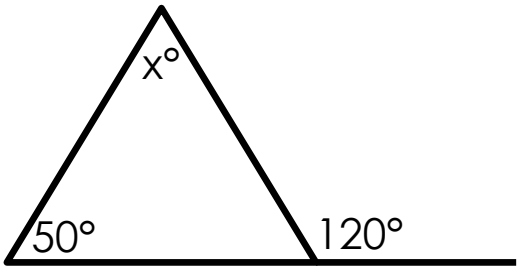

Solve for the value of 'x'.

2.

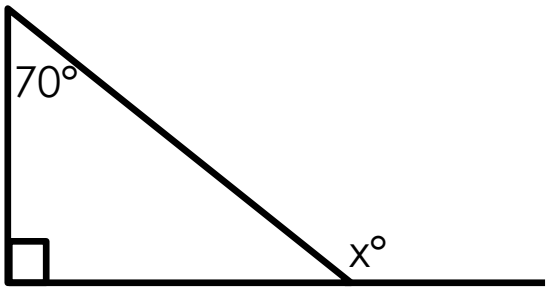

Solve for the value of 'x'.

3.

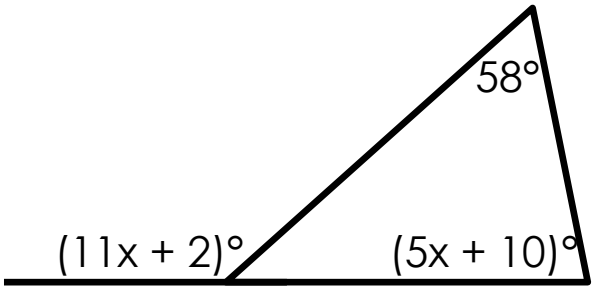

Solve for the value of 'x'.

4.

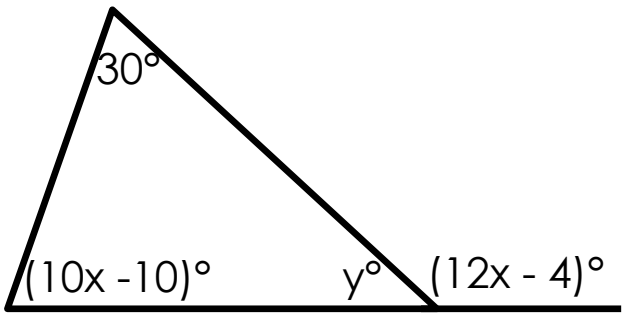

Solve for the value of 'y'.

© Katrina Newell, 2016

EXTERIOR ANGLE THEOREM
examples

1.

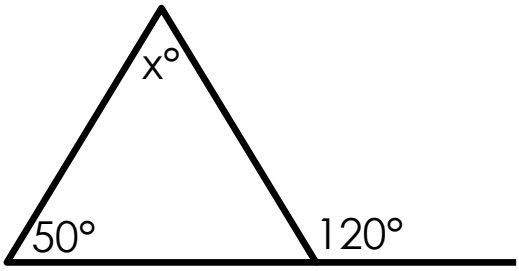

Solve for the value of 'x'.

2.

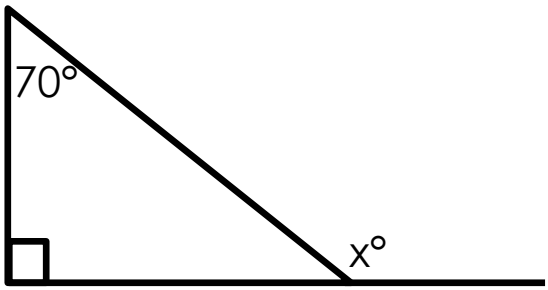

Solve for the value of 'x'.

3.

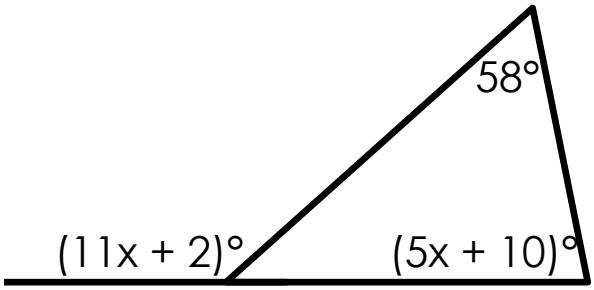

Solve for the value of 'x'.

4.

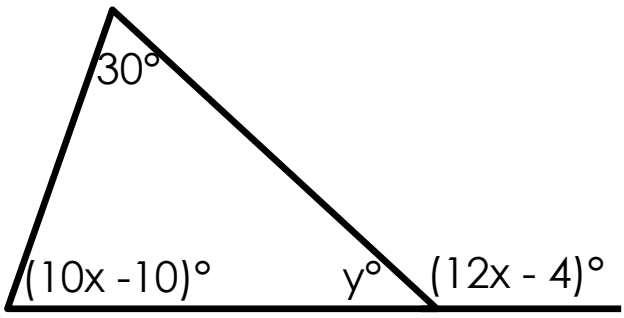

Solve for the value of 'y'.

© Katrina Newell, 2016