Name _____ Date _____

1. Magnus covers the same shape with triangles, rhombuses, and trapezoids.

   a.

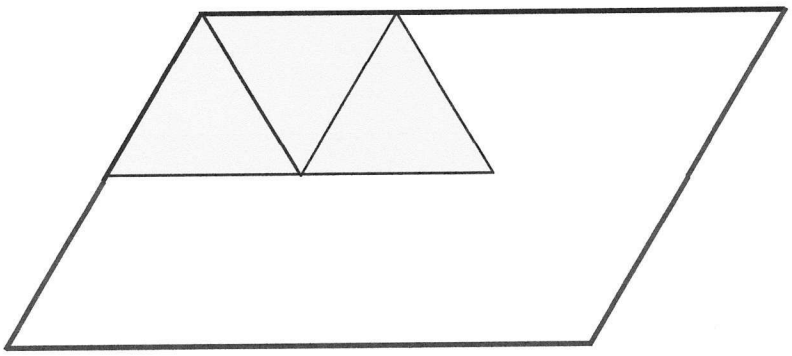

How many triangles will it take to cover the shape?

_____ triangles

   b.

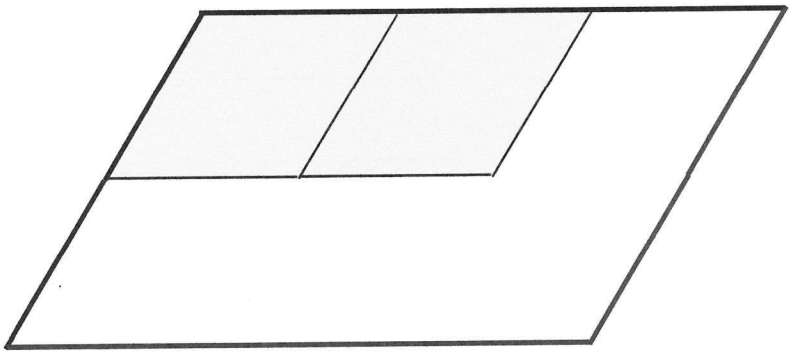

How many rhombuses will it take to cover the shape?

_____ rhombuses

   c.

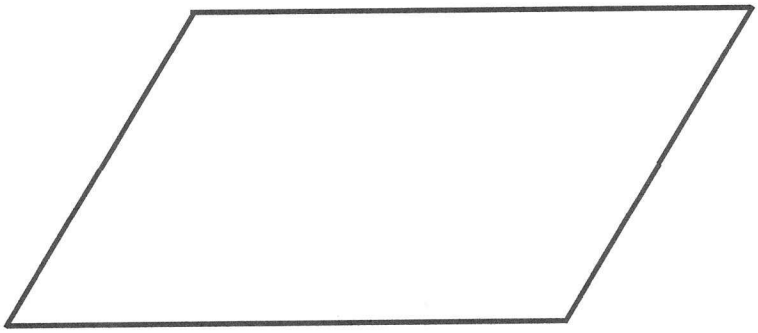

Magnus notices that 3 triangles from Part (a) cover 1 trapezoid. How many trapezoids will you need to cover the shape below? Explain your answer.

_____ trapezoids

This work is derived from Eureka Math ™ and licensed by Great Minds. ©2015 Great Minds. eureka-math.org
G3-M4-TE-1.3.0-05.2015